# Favorite Instruments

Name: _____ Score: _____

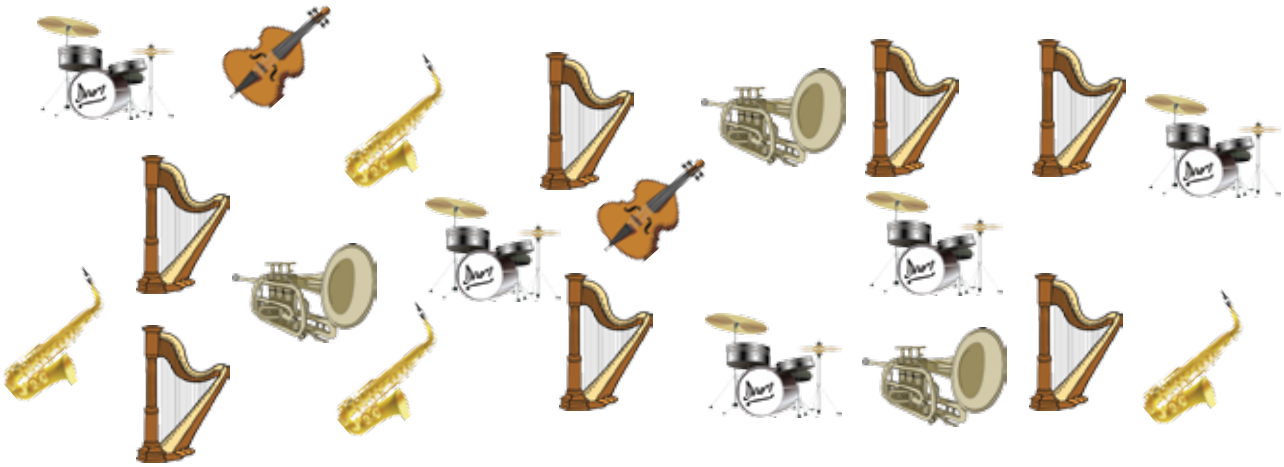

The teacher asked the students about their favorite music instrument. The following pictures show which instrument they liked the most. Use the information to answer the questions.

1) Count the instruments and complete the graph. Use a ♫ for 1 instrument.

| | | | | |
|---|---|---|---|---|
| ♫ ♫ | | | | |
| harp | cello | drums | sax | trumpet |

2) Which instrument is the most popular?

3) How many students like the drums the most?

4) How many students like the trumpet or the sax the most?

5) How many students were asked about their favorite instrument?

copyright: www.mathinenglish.com

# Answers

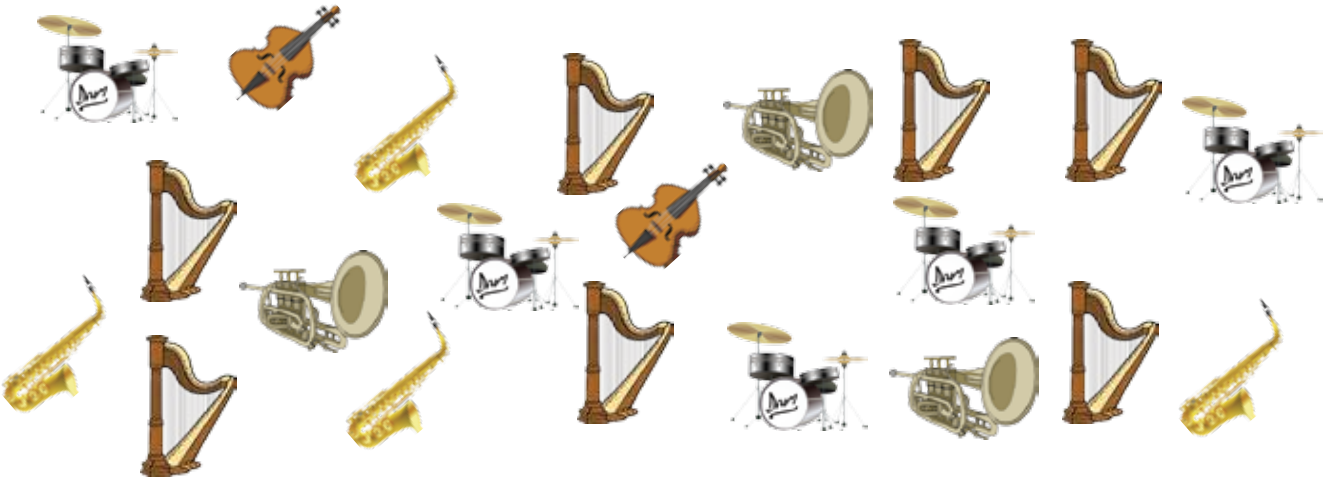

The teacher asked the students about their favorite music instrument. The following pictures show which instrument they liked the most. Use the information to answer the questions.

1)

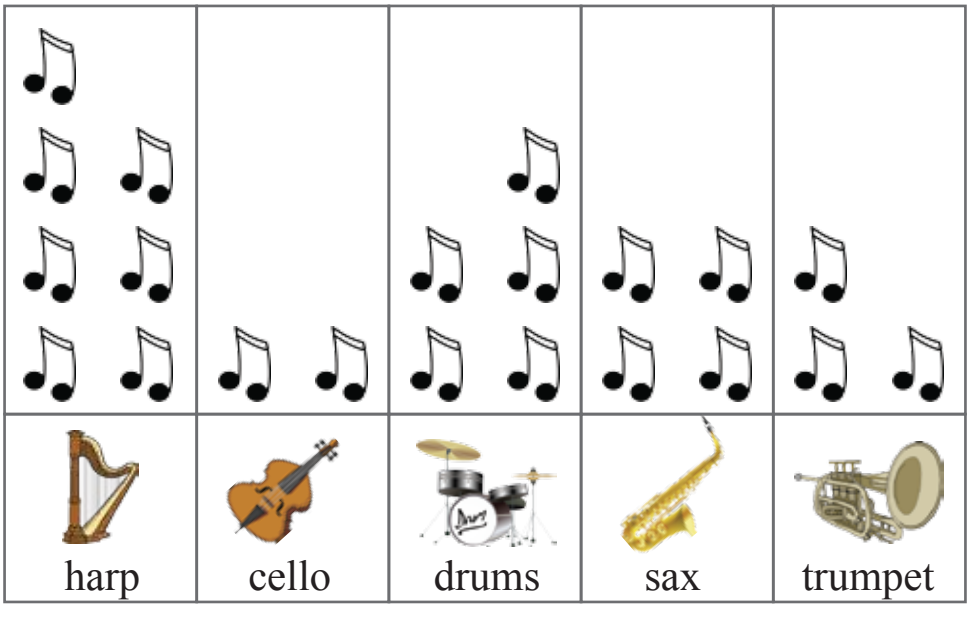

Count the instruments and complete the graph. Use a ♫ for 1 instrument.

2) Which instrument is the most popular?

The harp

3) How many students like the drums the most?

5 students

4) How many students like the trumpet or the sax the most?

7 students

5) How many students were asked about their favorite instrument?

21 students

copyright: www.mathinenglish.com