What is the Subtraction Sentence?

Name: _____ Score: _____

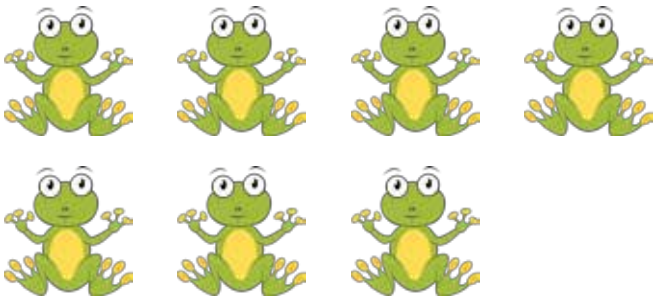

☐ − ☐ = ☐

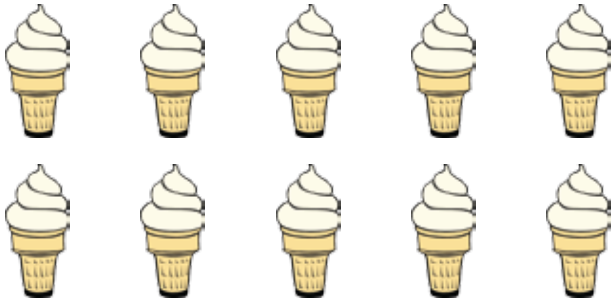

☐ − ☐ = ☐

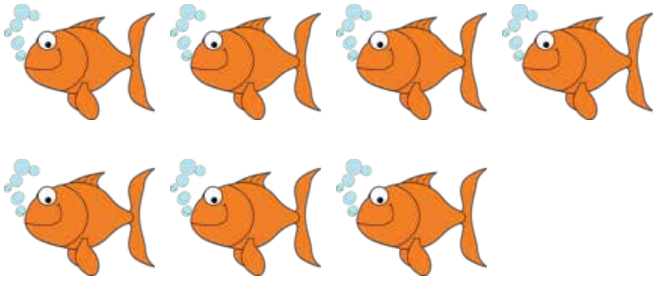

☐ − ☐ = ☐

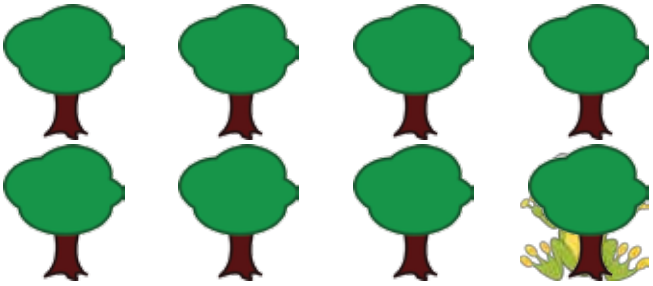

☐ − ☐ = ☐

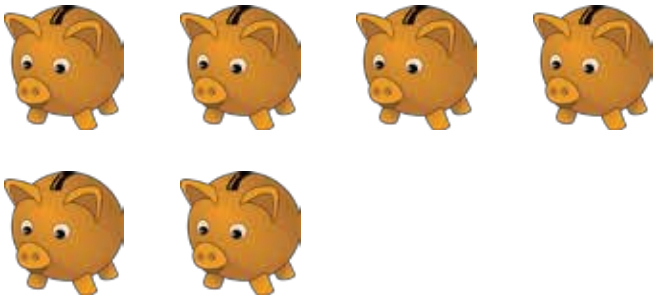

☐ − ☐ = ☐

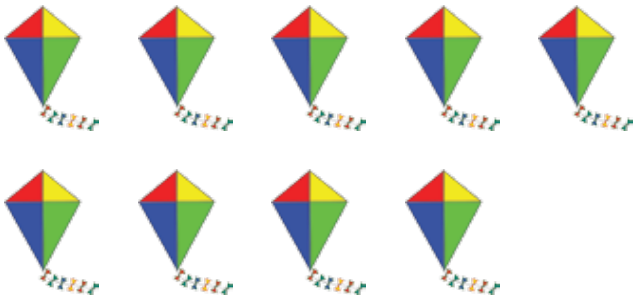

☐ − ☐ = ☐

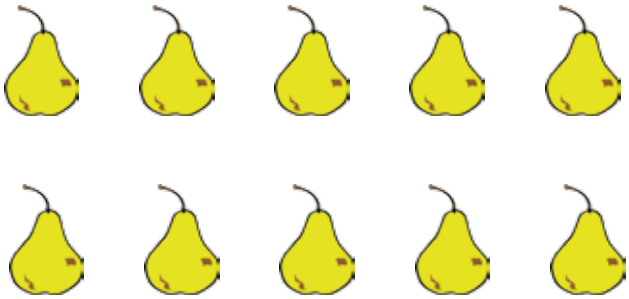

☐ − ☐ = ☐

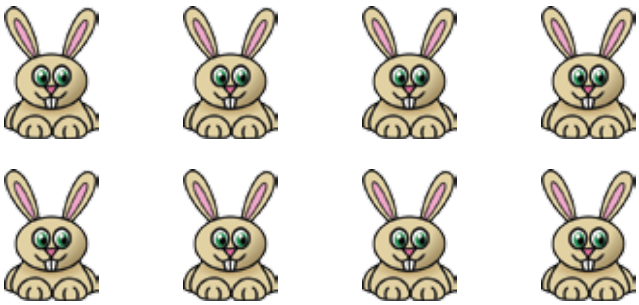

☐ − ☐ = ☐

copyright: www.mathinenglish.com

Answers

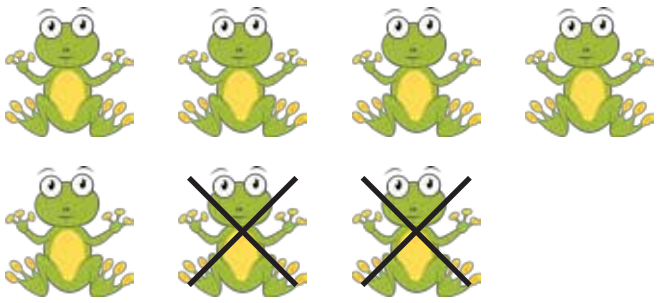

7 − 2 = 5

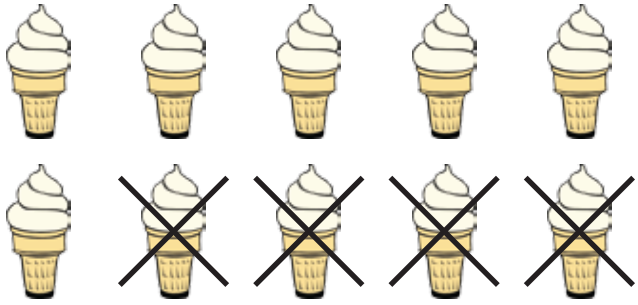

10 − 4 = 6

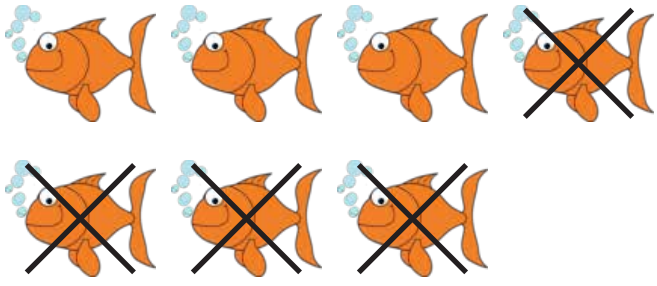

7 − 4 = 3

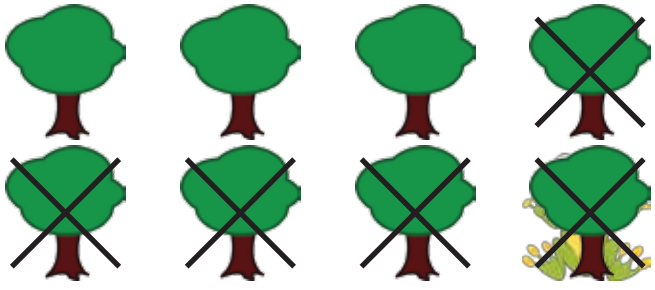

8 − 5 = 3

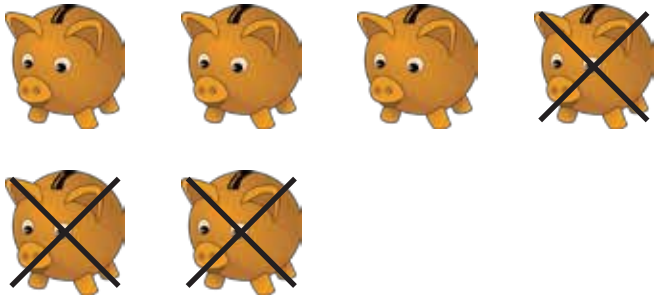

6 − 3 = 3

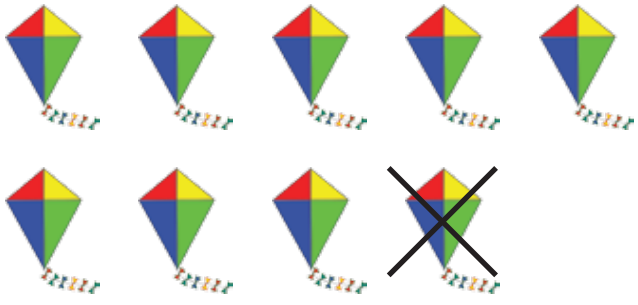

9 − 8 = 1

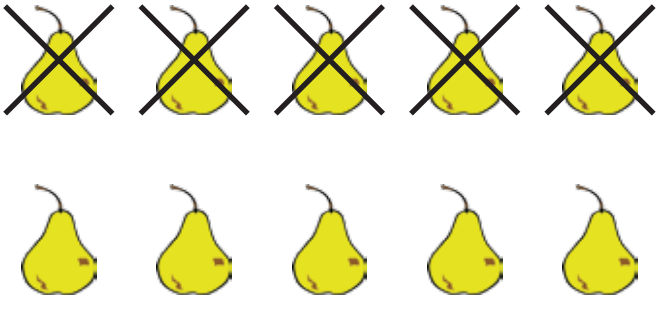

10 − 5 = 5

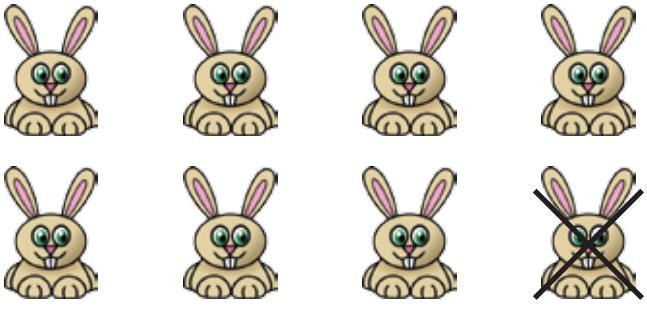

8 − 1 = 7

copyright: www.mathinenglish.com