What is the Subtraction Sentence?

Name: _____ Score: _____

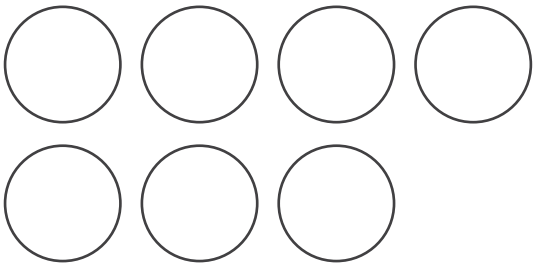

☐ − ☐ = ☐

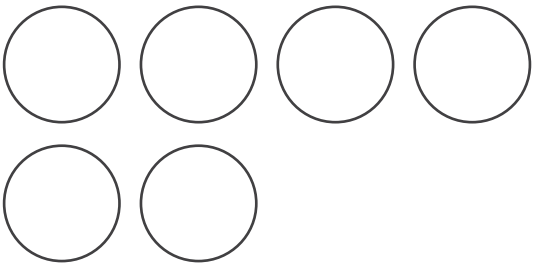

☐ − ☐ = ☐

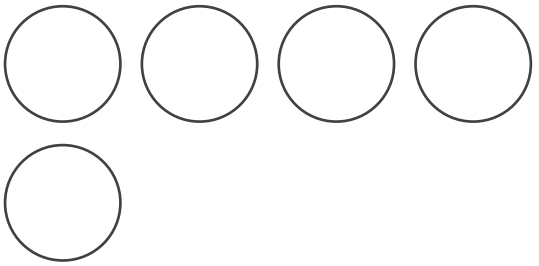

☐ − ☐ = ☐

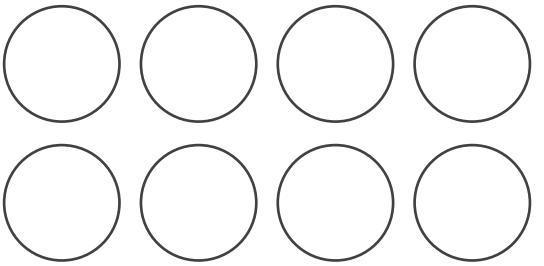

☐ − ☐ = ☐

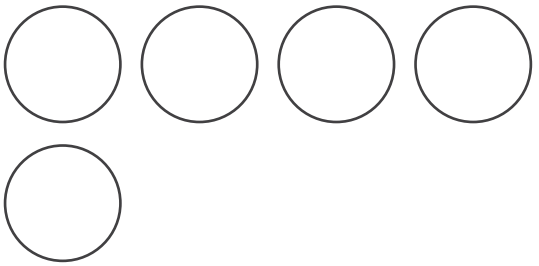

☐ − ☐ = ☐

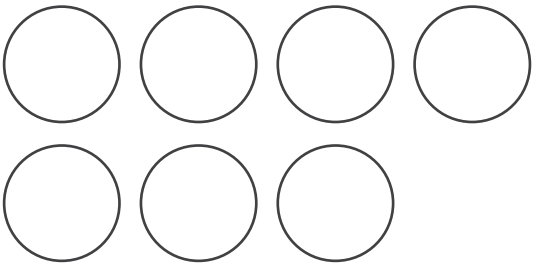

☐ − ☐ = ☐

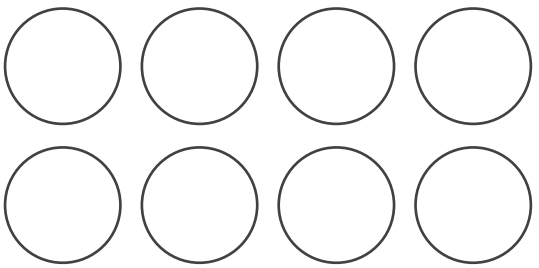

☐ − ☐ = ☐

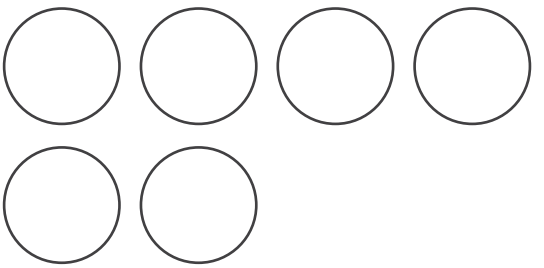

☐ − ☐ = ☐

copyright: www.mathinenglish.com

Answers

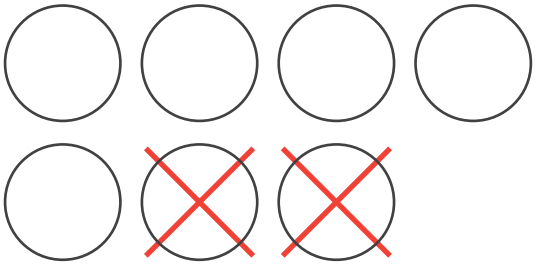

7 − 2 = 5

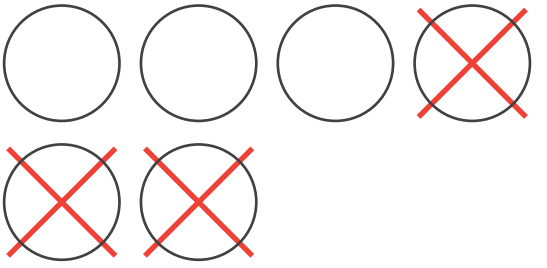

6 − 3 = 3

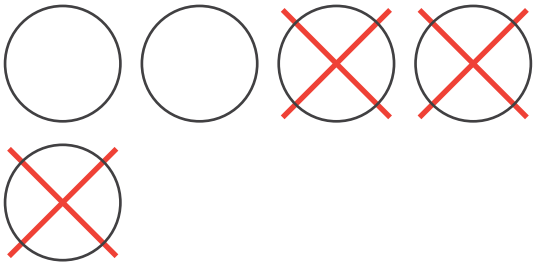

5 − 3 = 2

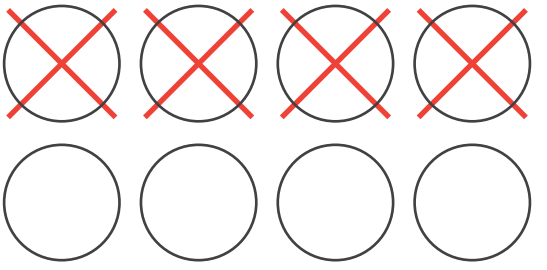

8 − 4 = 4

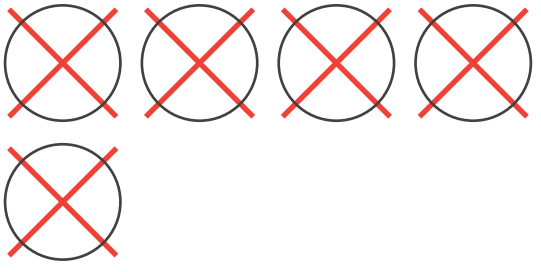

5 − 5 = 0

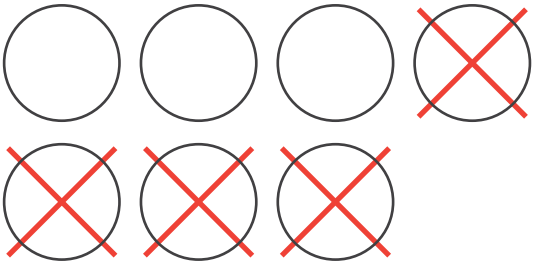

7 − 4 = 3

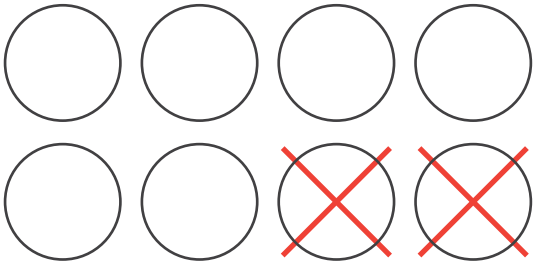

8 − 2 = 6

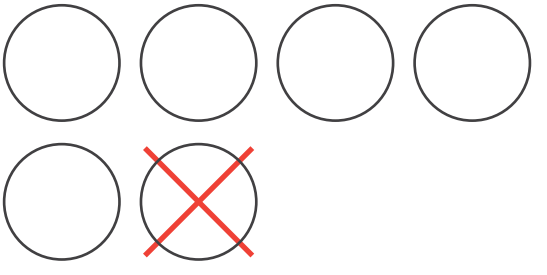

6 − 1 = 5

copyright: www.mathinenglish.com