Comparing Vehicles

Name: _____ Class: _____

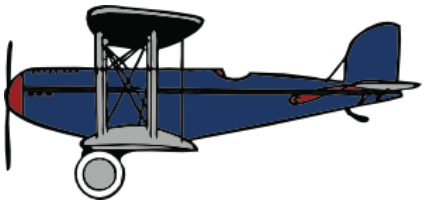

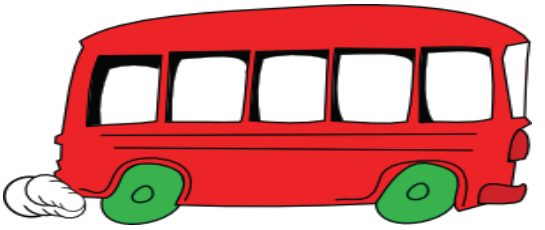

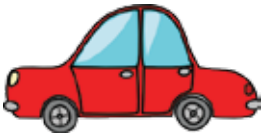

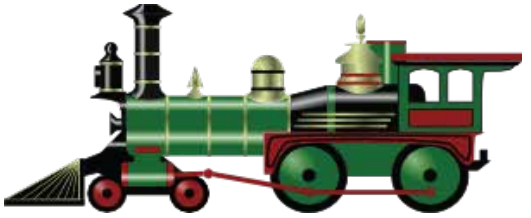

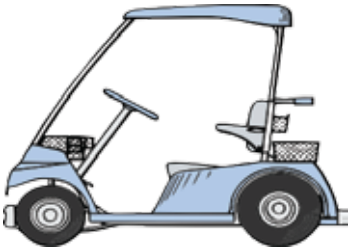

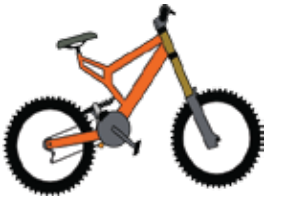

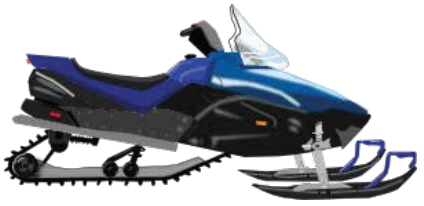

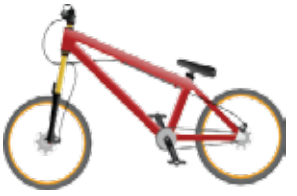

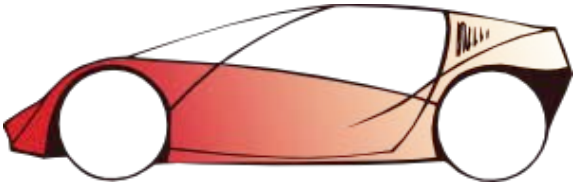

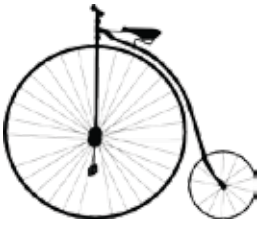

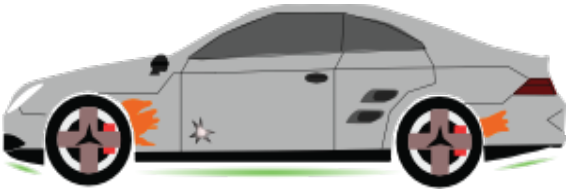

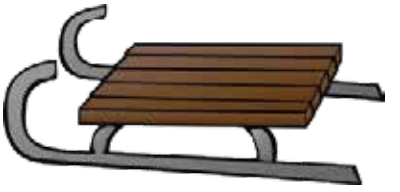

Compare the vehicles in each row and number them from 1 to 3, with 1 being the longest and 3 being the shortest vehicle.

copyright: www.mathinenglish.com

Answers

Compare the vehicles in each row and number them from 1 to 3, with the 1 being the longest and the 3 being the shortest vehicle.

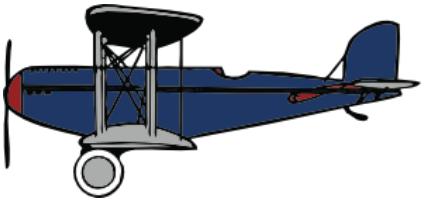

2

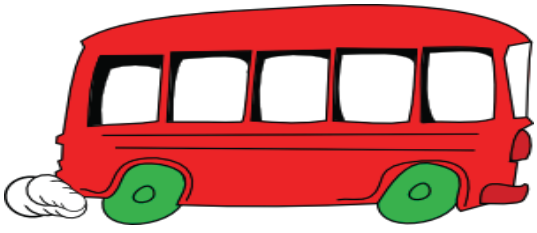

1

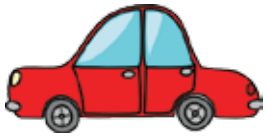

3

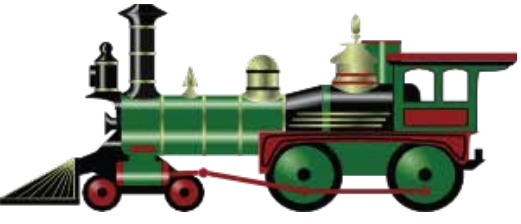

1

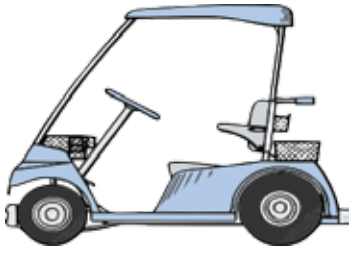

2

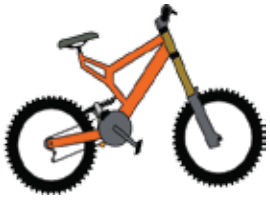

3

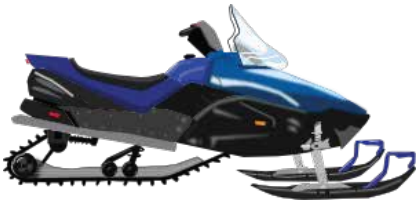

2

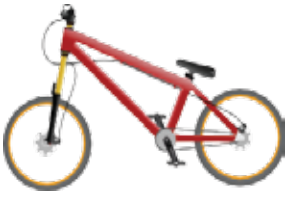

3

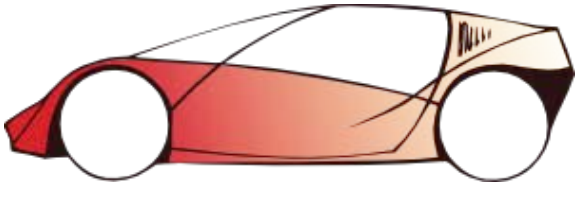

1

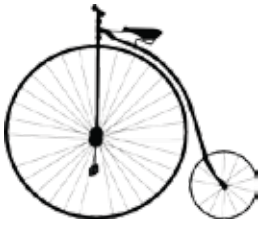

3

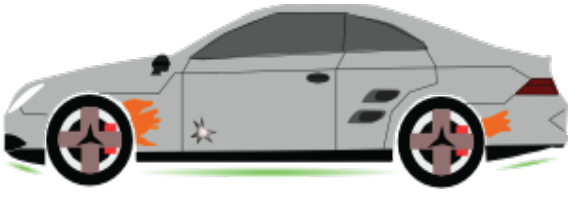

1

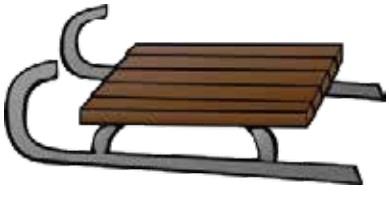

2

copyright: www.mathinenglish.com