Groups of 7 and 8

Name: _____ Class: _____

1.

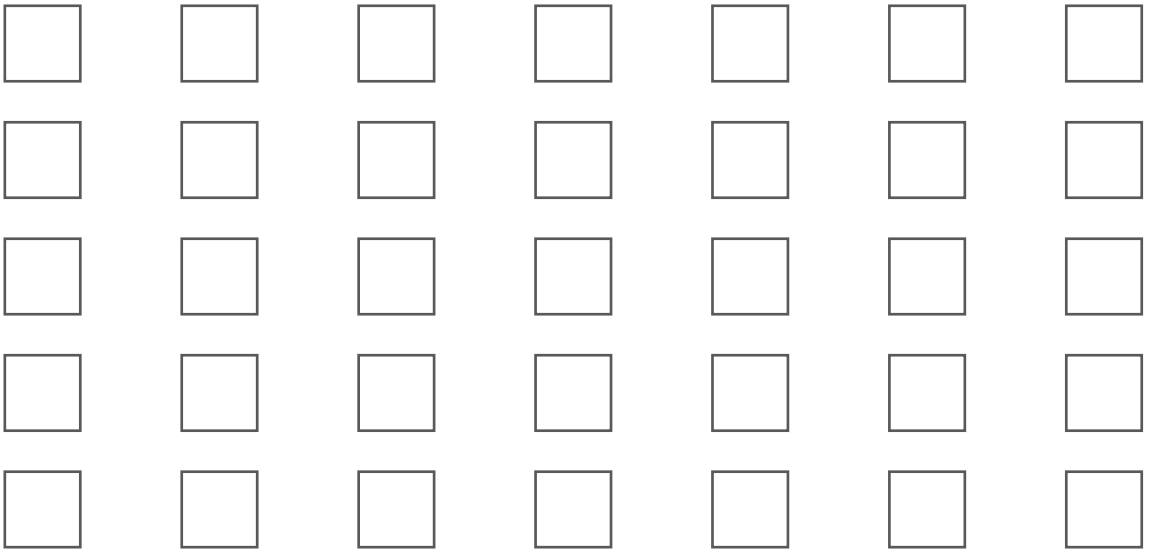

Make groups of 7 squares. Give each group a different color.

How many squares are there? _____

How many groups of 7 are there? _____

2.

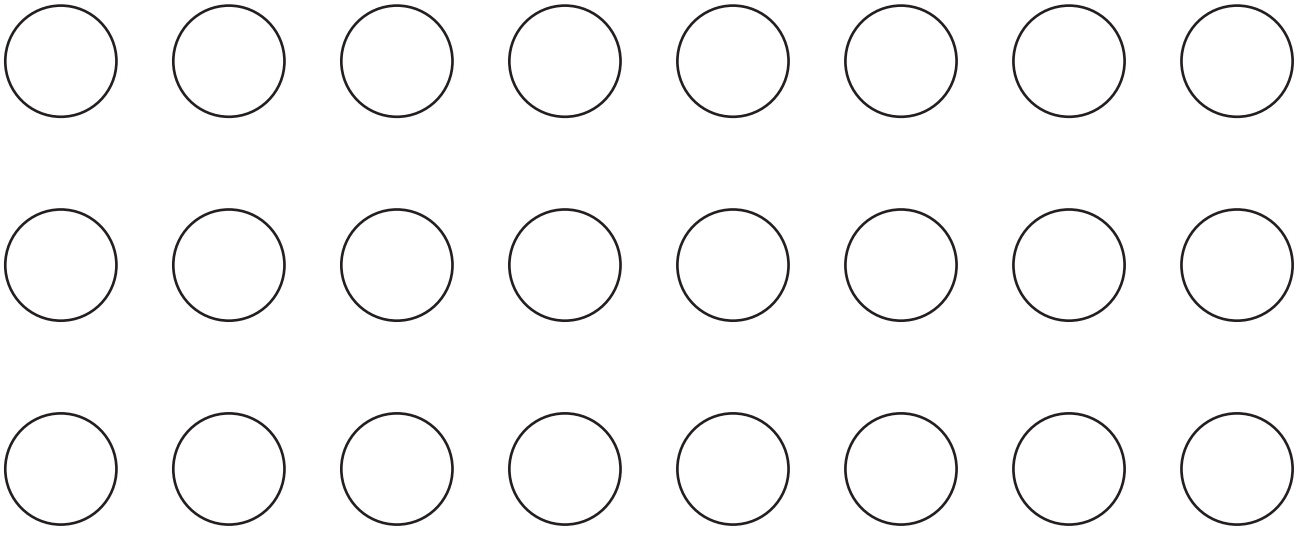

Make groups of 8 circles. Give each group a different color.

How many circles are there? _____

How many groups of 8 are there? _____

copyright: www.mathinenglish.com

Answers

Other groups/combinations are possible of course.

1.

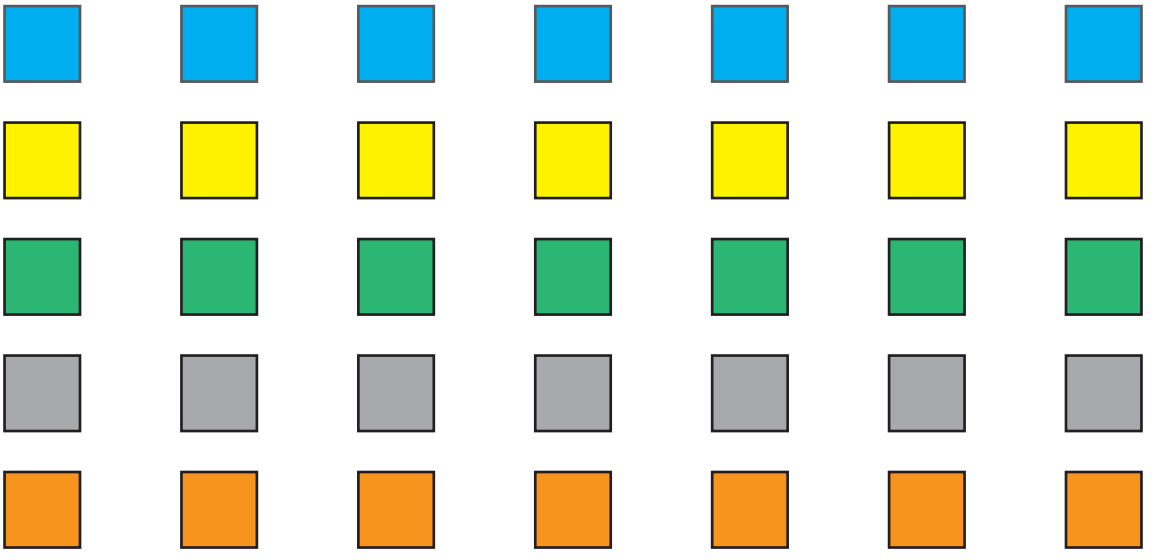

Make groups of 7 squares. Give each group a different color.

How many squares are there? 35 squares

How many groups of 7 are there? 5 groups

2.

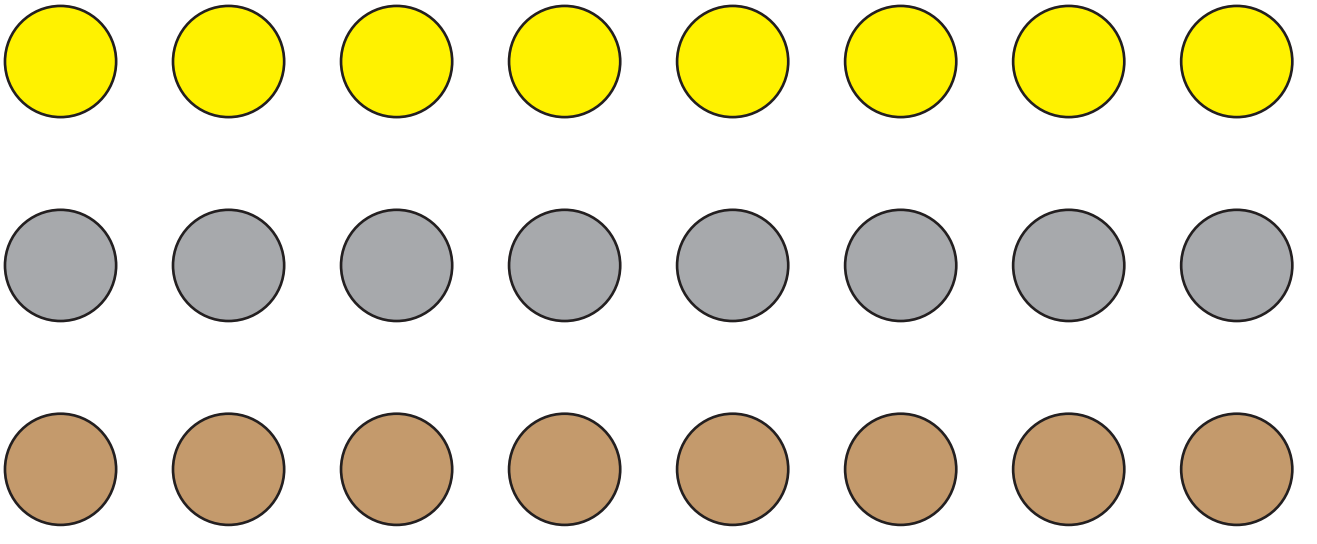

Make groups of 8 circles. Give each group a different color.

How many circles are there? 24 circles

How many groups of 8 are there? 3 groups

copyright: www.mathinenglish.com