Which one is longer?

Name: _____ Class: _____

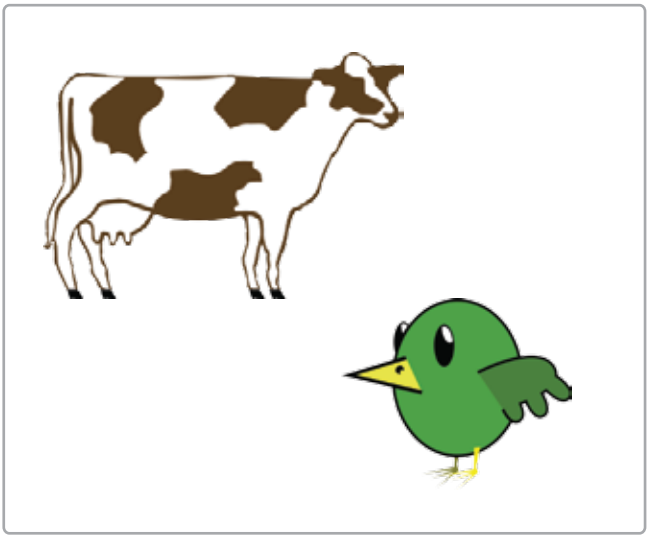

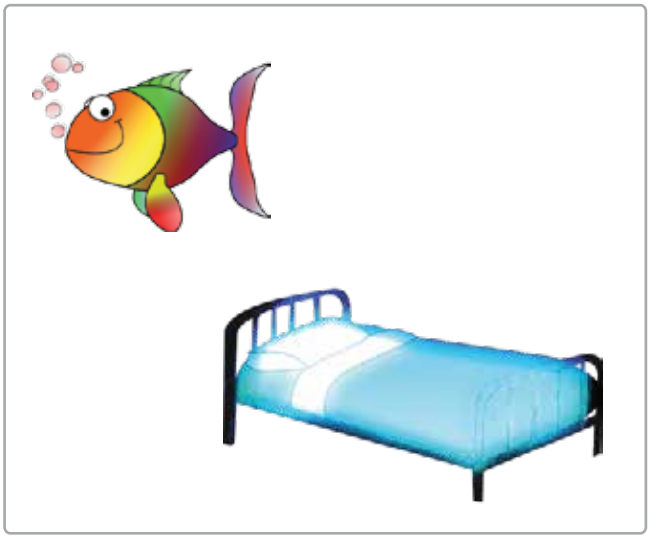

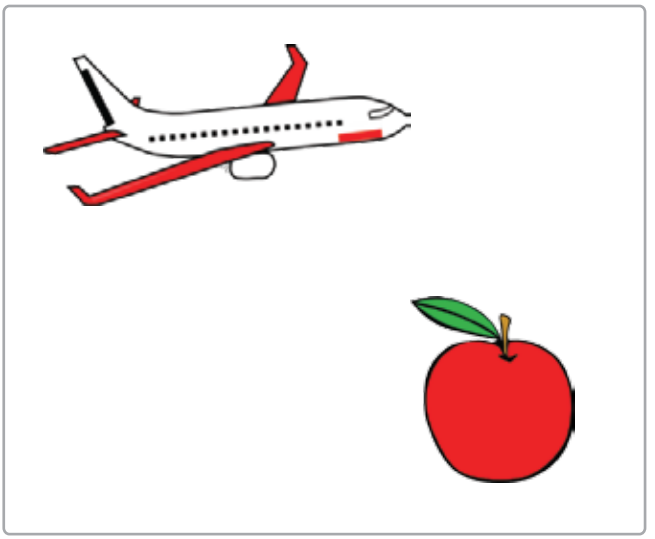

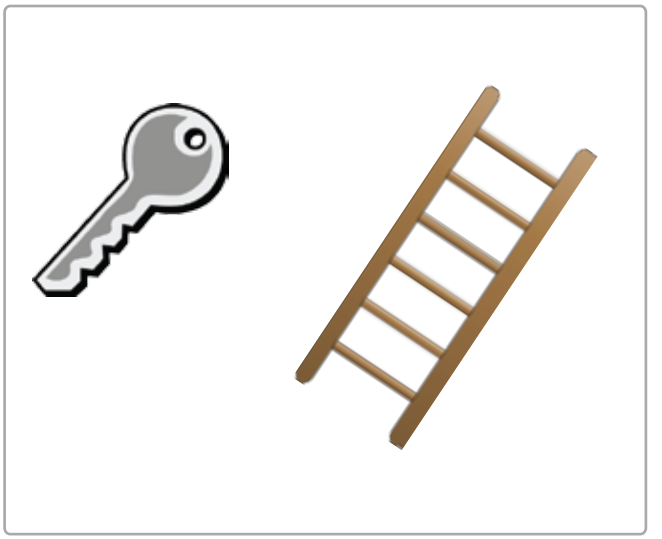

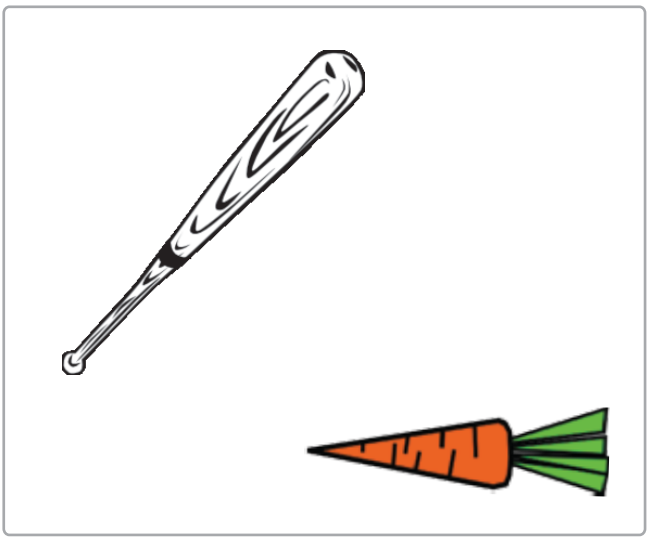

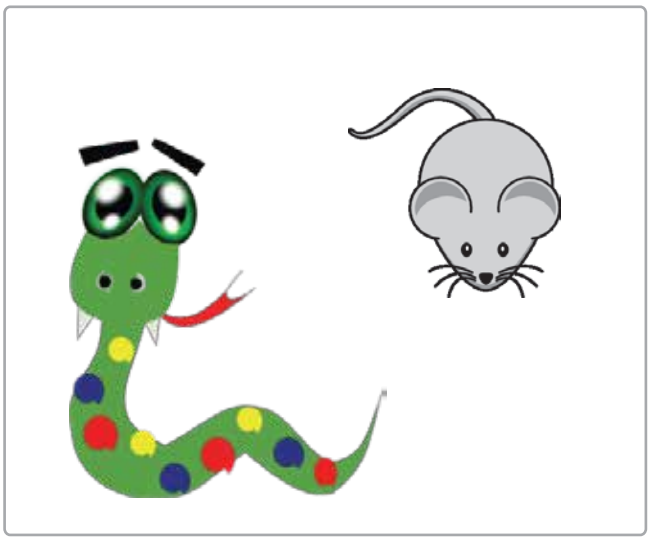

Circle the item that is longer in your opinion.

copyright: www.mathinenglish.com

Answers

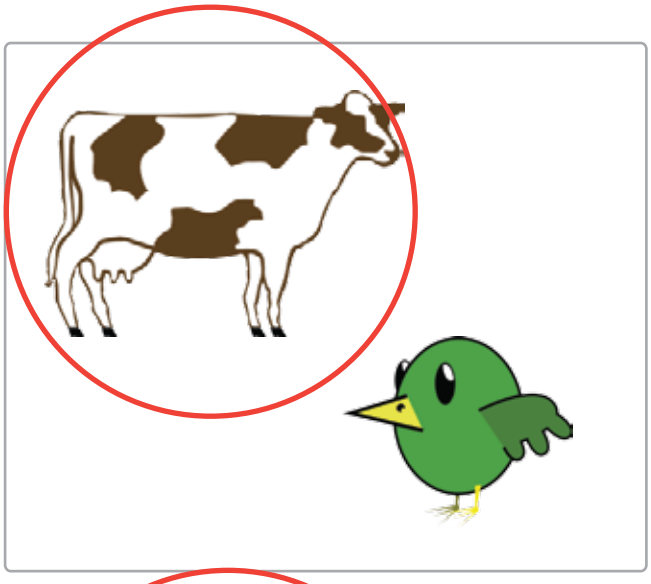

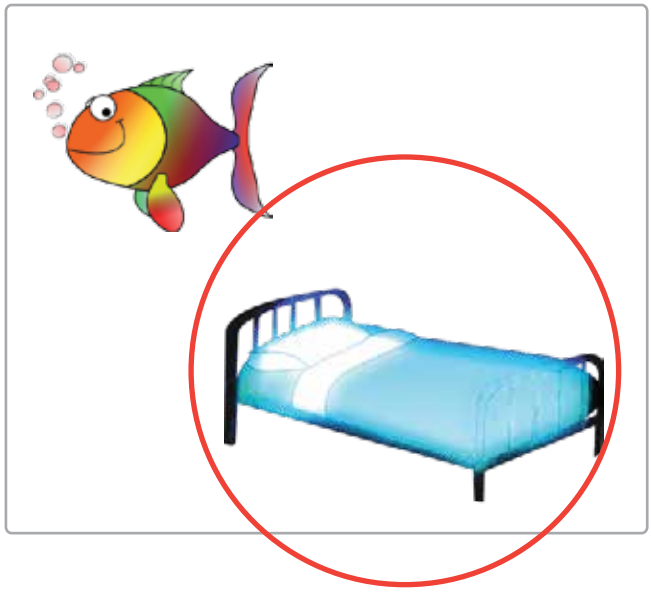

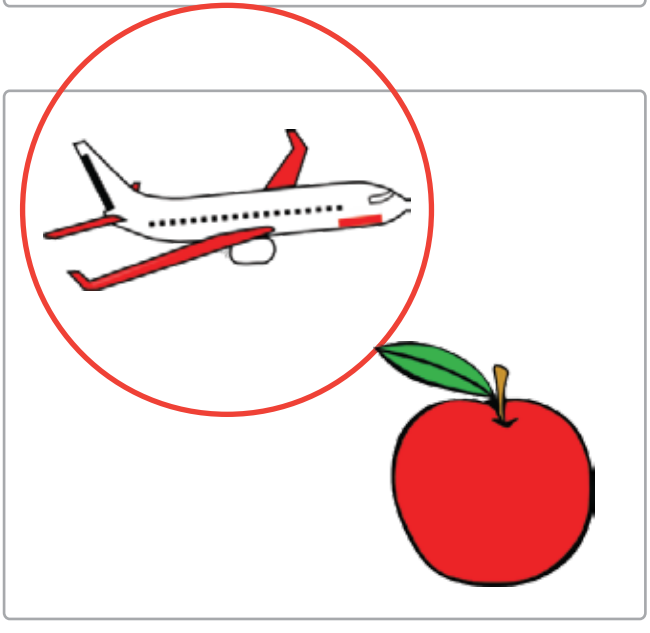

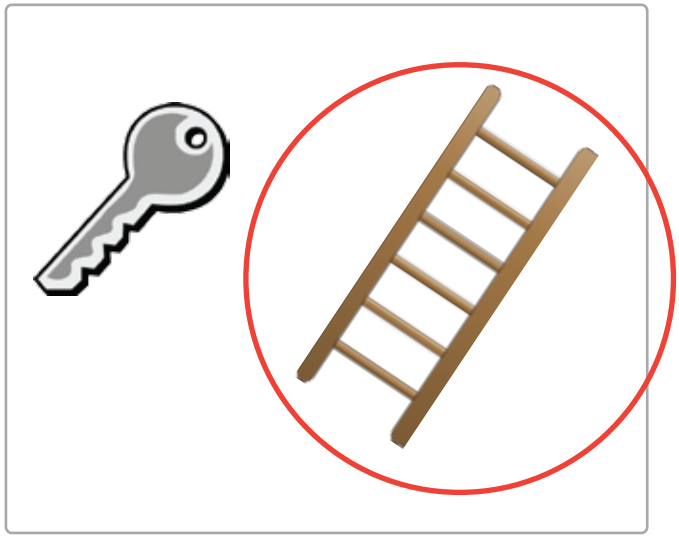

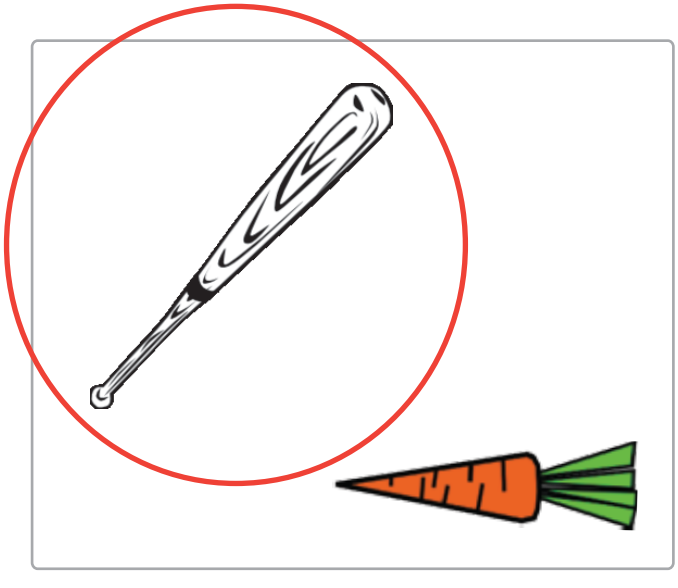

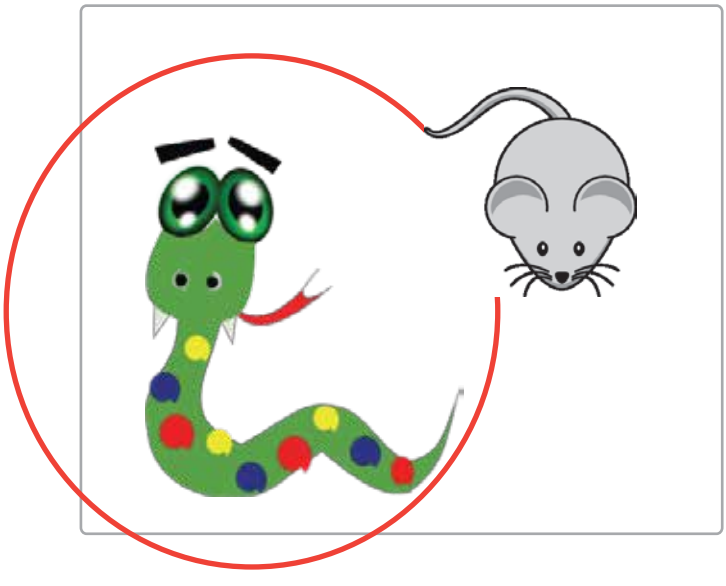

Circle the item that is longer in your opinion.

copyright: www.mathinenglish.com