Favorite Pets

Name: _____ Score: _____

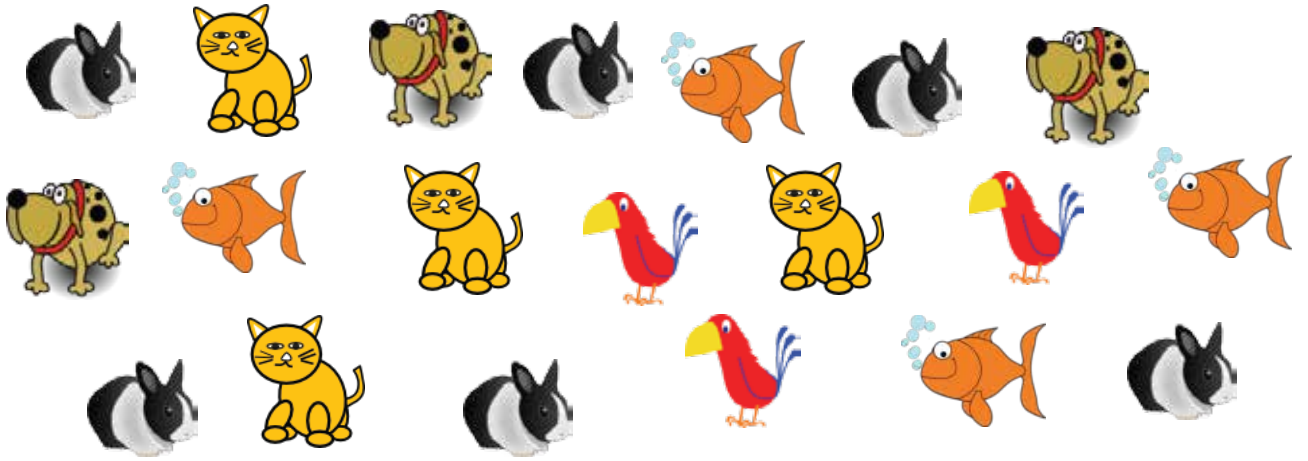

The teacher asked the students about their favorite pets. The following pictures show which pet each student liked the most. Use the information to answer the questions.

1)

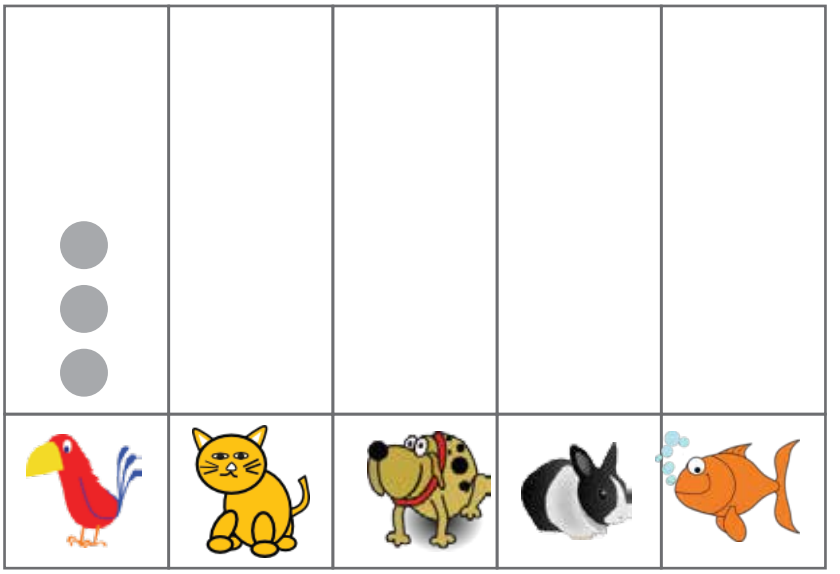

Count the pets and complete the graph. Use a ● for 1 pet animal.

2) Which animal was the students' most favorite pet?

3) How many students liked the cat the most?

4) How many students did not have a parrot as favorite pet?

5) How many pets are there altogether?

copyright: www.mathinenglish.com

Answers

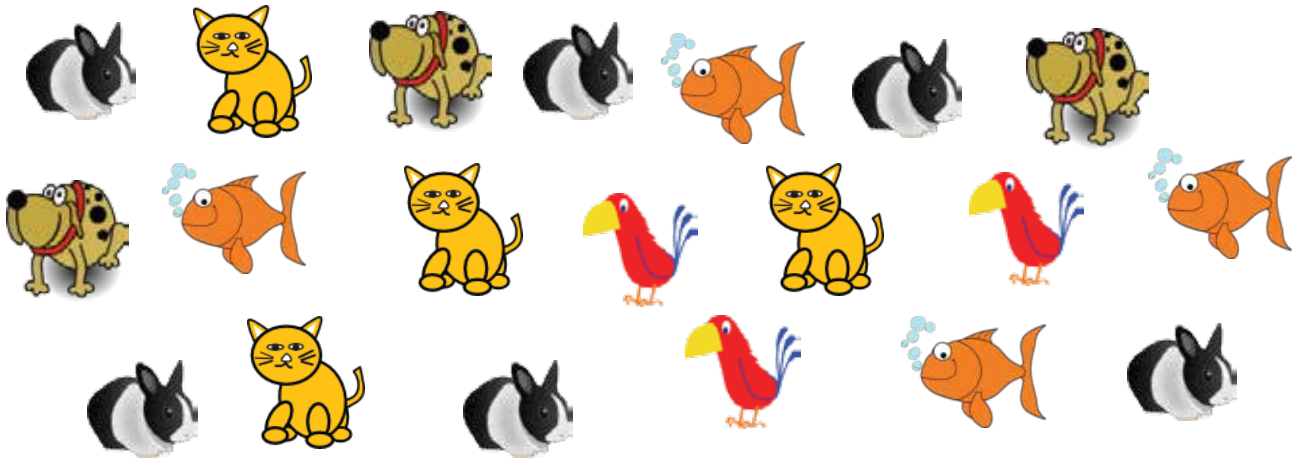

The teacher asked the students about their favorite pets. The following pictures show which pet each student liked the most. Use the information to answer the questions.

1)

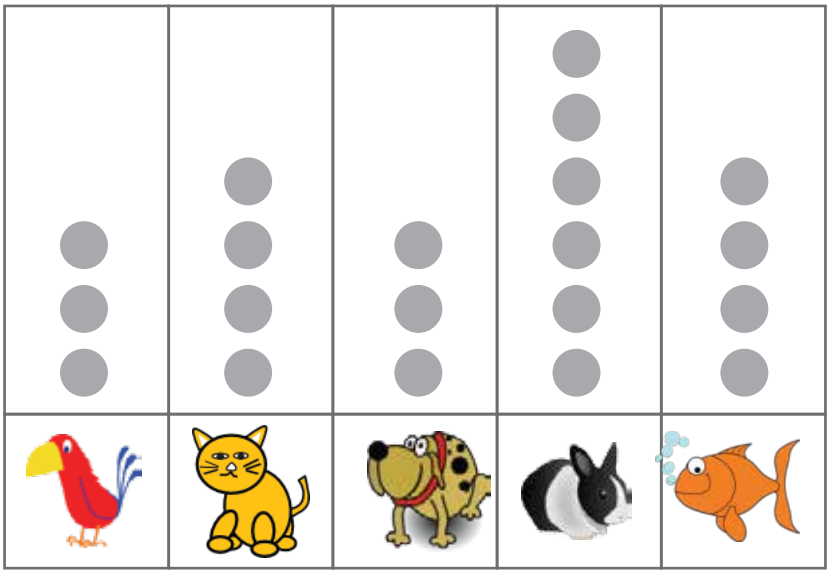

Count the pets and complete the graph. Use a ● for 1 pet animal.

2) Which animal was the students' most favorite pet?

The rabbit

3) How many students liked the cat the most?

4 students

4) How many students did not have a parrot as favorite pet?

17 students

5) How many pets are there altogether?

20 pets

copyright: www.mathinenglish.com