Counting Shapes

Name: _____ Class: _____

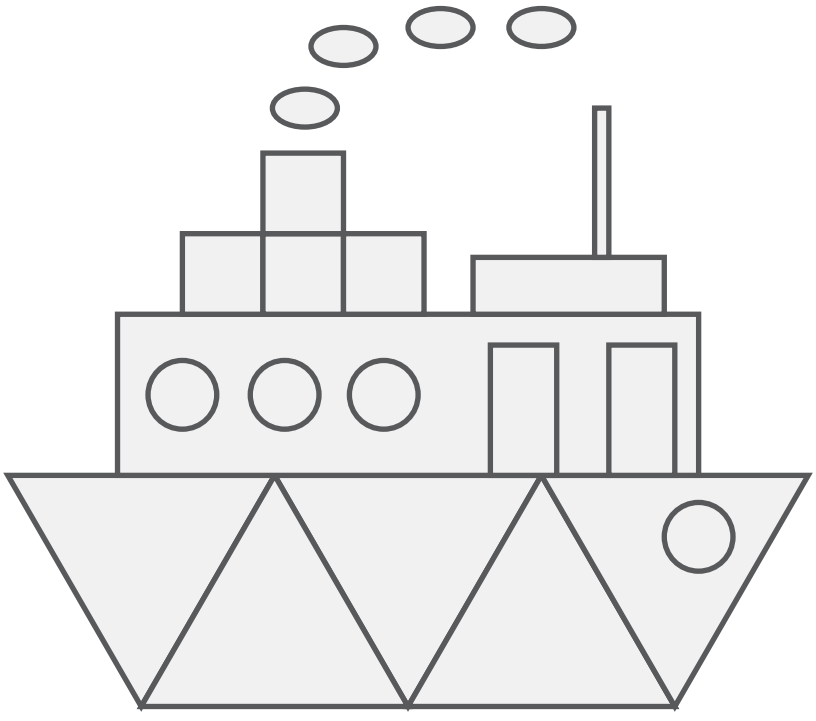

Count the basic shapes in each figure

squares _____

rectangles _____

triangles _____

circles _____

ovals _____

stars _____

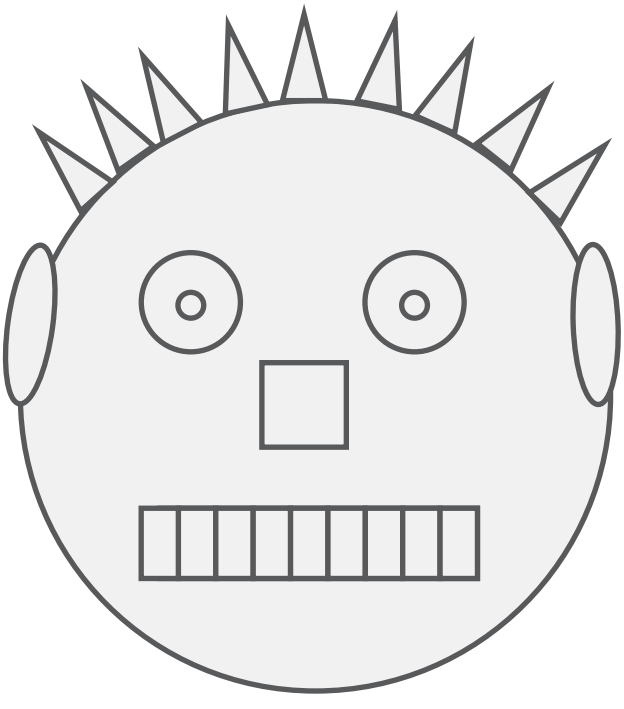

squares _____

rectangles _____

triangles _____

circles _____

ovals _____

stars _____

copyright: www.mathinenglish.com

Answers

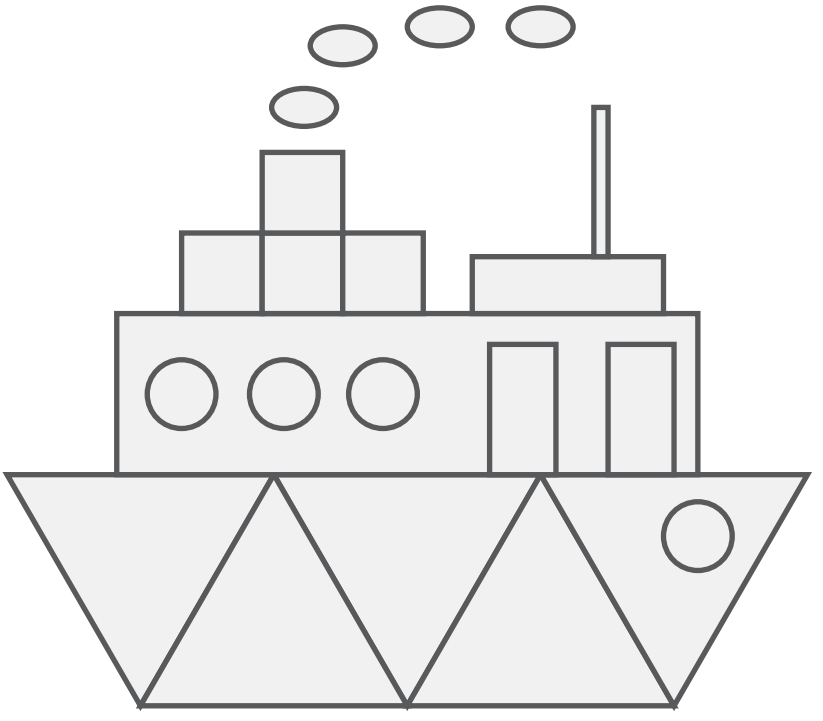

Count the basic shapes in each figure

squares 4

rectangles 5

triangles 5

circles 4

ovals 4

stars 0

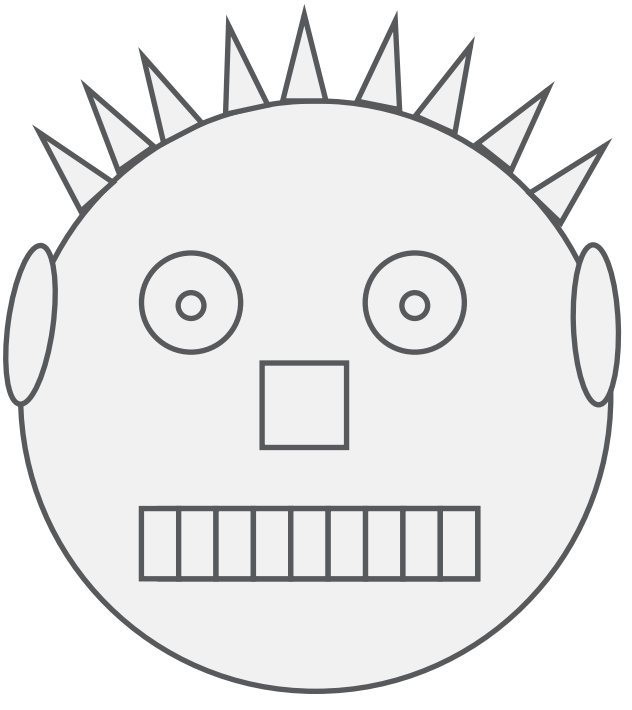

squares 1

rectangles 9

triangles 9

circles 5

ovals 2

stars 0

copyright: www.mathinenglish.com