Triangles

Are the following shapes triangles, or not?

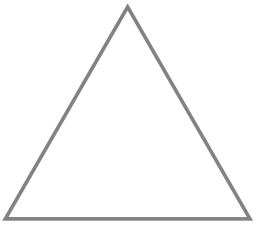

yes no

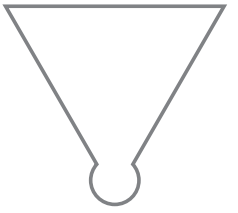

yes no

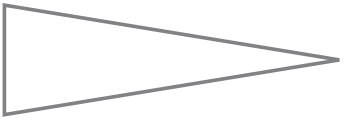

yes no

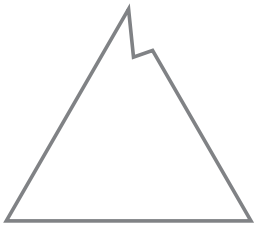

yes no

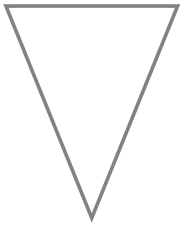

yes no

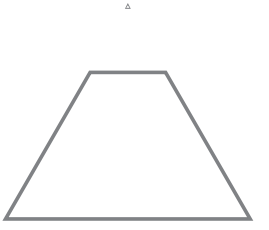

yes no

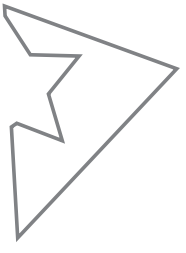

yes no

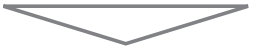

yes no

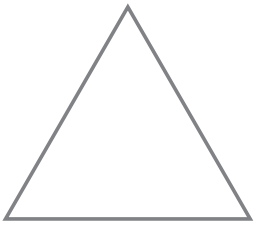

yes no

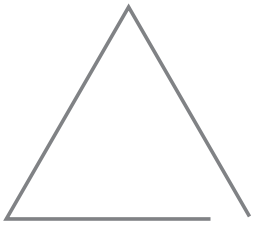

yes no

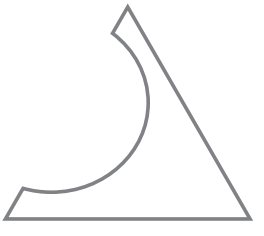

yes no

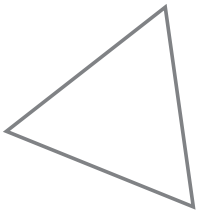

yes no

Triangles

Are the following shapes triangles, or not?

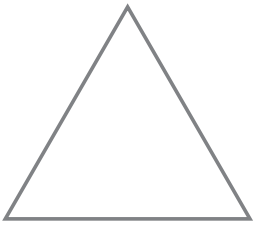

yes no

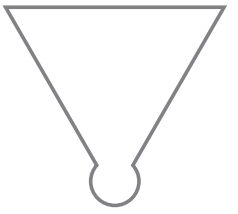

yes no

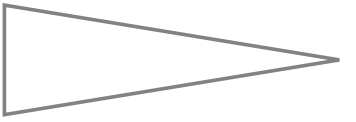

yes no

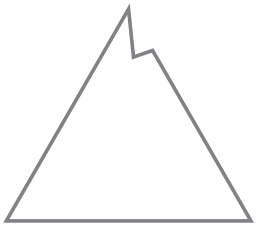

yes no

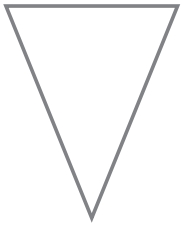

yes no

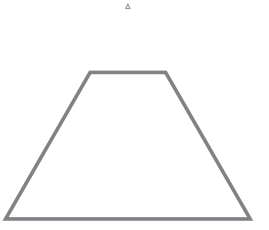

yes no

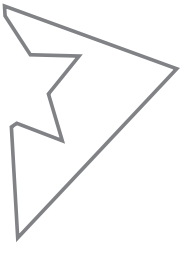

yes no

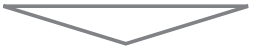

yes no

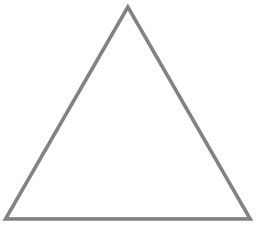

yes no

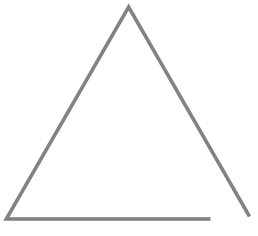

yes no

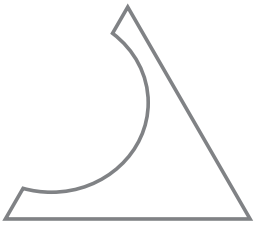

yes no

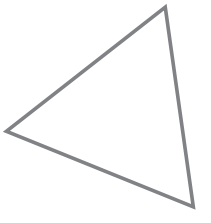

yes no