Counting money?

Count the coins, and write your answer in Euro cents

1C 1C 1C 1C 1C 1C 1C _____ cents

1C 1C 1C 1C 1C 1C

1C 1C 1C 1C 1C 1C _____

2C 2C 2C 2C 2C 2C

2C 2C 2C 2C 2C 2C _____

5C 5C 5C 5C 5C 5C _____

10C 10C 10C 10C 10C 10C _____

20C 20C 20C 20C _____

50C 50C _____

50C 10C 10C 10C 10C _____

Counting money?

Count the coins, and write your answer in Euro cents

1C 1C 1C 1C 1C 1C 1C

7 cents

1C 1C 1C 1C 1C 1C

1C 1C 1C 1C 1C 1C

12 cents

2C 2C 2C 2C 2C 2C

2C 2C 2C 2C 2C 2C

24 cents

5C 5C 5C 5C 5C 5C

30 cents

10C 10C 10C 10C 10C 10C

60 cents

20C 20C 20C 20C

80 cents

50C 50C

100 cents

50C 10C 10C 10C 10C

90 cents