True or False

Are the following statements true (T) or false (F) ?

10 € 10 | 10 € 10 | 5 € 5 is the same as 25 Euro _____

20 € 20 | 20 € 20 | 10 € 10 is more than 60 Euro _____

5 € 5 | 5 € 5 | 5 € 5 is less than 20 Euro _____

20 € 20 | 50 € 50 | 10 € 10 is the same as 60 Euro _____

50 € 50 | 10 € 10 | 10 € 10 is the same as 70 Euro _____

10 € 10 | 10 € 10 | 10 € 10 is more than 50 Euro _____

20 € 20 | 20 € 20 | 20 € 20 is more than 50 Euro _____

50 € 50 | 10 € 10 | 5 € 5 is the same as 65 Euro _____

50 € 50 | 20 € 20 | 20 € 20 is more than 80 Euro _____

50 € 50 | 5 € 5 | 5 € 5 is the same as 70 Euro _____

True or False

Are the following statements true (T) or false (F) ?

10 € 10 | 10 € 10 | 5 € 5 is the same as 25 Euro T

20 € 20 | 20 € 20 | 10 € 10 is more than 60 Euro F

5 € 5 | 5 € 5 | 5 € 5 is less than 20 Euro T

20 € 20 | 50 € 50 | 10 € 10 is the same as 60 Euro F

50 € 50 | 10 € 10 | 10 € 10 is the same as 70 Euro T

10 € 10 | 10 € 10 | 10 € 10 is more than 50 Euro F

20 € 20 | 20 € 20 | 20 € 20 is more than 50 Euro T

50 € 50 | 10 € 10 | 5 € 5 is the same as 65 Euro T

50 € 50 | 20 € 20 | 20 € 20 is more than 80 Euro T

50 € 50 | 5 € 5 | 5 € 5 is the same as 70 Euro F