Comparing Money

Compare the sets of notes and coins and write >, < or =

10B | 20 B 20 | 20 B 20 | ☐ | 20 B 20 | 20 B 20 | 20 B 20

20 B 20 | 20 B 20 | 20 B 20 | ☐ | 50 B 50 | 10B

50 B 50 | 20 B 20 | 20 B 20 | ☐ | 100 B 100

50 B 50 | 20 B 20 | ☐ | 50 B 50 | 10B | 10B | 10B

10B | 10B | 20 B 20 | 50 B 50 | ☐ | 50 B 50 | 20 B 20

50 B 50 | 50 B 50 | ☐ | 100 B 100

10B | 10B | 50 B 50 | 20 B 20 | ☐ | 50 B 50 | 50 B 50

Comparing Money

Compare the sets of notes and coins and write >, < or =

10B | 20 B 20 | 20 B 20 | < | 20 B 20 | 20 B 20 | 20 B 20

20 B 20 | 20 B 20 | 20 B 20 | = | 50 B 50 | 10B

50 B 50 | 20 B 20 | 20 B 20 | < | 100 B 100

50 B 50 | 20 B 20 | < | 50 B 50 | 10B | 10B | 10B

10B | 10B | 20 B 20 | 50 B 50 | > | 50 B 50 | 20 B 20

50 B 50 | 50 B 50 | = | 100 B 100

10B | 10B | 50 B 50 | 20 B 20 | < | 50 B 50 | 50 B 50