Counting money?

Count the banknotes, and write your answer in Baht

20 B 20 | 20 B 20 | 20 B 20 _____ Baht

20 B 20 | 20 B 20 | 10 B _____

20 B 20 | 10 B | 10 B | 10 B _____

50 B 50 | 20 B 20 | 20 B 20 _____

50 B 50 | 20 B 20 | 10 B _____

50 B 50 | 10 B | 10 B | 10 B _____

50 B 50 | 50 B 50 _____

20 B 20 | 10 B | 10 B | 10 B | 10 B _____

Counting money?

Count the banknotes, and write your answer in Baht

20 B 20 | 20 B 20 | 20 B 20 — 60 Baht

20 B 20 | 20 B 20 | 10B — 50 Baht

20 B 20 | 10B | 10B | 10B — 50 Baht

50 B 50 | 20 B 20 | 20 B 20 — 90 Baht

50 B 50 | 20 B 20 | 10B — 80 Baht

50 B 50 | 10B | 10B | 10B — 80 Baht

50 B 50 | 50 B 50 — 100 Baht

20 B 20 | 10B | 10B | 10B | 10B — 60 Baht