



Making equal groups

Can you divide the candies equally between the angry dog, the frog and the alien? Draw the candies in the boxes.





How many candies are there altogether? _____

How many candies does each one of them get? _____

Making equal groups

Can you divide the candies equally between the angry dog, the frog and the alien? Draw the candies in the boxes.



How many candies are there altogether? 30

How many candies does each one of them get? 10