Groups of 2 and 3

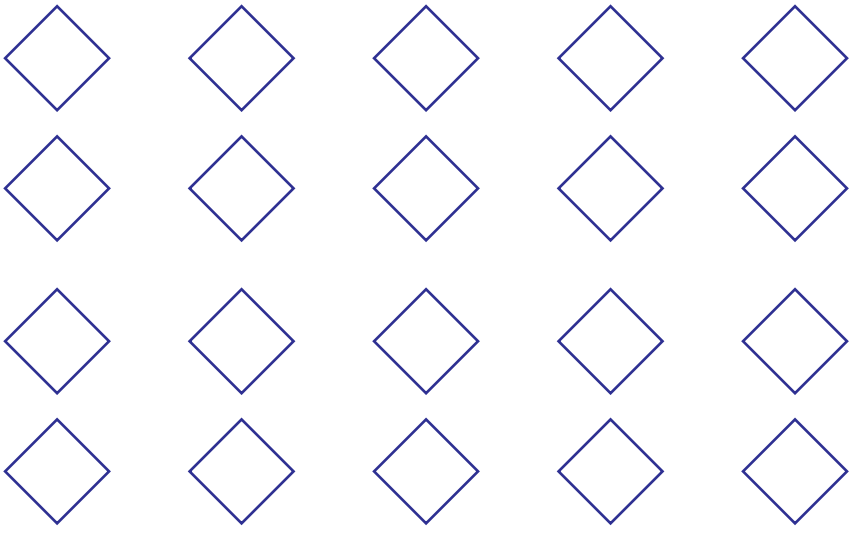

Circle groups of 2 diamonds

How many diamonds are there in total ? _____

How many groups of 2 diamonds can you make ? _____

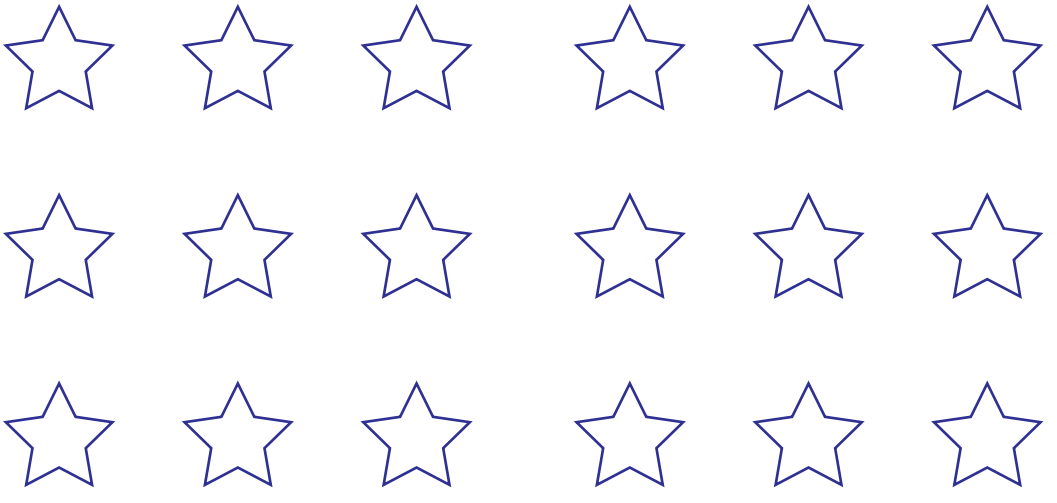

Circle groups of 3 stars

How many stars are there in total ? _____

How many groups of 3 stars can you make ? _____

Groups of 2 and 3

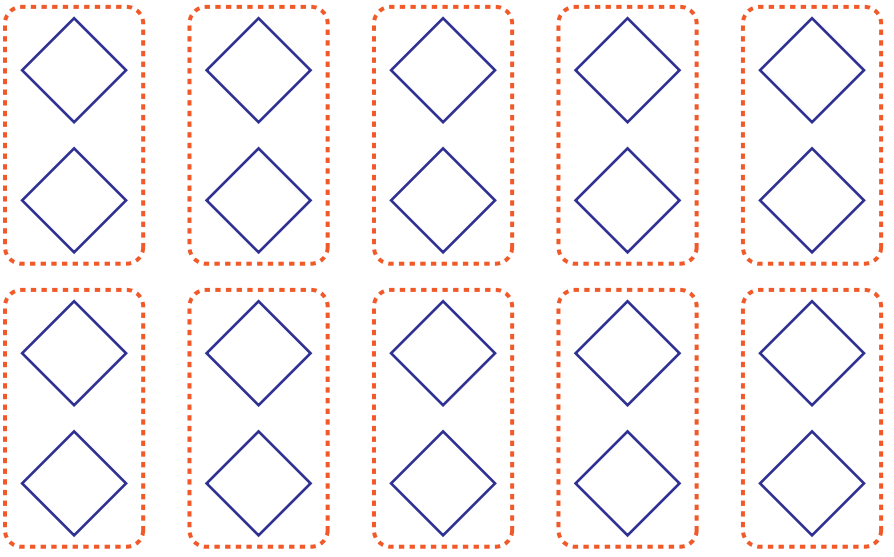

Circle groups of 2 diamonds

How many diamonds are there in total ? 20

How many groups of 2 diamonds can you make ? 10

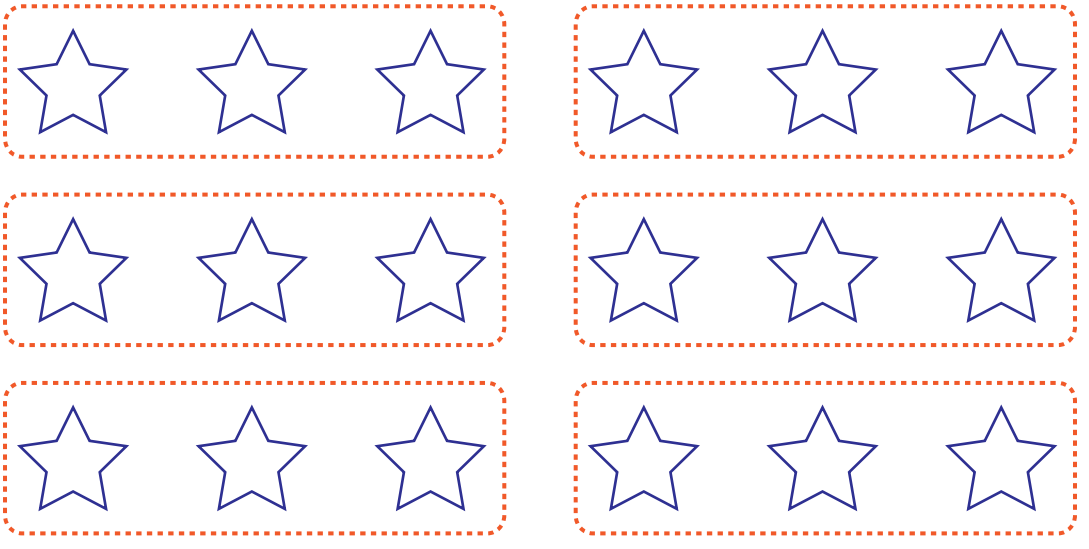

Circle groups of 3 stars

How many stars are there in total ? 18

How many groups of 3 stars can you make ? 6