# Groups of 8 and 9

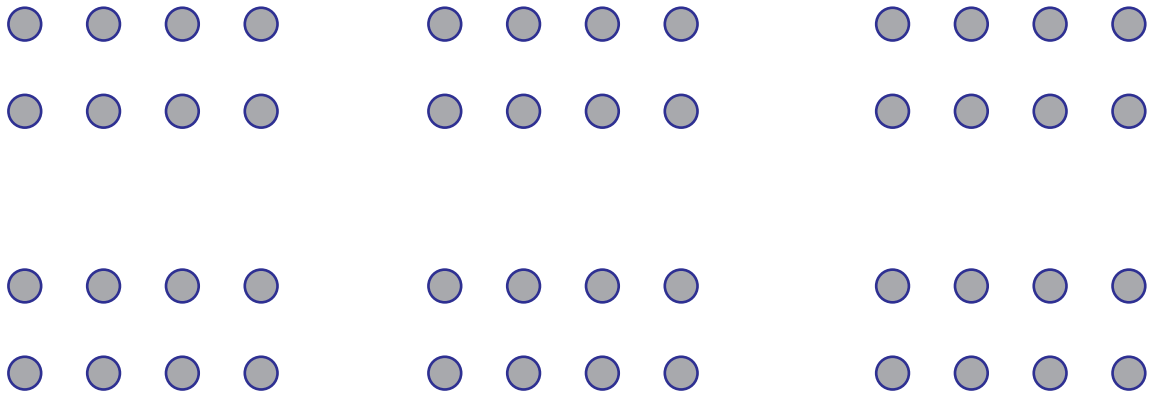

Circle groups of 8 dots

How many dots are there in total ? _____

How many groups of 8 dots can you make ? _____

---

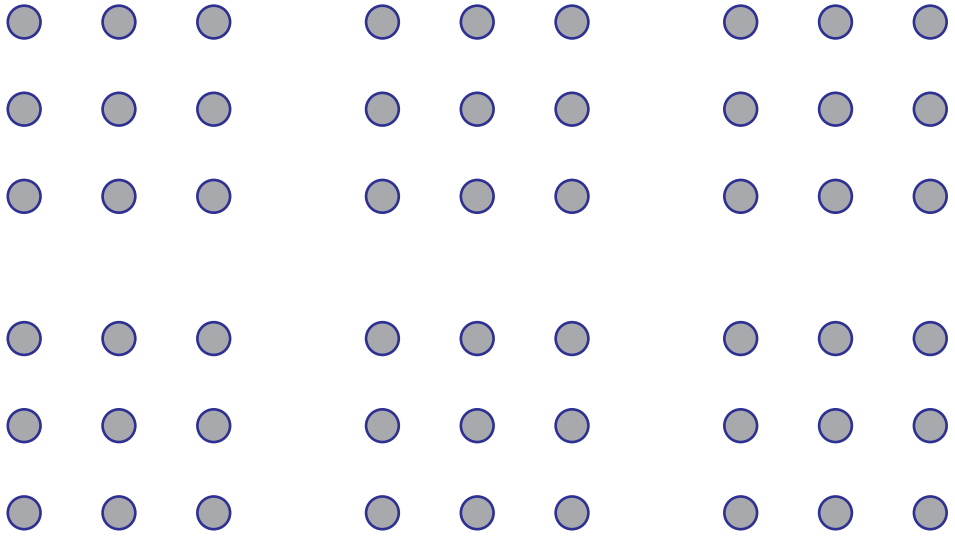

Circle groups of 9 dots

How many dots are there in total ? _____

How many groups of 9 dots can you make ? _____

# Groups of 8 and 9

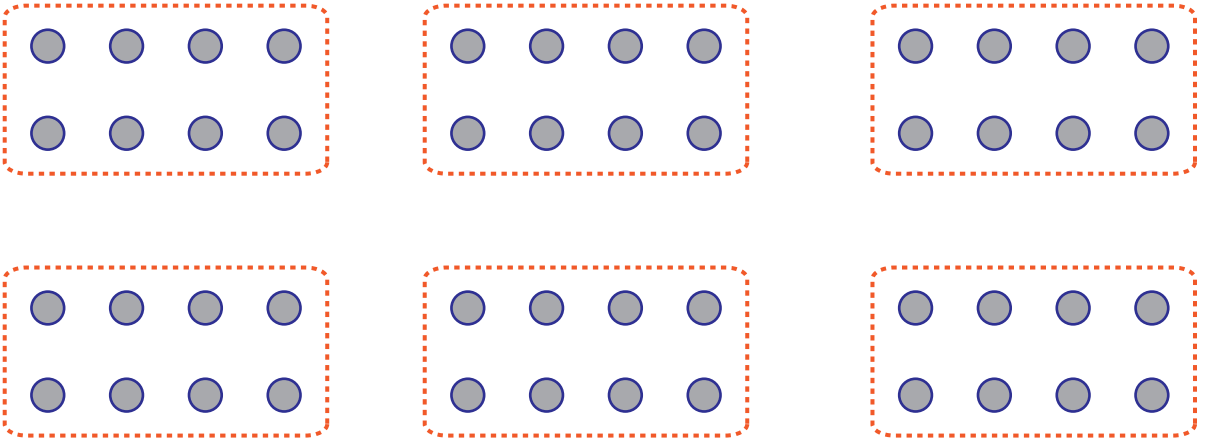

Circle groups of 8 dots

How many dots are there in total ? 48

How many groups of 8 dots can you make ? 6

---

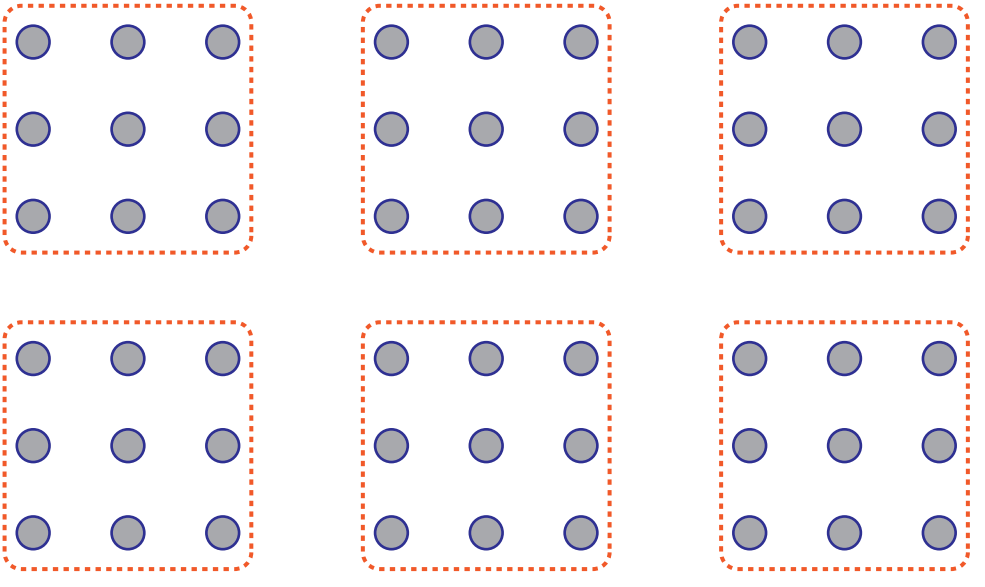

Circle groups of 9 dots

How many dots are there in total ? 54

How many groups of 9 dots can you make ? 6