Count and make data table

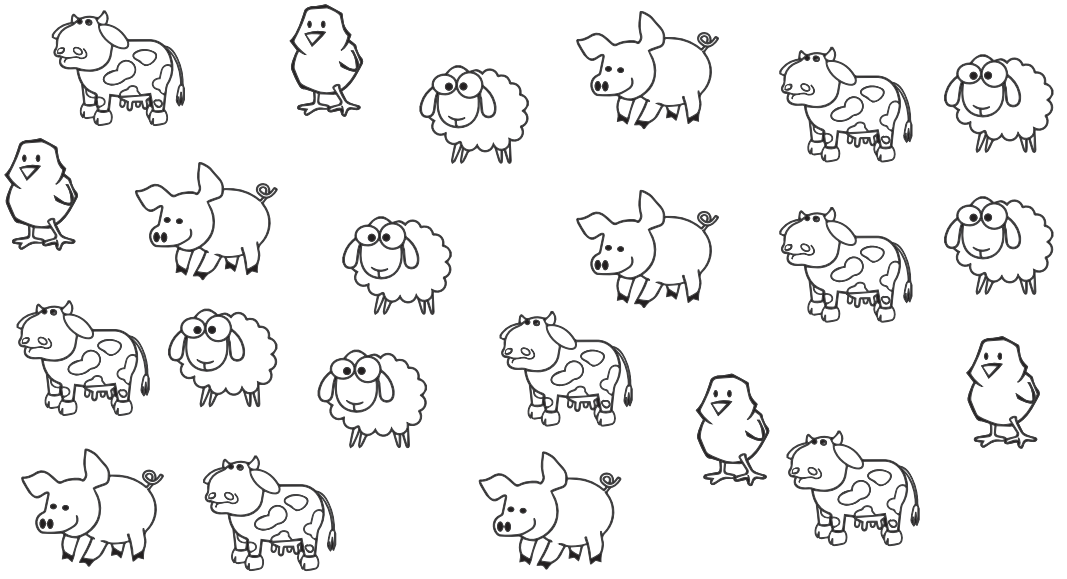

Count the farm animals and complete the data table

4			
chicks	cows	sheep	pigs

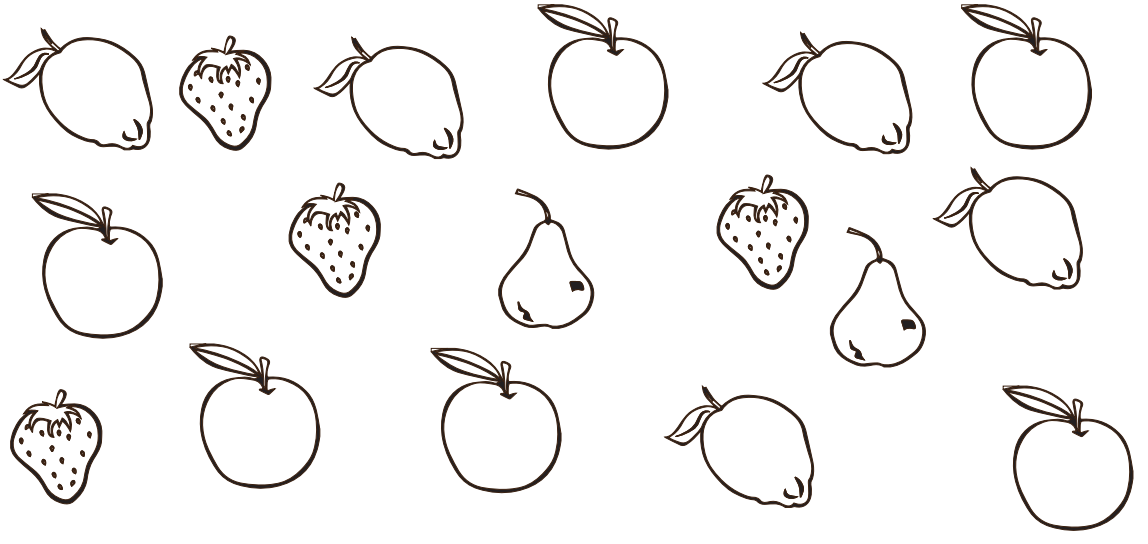

Count the fruits and complete the data table.

strawberries	pears	lemons	apples

Count and make data table

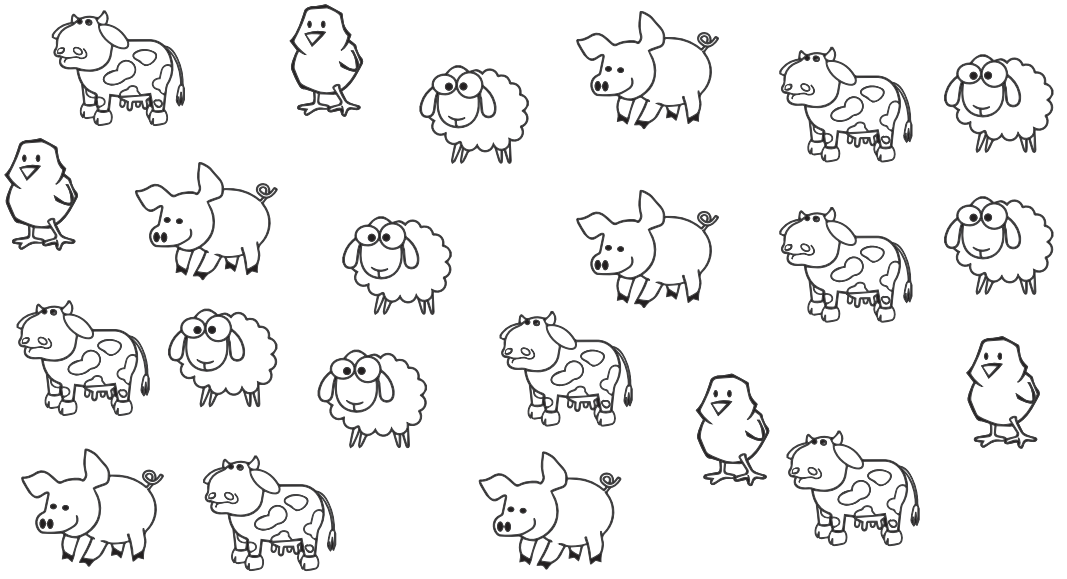

Count the farm animals and complete the data table

4	7	6	5
chicks	cows	sheep	pigs

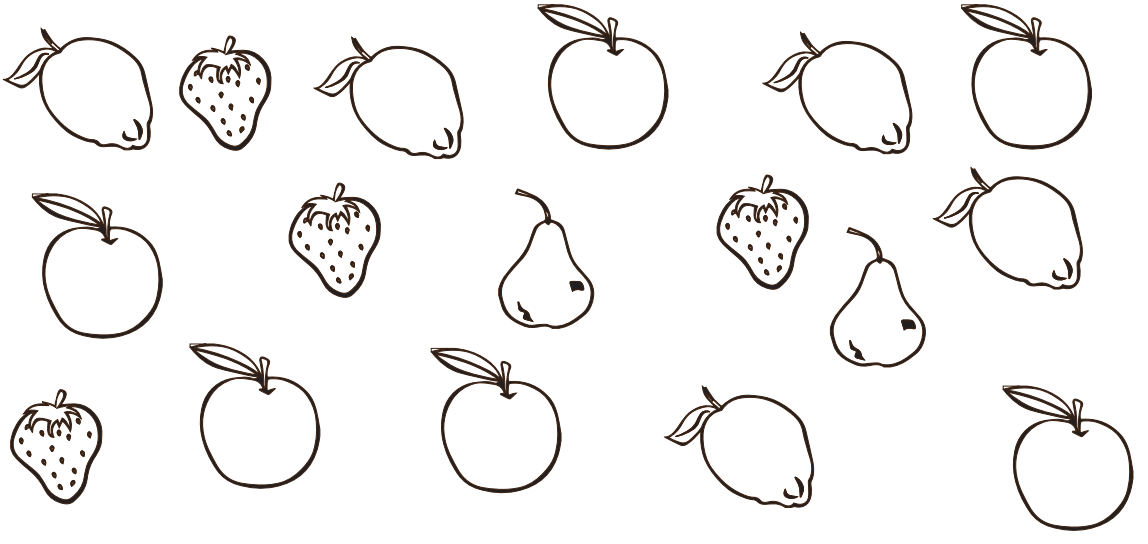

Count the fruits and complete the data table.

4	2	5	6
strawberries	pears	lemons	apples