Count and tally

Peter counted the coins in his piggy bank and made the following tally chart. Use the chart he made to complete the graph.

25¢	10¢	5¢	2¢	1¢
𝍸 I	𝍸	IIII	II	𝍸 II

7					
6					
5					
4					
3					
2					
1					
	25¢	10¢	5¢	2¢	1¢

Count and tally

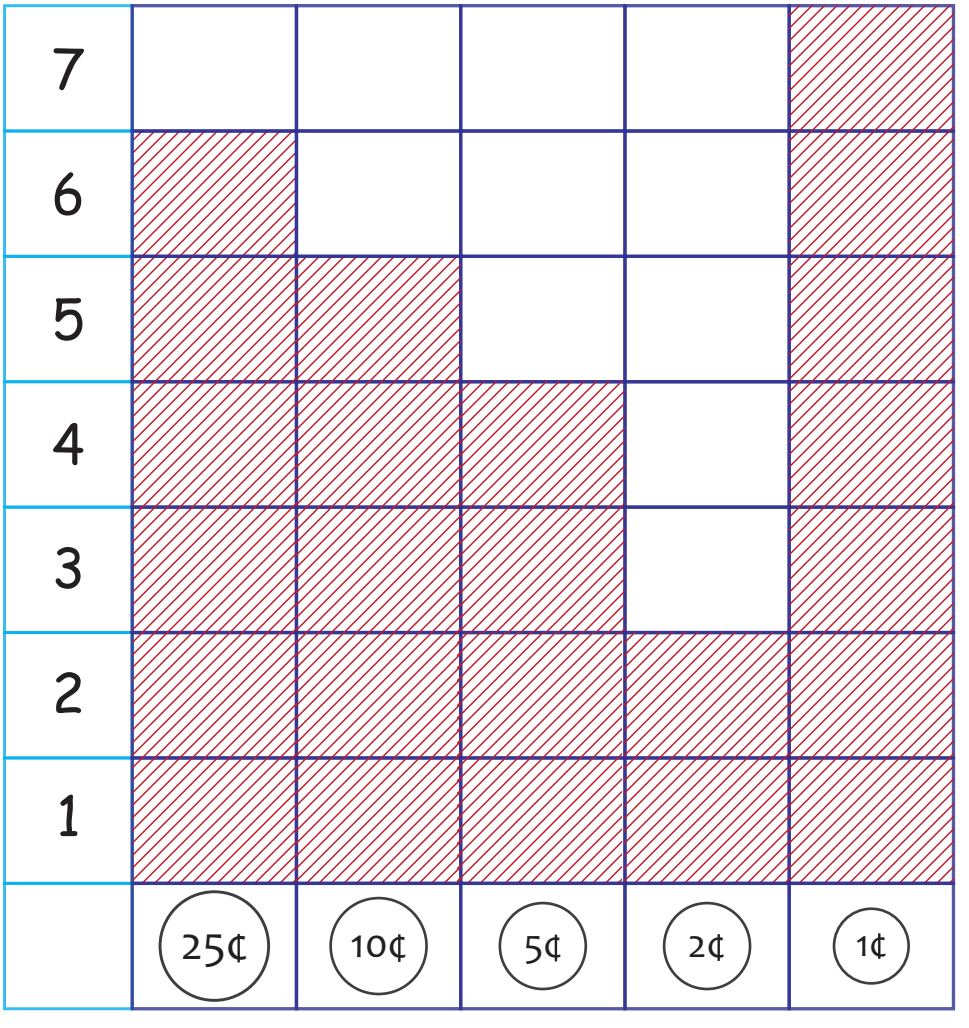

Peter counted the coins in his piggy bank and made the following tally chart. Use the chart he made to complete the graph.

25¢	10¢	5¢	2¢	1¢
𝍸 I	𝍸	IIII	II	𝍸 II