Count and make data table

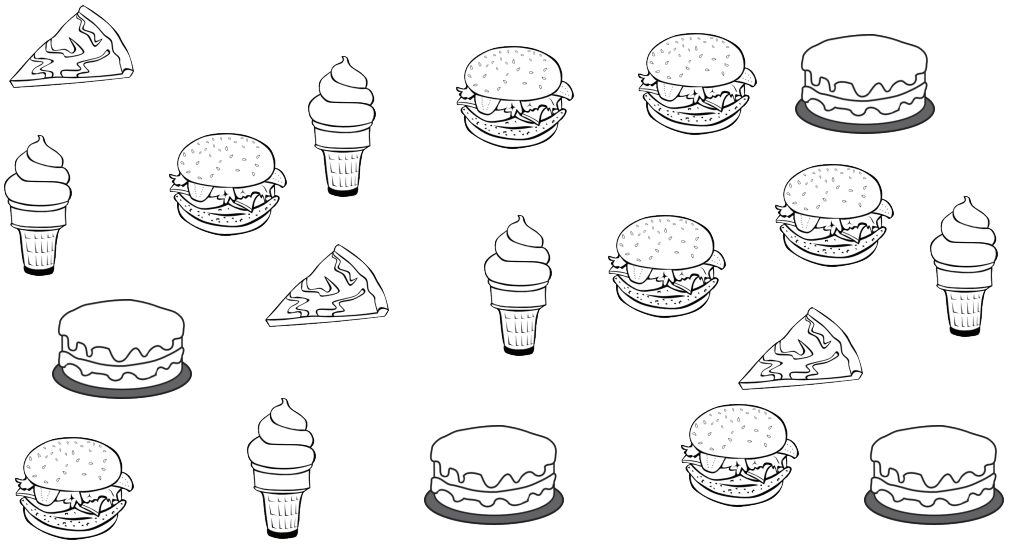

Count the snacks and complete the data table

cakes	pizza slices	hamburgers	ice creams

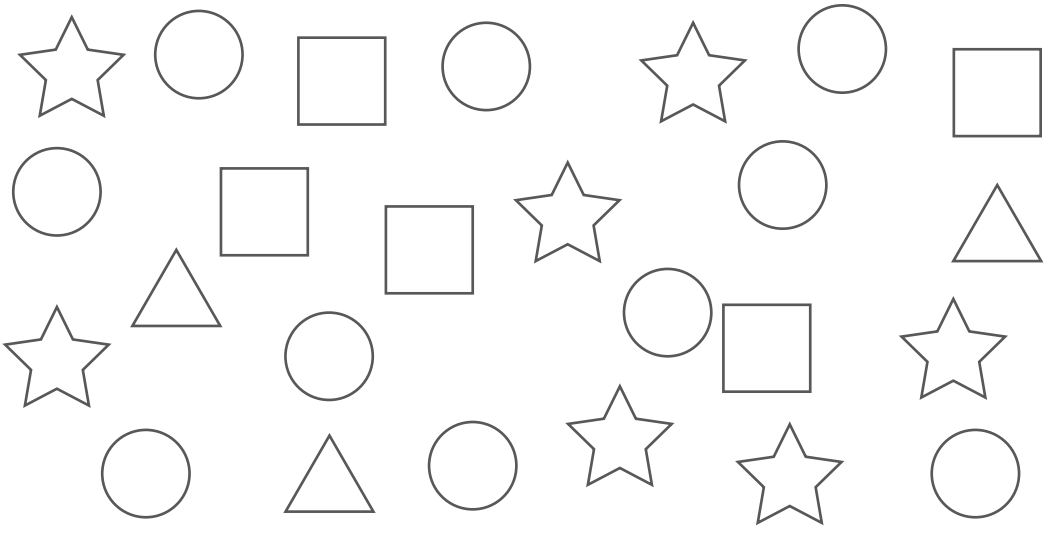

Count the shapes and complete the data table.

stars	circles	squares	triangles

Count and make data table

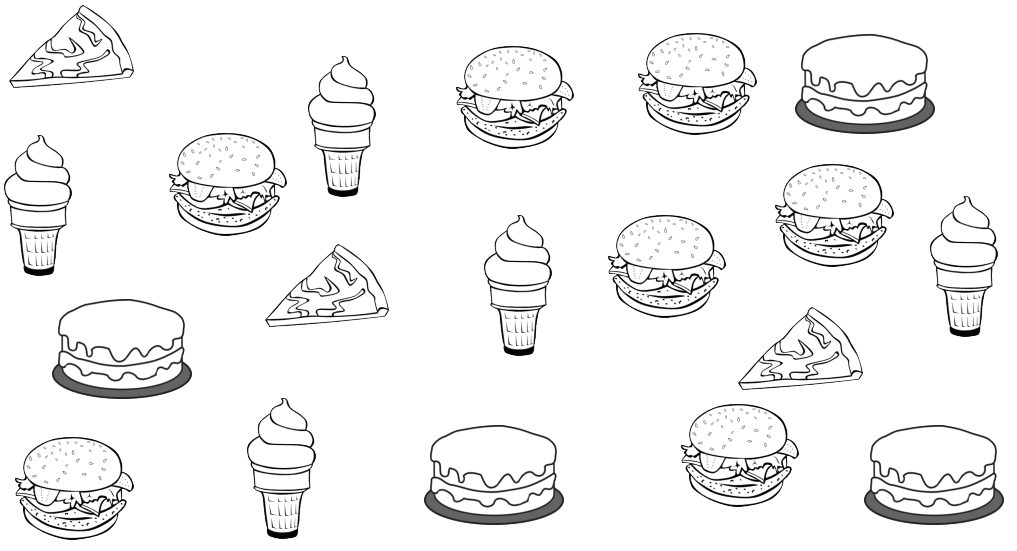

Count the snacks and complete the data table

4	3	7	5
cakes	pizza slices	hamburgers	ice creams

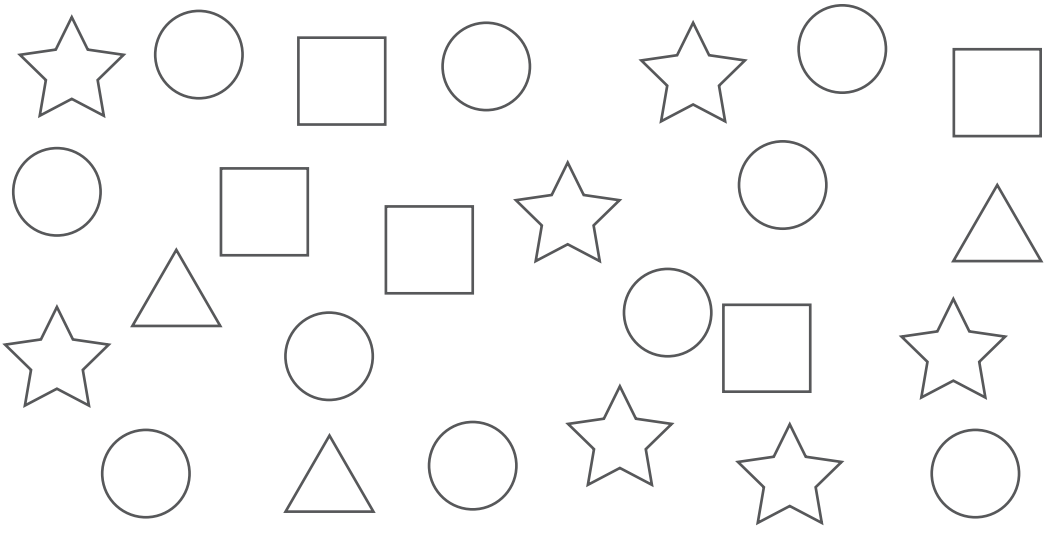

Count the shapes and complete the data table.

7	10	5	3
stars	circles	squares	triangles