Count and answer

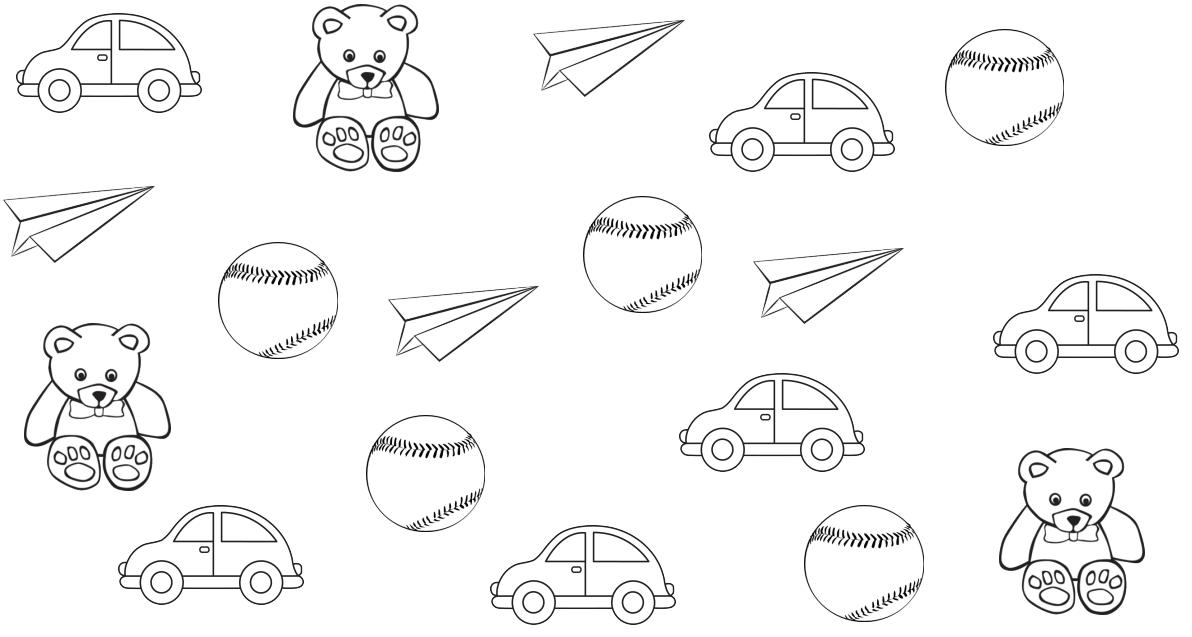

Count the toys in a toy shop, complete the table and answer the questions.

Count the toys and complete the data table.

planes	balls	Teddies	toy cars

Are there more balls or toy cars in the shop ?

_____

How many Teddies and planes are there altogether ?

_____

How many more balls than Teddies are in the shop ?

_____

Count and answer

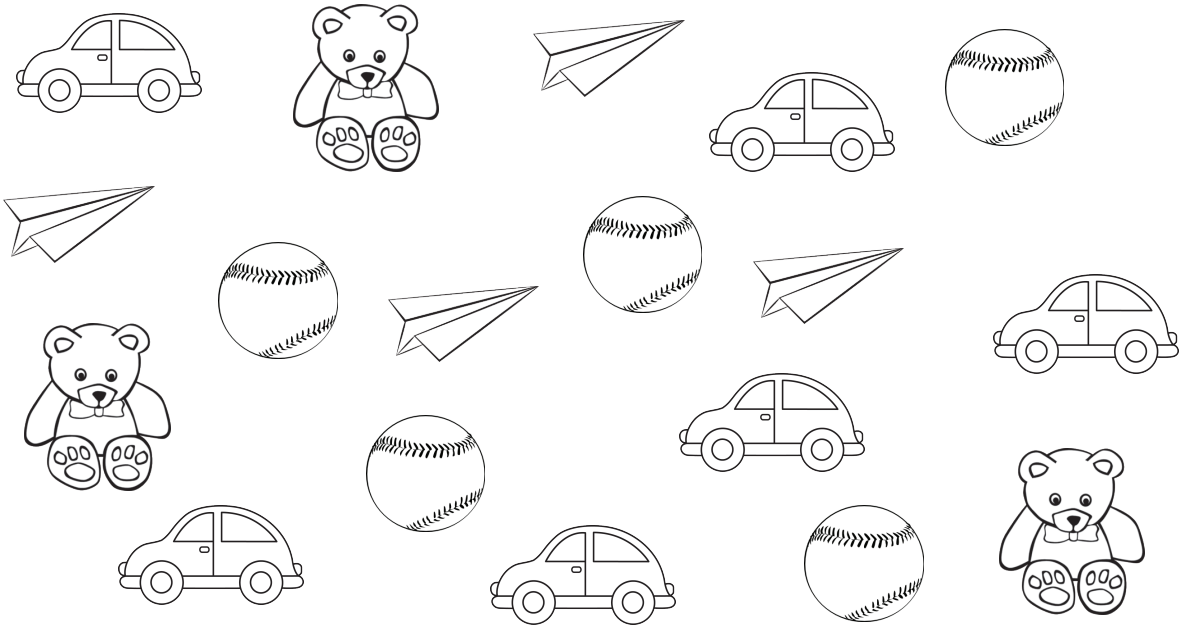

Count the toys in a toy shop, complete the table and answer the questions.

Count the toys and complete the data table.

4	5	3	6
planes	balls	Teddies	toy cars

Are there more balls or toy cars in the shop ?

There are more toy cars.

How many Teddies and planes are there altogether ?

7 Teddies and planes

How many more balls than Teddies are in the shop ?

2 more balls than Teddies