Count and answer

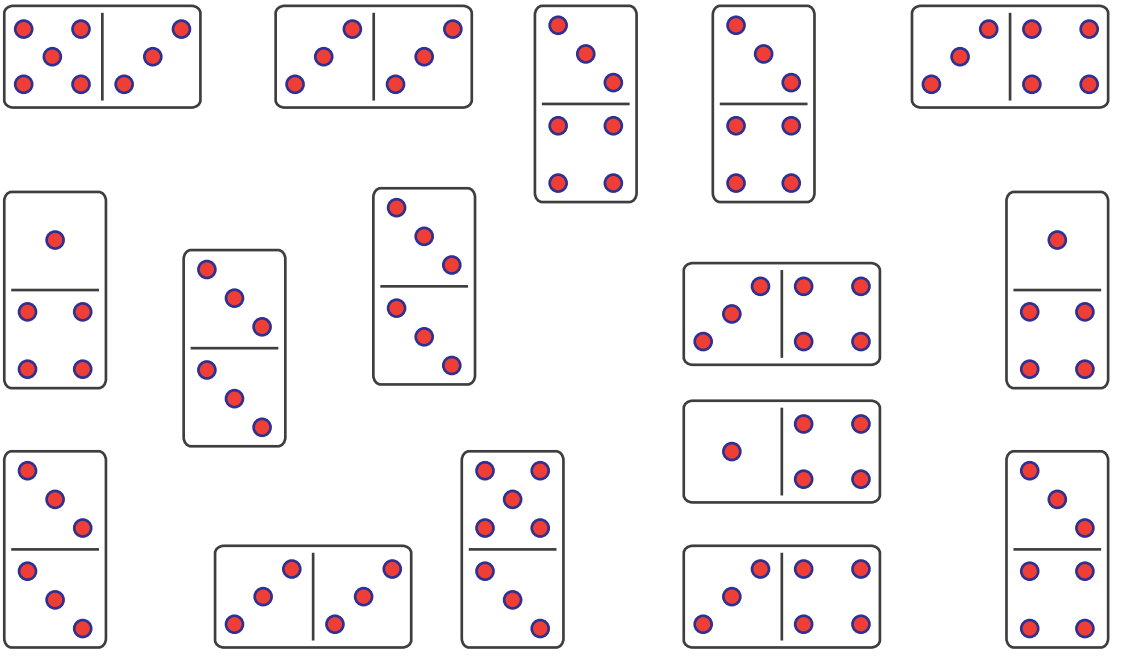

Count the dots on the dominoes, complete the table and answer the questions.

Count the dominoes and complete the data table.

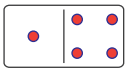 5 dots	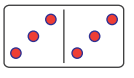 6 dots	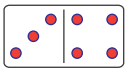 7 dots	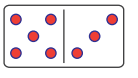 8 dots

Are there more dominoes with 7 or with 8 dots ?

_____

How many dominoes with 5 or 6 dots are there ?

_____

How many more dominoes with 7 than 5 dots are there ?

_____

Count and answer

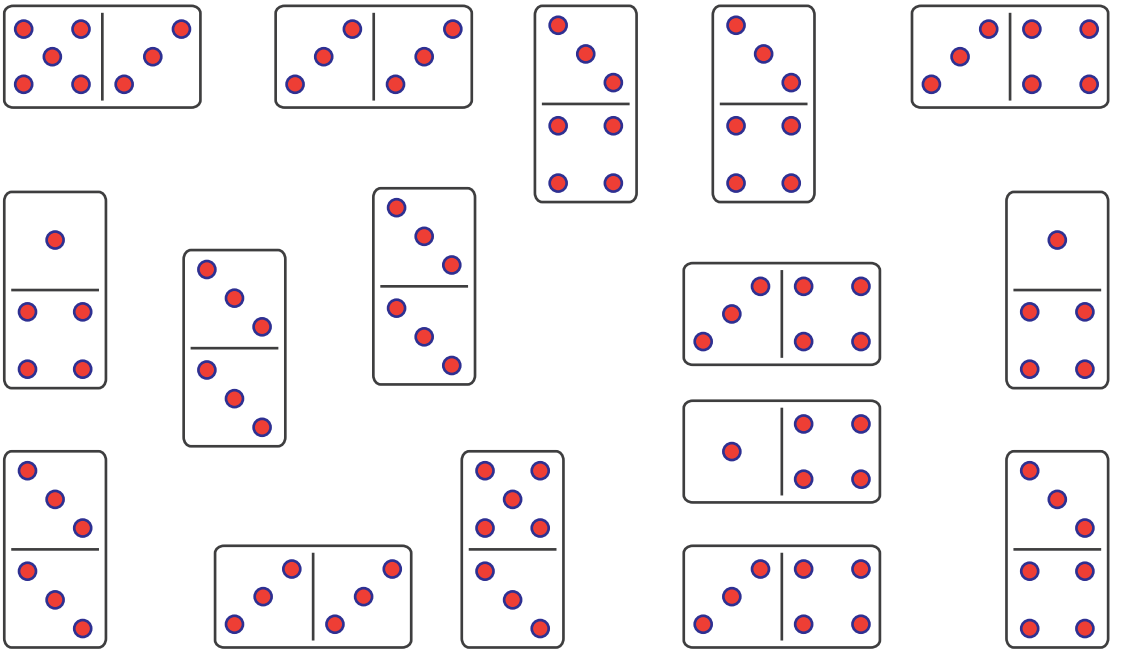

Count the dots on the dominoes, complete the table and answer the questions.

Count the dominoes and complete the data table.

3	5	6	2
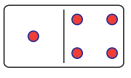 5 dots	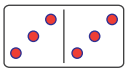 6 dots	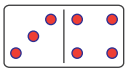 7 dots	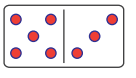 8 dots

Are there more dominoes with 7 or with 8 dots ?

more with 7 dots.

How many dominoes with 5 or 6 dots are there ?

8 dominoes

How many more dominoes with 7 than 5 dots are there ?

3 more dominoes with 7 dots