Time Patterns

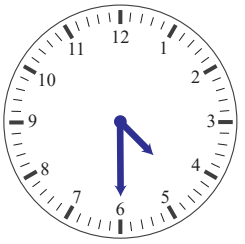

Write the time and draw the missing hands in each pattern.

:

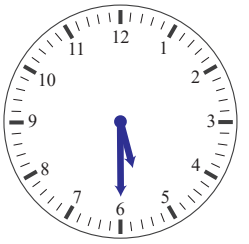

:

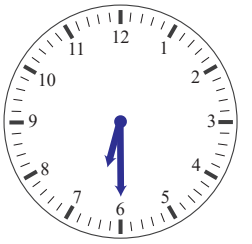

:

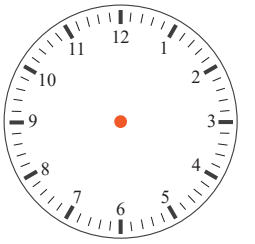

:

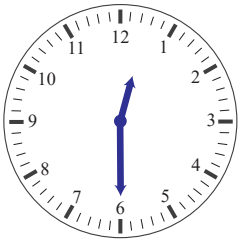

:

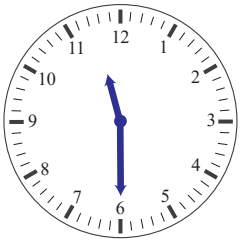

:

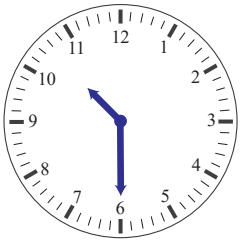

:

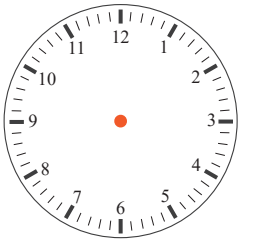

:

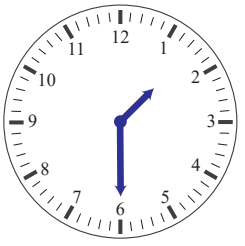

:

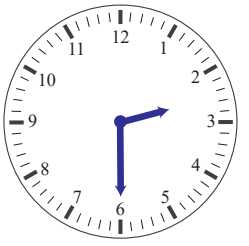

:

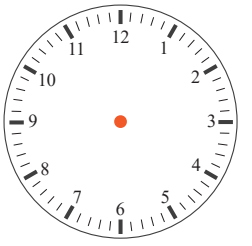

:

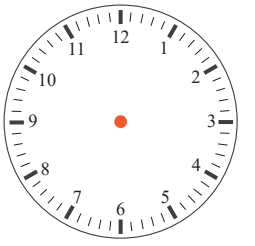

:

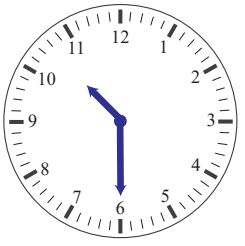

:

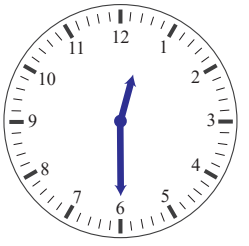

:

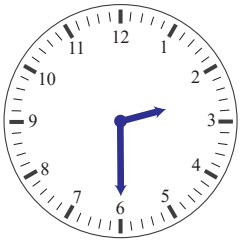

:

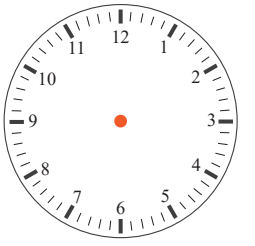

:

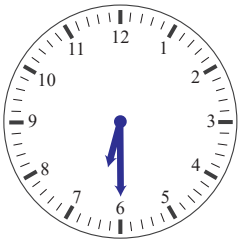

:

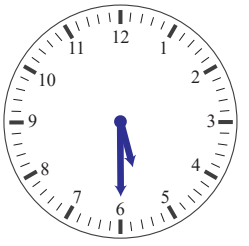

:

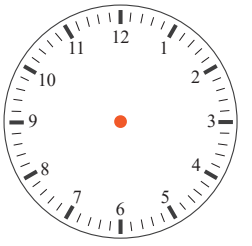

:

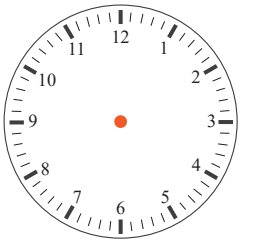

:

Time Patterns

Write the time and draw the missing hands in each pattern.

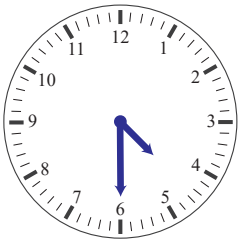
4 : 30

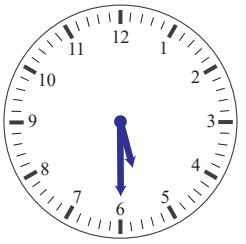
5 : 30

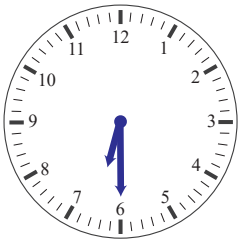
6 : 30

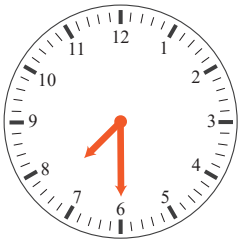
7 : 30

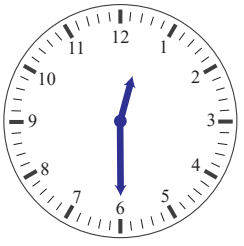
12 : 30

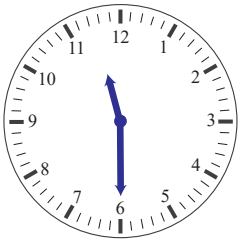
11 : 30

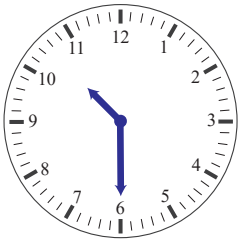
10 : 30

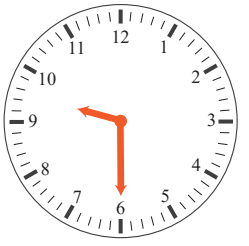
9 : 30

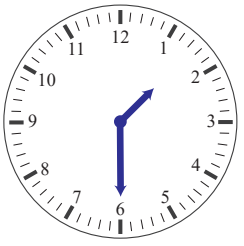
1 : 30

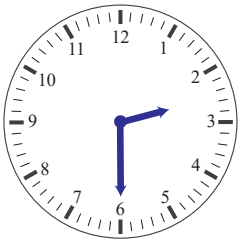
2 : 30

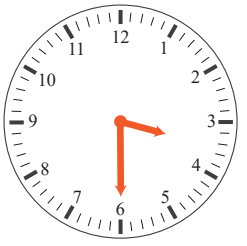
3 : 30

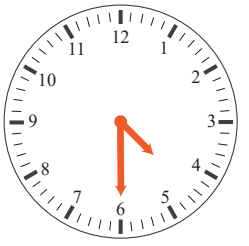
4 : 30

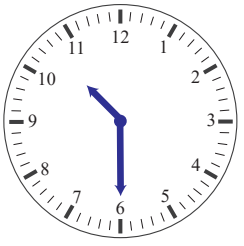
10 : 30

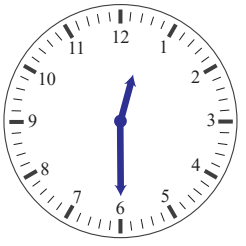
12 : 30

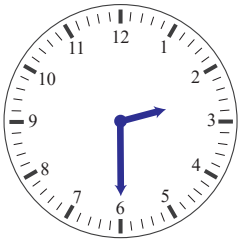
2 : 30

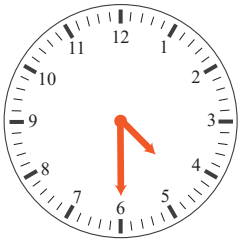
4 : 30

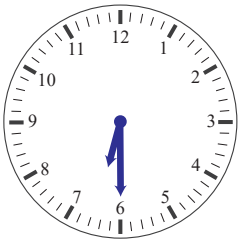
6 : 30

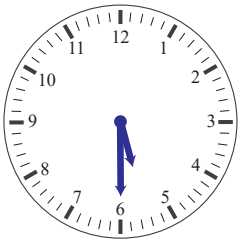
5 : 30

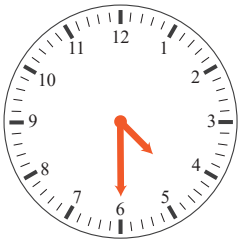
4 : 30

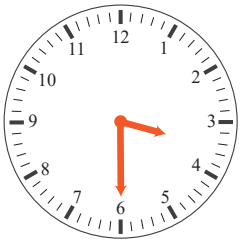
3 : 30