Comparing Dominoes

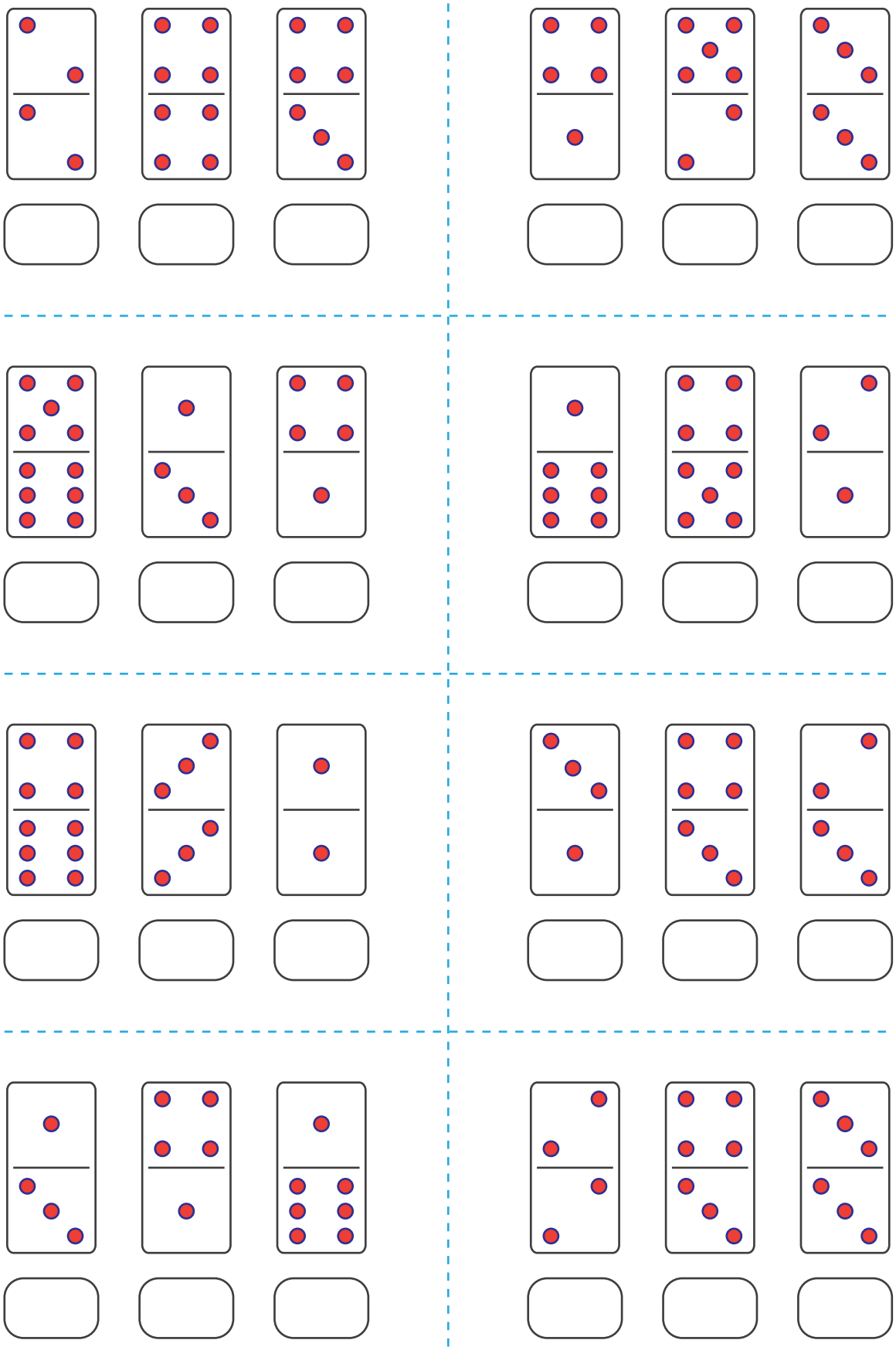

Compare the dots on the dominoes and order them from greatest number (1) to the smallest (3).

Comparing Dominoes

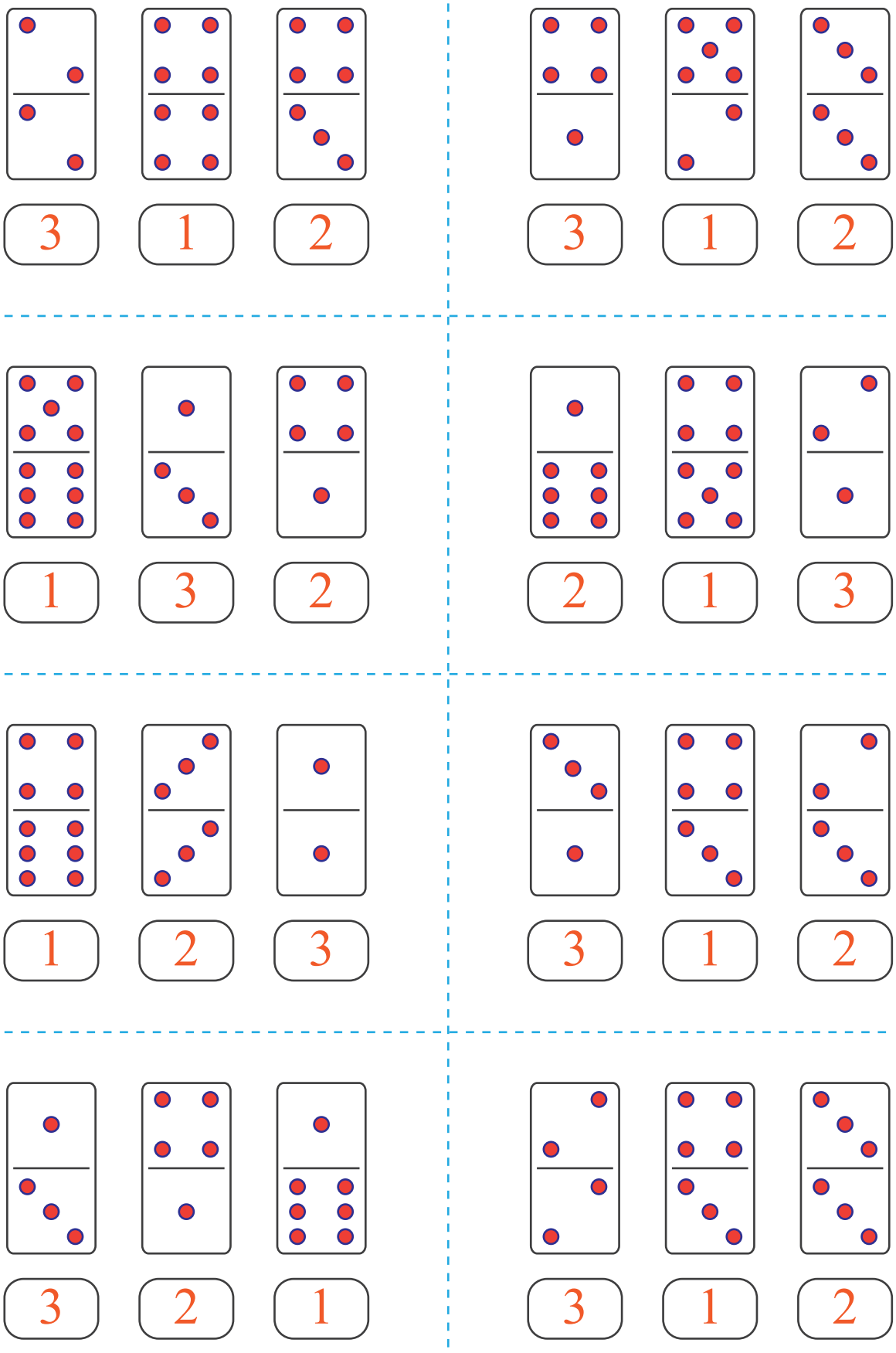

Compare the dots on the dominoes and order them from greatest number (1) to the smallest (3).