Fractions of Sets

Name: _____ Score: _____

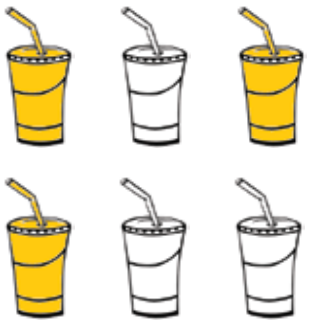

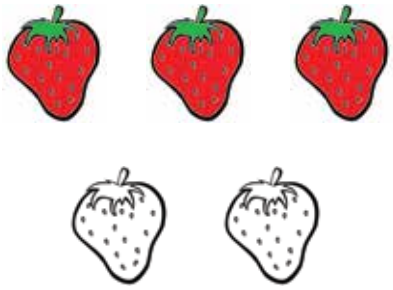

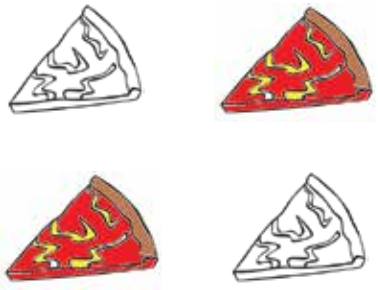

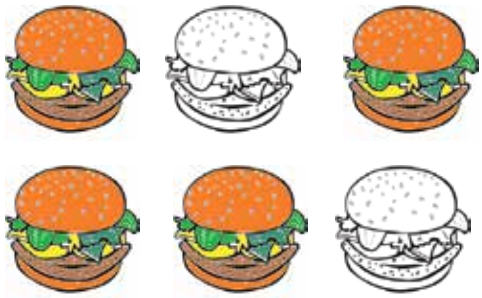

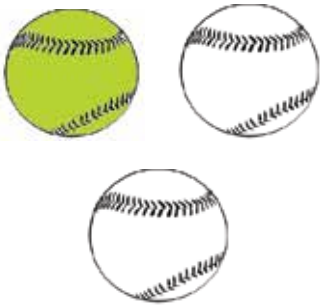

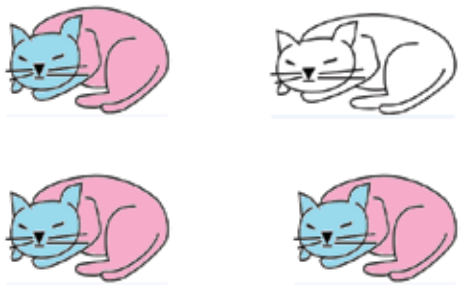

Which fraction of each set is colored?

copyright: www.mathinenglish.com

Answers

Which fraction of each set is colored?

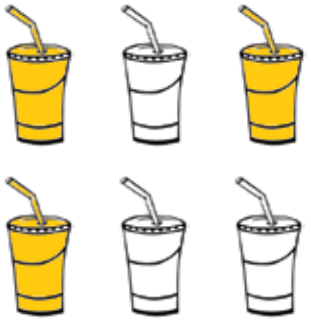

$\frac{3}{6}$ or $\frac{1}{2}$

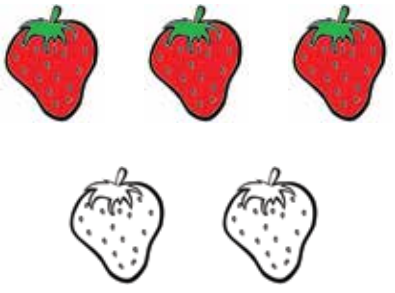

$\frac{3}{5}$

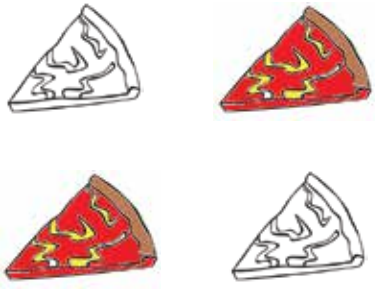

$\frac{2}{4}$ or $\frac{1}{2}$

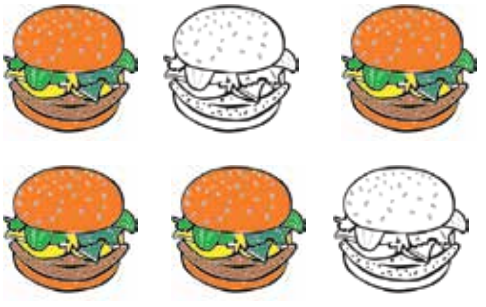

$\frac{4}{6}$ or $\frac{2}{3}$

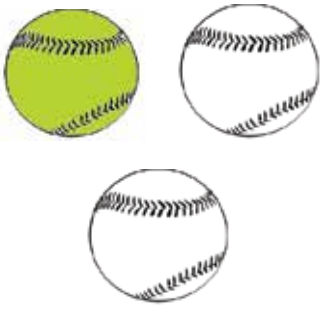

$\frac{1}{3}$

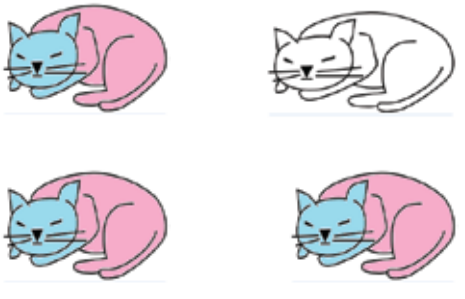

$\frac{3}{4}$

copyright: www.mathinenglish.com