True or False

Are the following time notation True (T) or False (F)

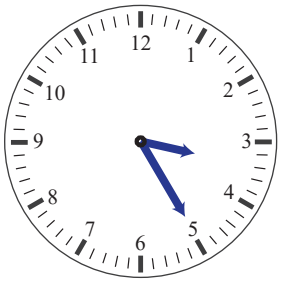

25 past 3

T

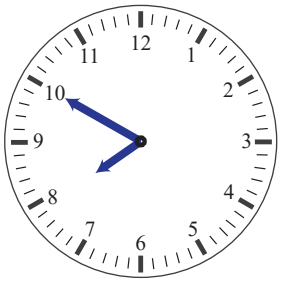

7 : 25

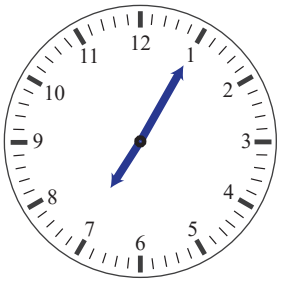

5 past 7

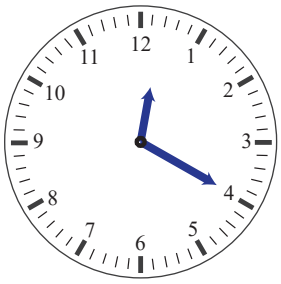

12 : 20

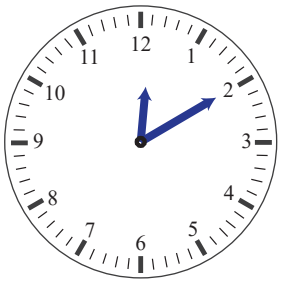

10 past 12

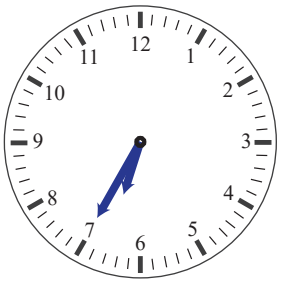

10 to 7

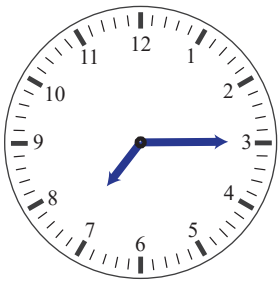

15 past 8

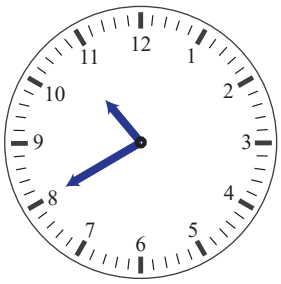

20 to 11

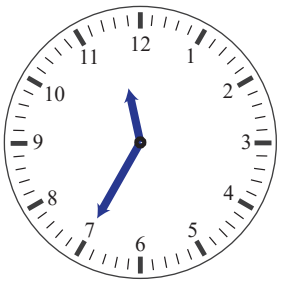

11 : 35

True or False

Are the following time notation True (T) or False (F)

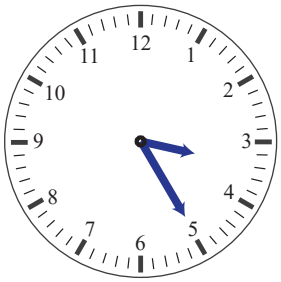

25 past 3

T

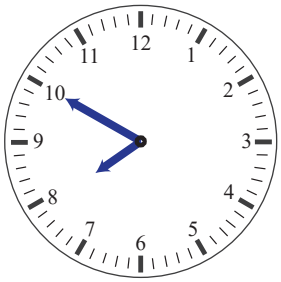

7 : 25

F

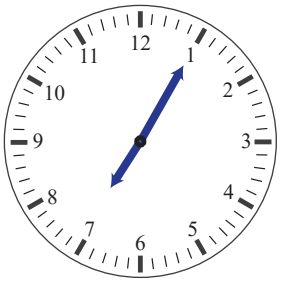

5 past 7

T

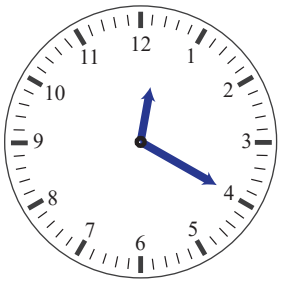

12 : 20

T

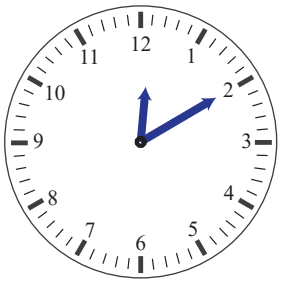

10 past 12

T

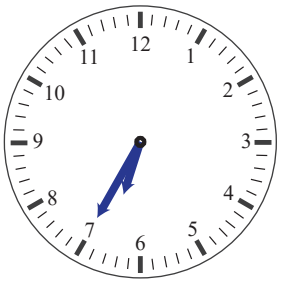

10 to 7

F

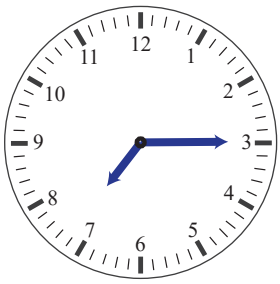

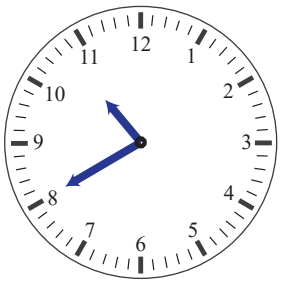

15 past 8

F

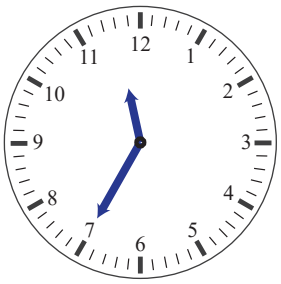

20 to 11

T

11 : 35

T