Telling time to the nearest 5 minutes

Write the time. Use the words ‘to’ and ‘past’

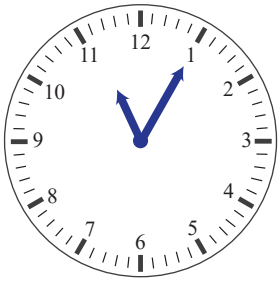

5 past 11

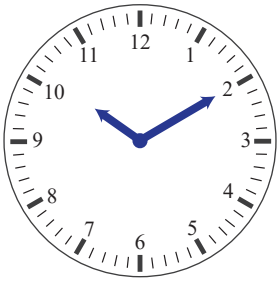

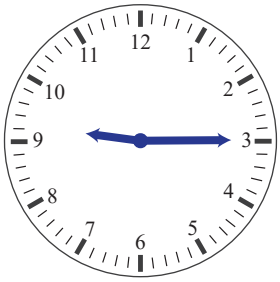

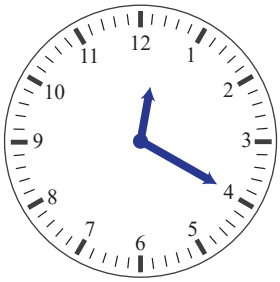

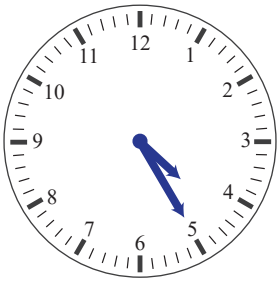

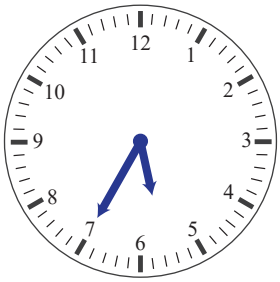

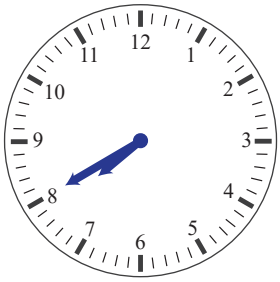

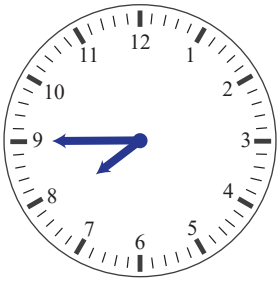

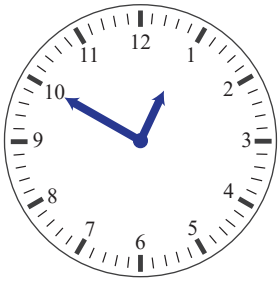

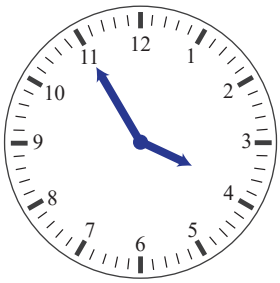

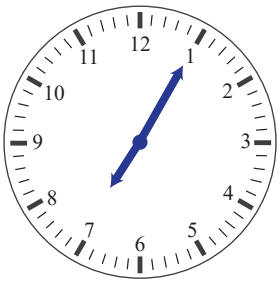

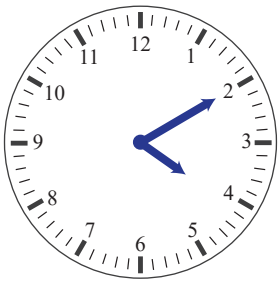

Telling time to the nearest 5 minutes

Write the time. Use the words ‘to’ and ‘past’

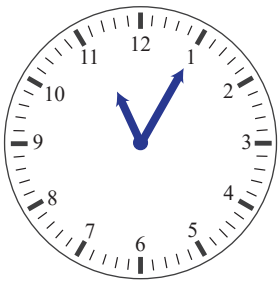

5 past 11

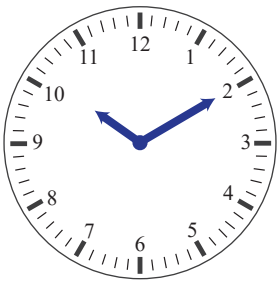

10 past 10

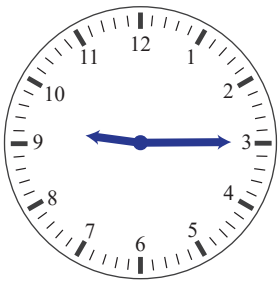

15 past 9

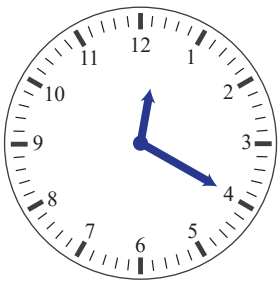

20 past 12

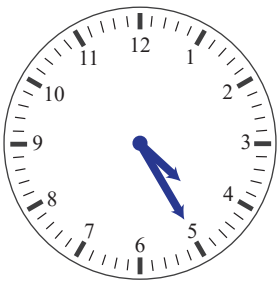

25 past 4

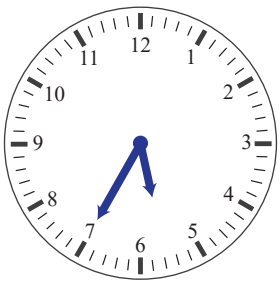

25 to 6

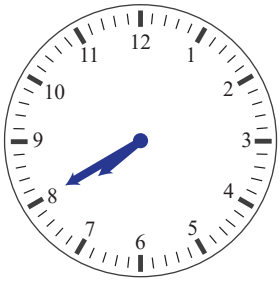

20 to 8

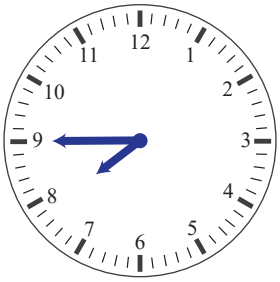

15 to 8

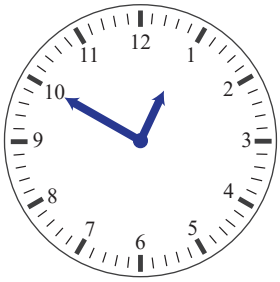

10 to 1

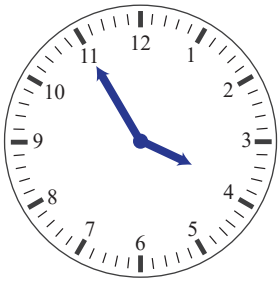

5 to 4

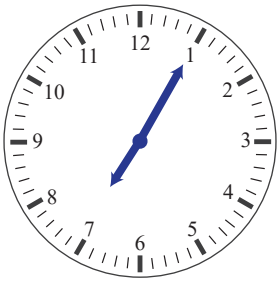

5 past 7

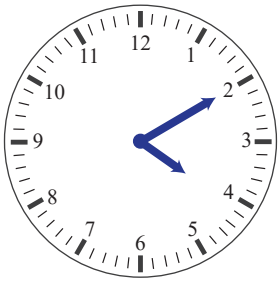

10 past 4