Telling time to the nearest 5 minutes

Write the time. Use the words ‘to’ and ‘past’

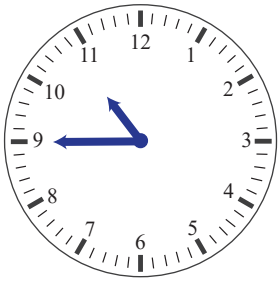

15 to 11

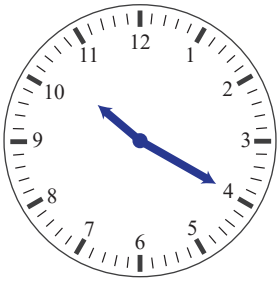

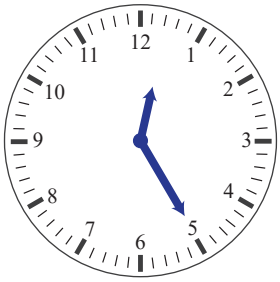

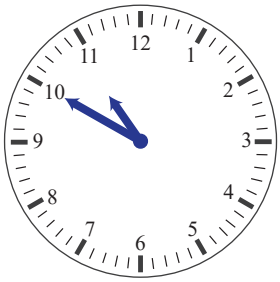

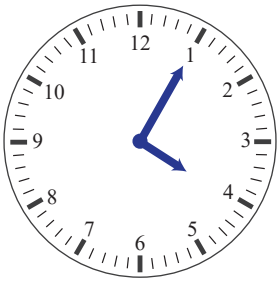

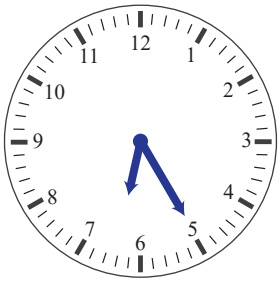

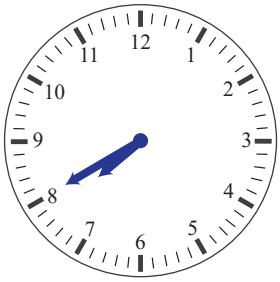

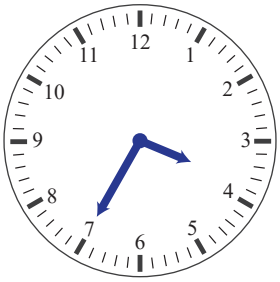

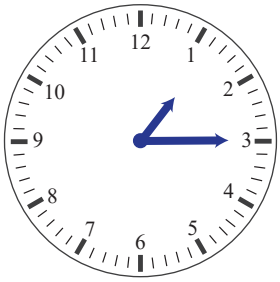

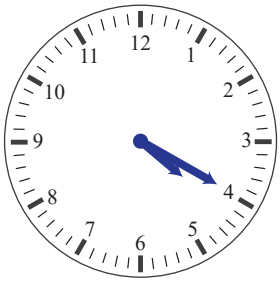

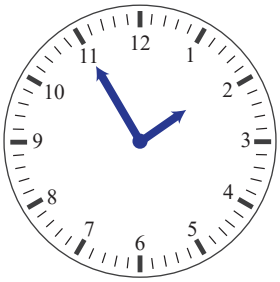

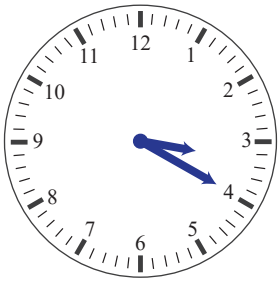

Telling time to the nearest 5 minutes

Write the time. Use the words ‘to’ and ‘past’

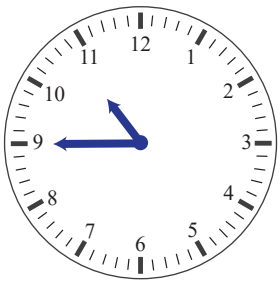

15 to 11

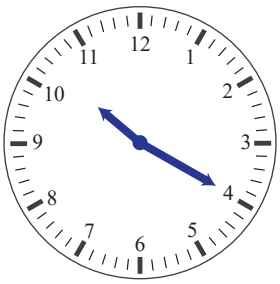

20 past 10

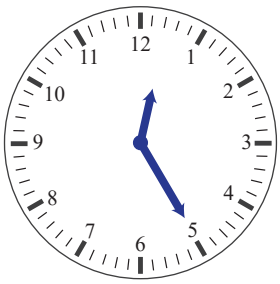

25 past 12

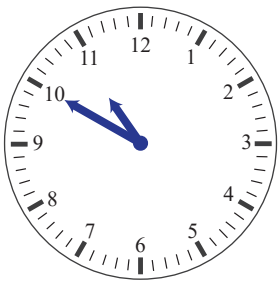

10 to 11

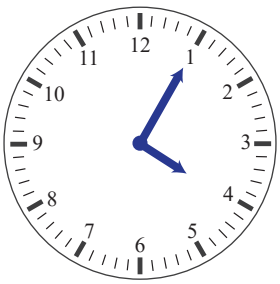

5 past 4

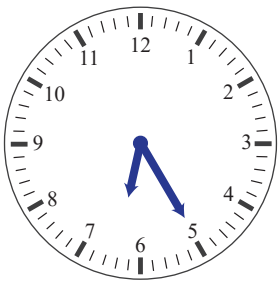

25 past 6

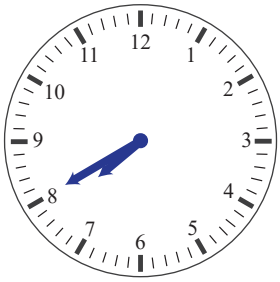

20 to 8

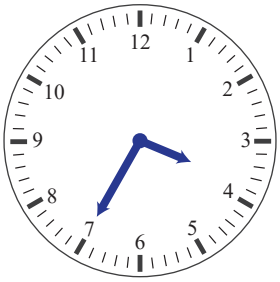

25 to 4

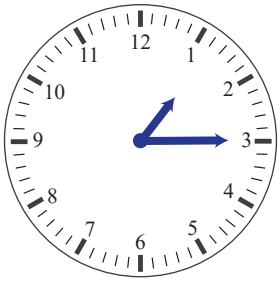

15 past 1

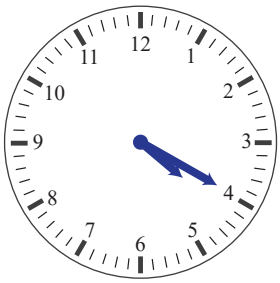

20 past 4

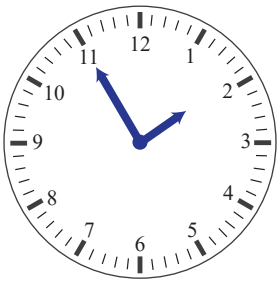

5 to 2

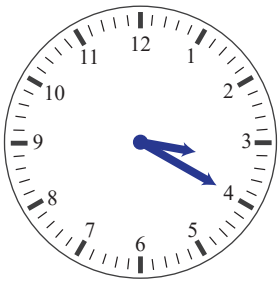

20 past 3