True or False

Are the following time notations True (T) or False (F)

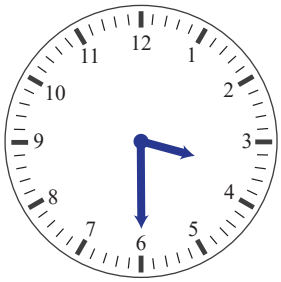

half past 3

T

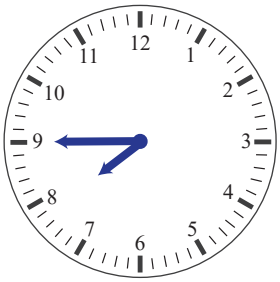

7 : 30

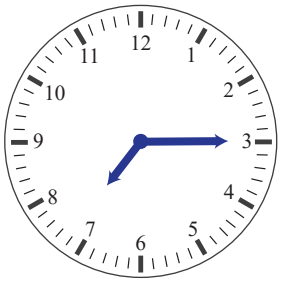

quarter past 7

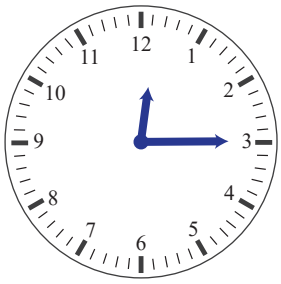

12 : 15

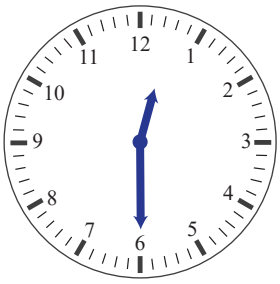

half past 12

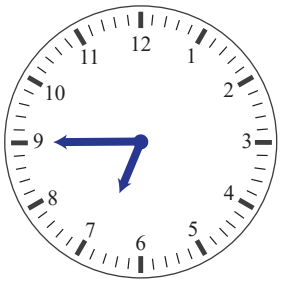

quarter to 8

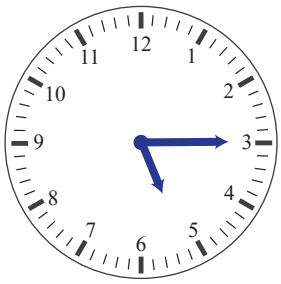

quarter past 4

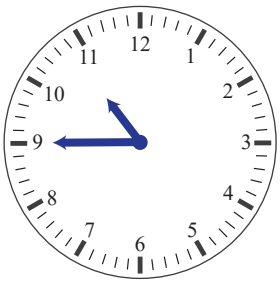

quarter to 11

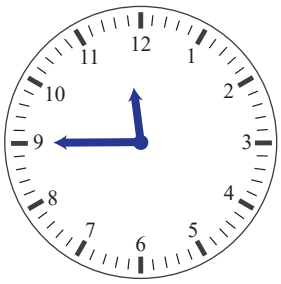

11 : 45

True or False

Are the following time notations True (T) or False (F)

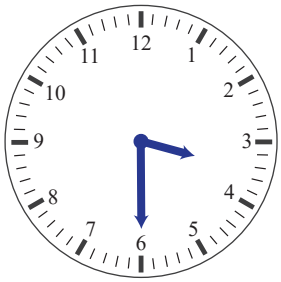

half past 3

T

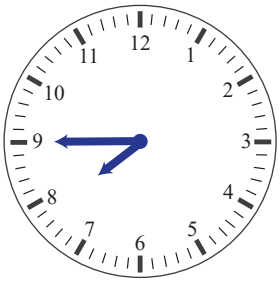

7 : 30

F

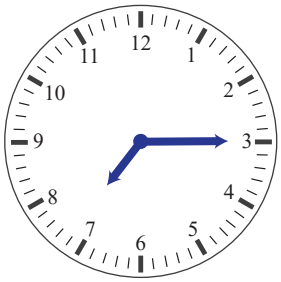

quarter past 7

T

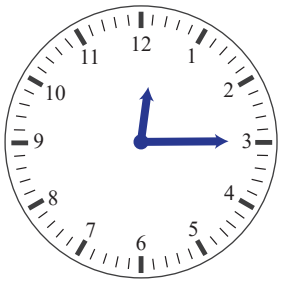

12 : 15

T

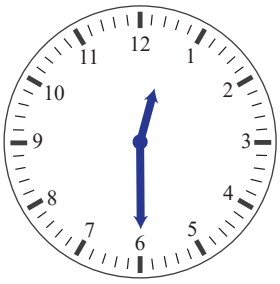

half past 12

T

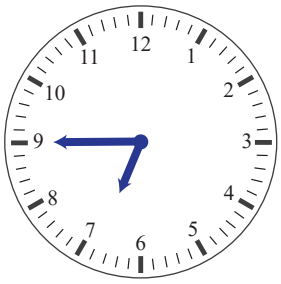

quarter to 8

F

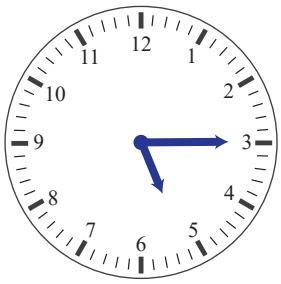

quarter past 4

F

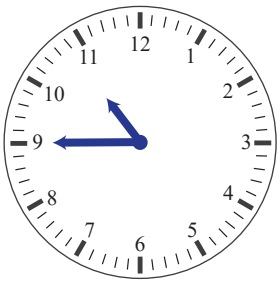

quarter to 11

T

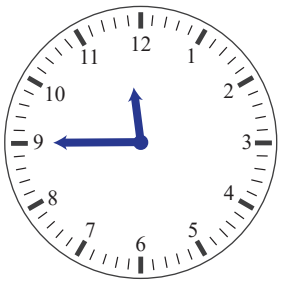

11 : 45

T