# Adding 15 minutes to the clocks

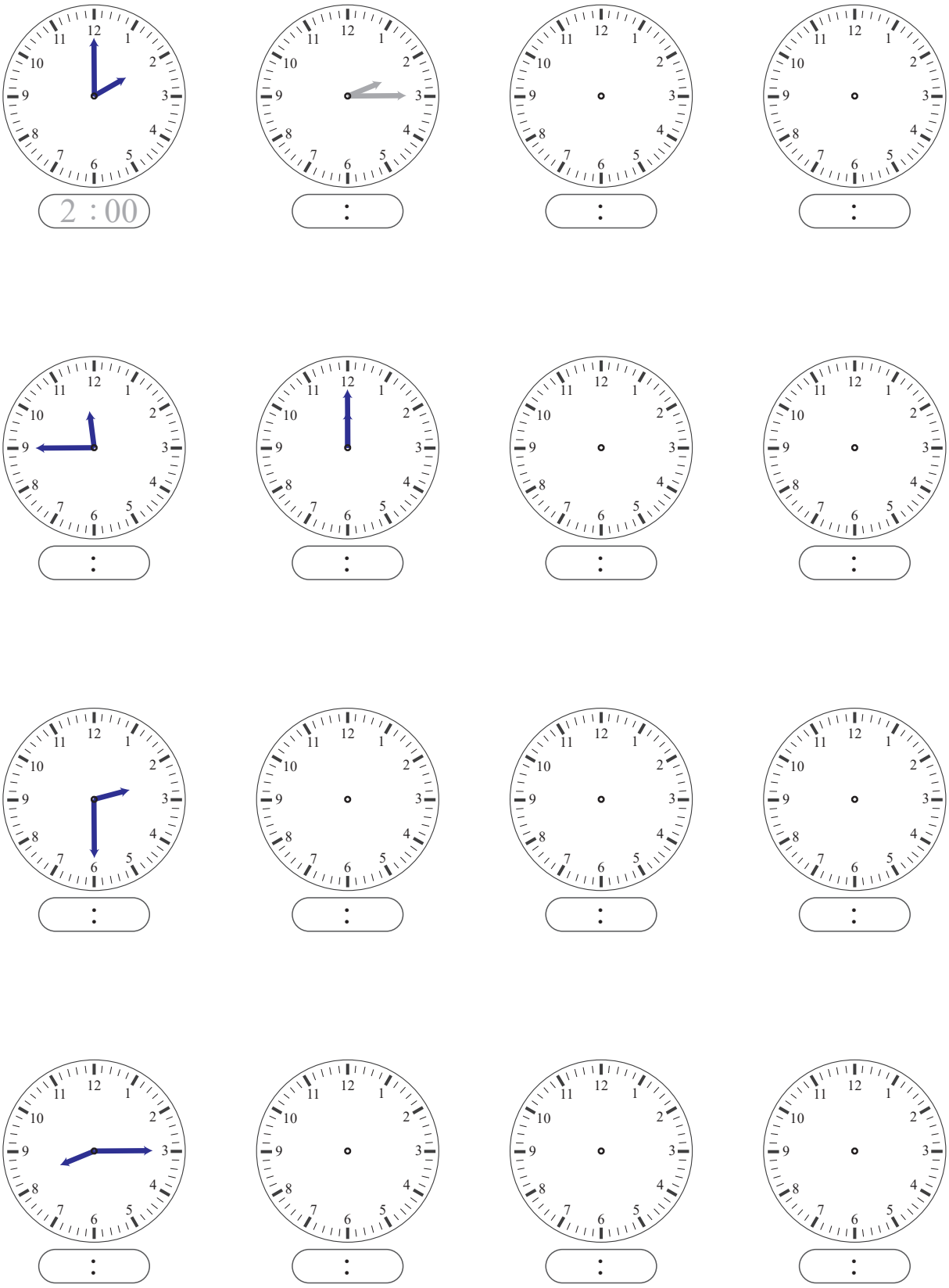

Add 15 minutes to the next clock in each row. Fill in the time and draw the missing hands

# Adding 15 minutes to the clocks

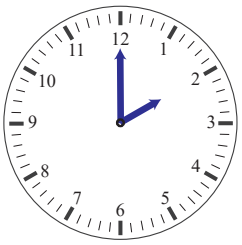

Add 15 minutes to the next clock in each row. Fill in the time and draw the missing hands

2 : 00

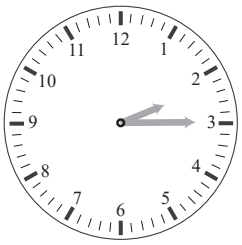
2 : 15

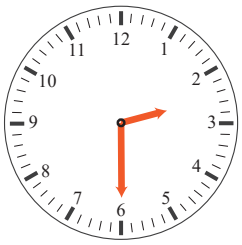
2 : 30

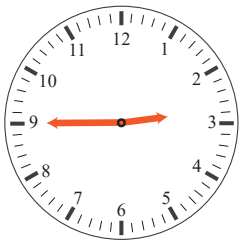
2 : 45

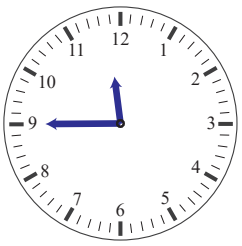
11 : 45

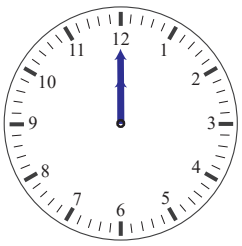
12 : 00

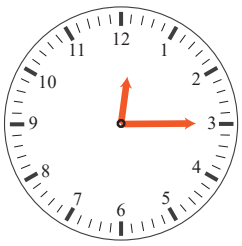
12 : 15

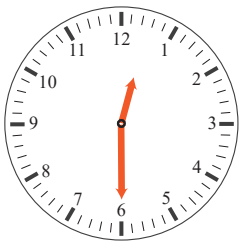
12 : 30

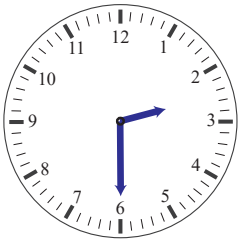
2 : 30

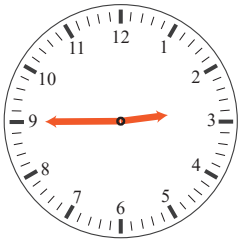
2 : 45

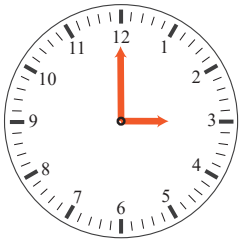
3 : 00

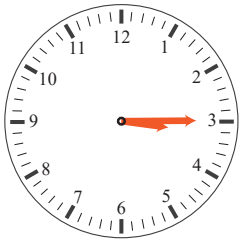
3 : 15

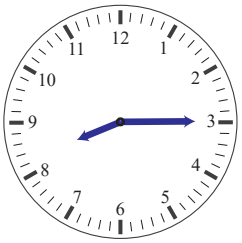
8 : 15

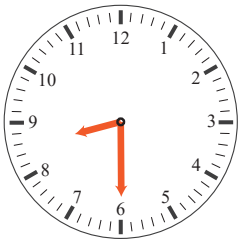
8 : 30

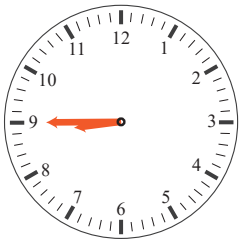
8 : 45

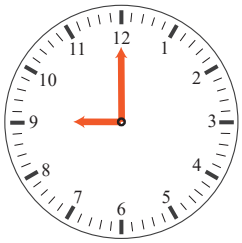
9 : 00