Telling time to the nearest 15 minutes

Write the time. Use 'half past' , '15 to' and '15 past'

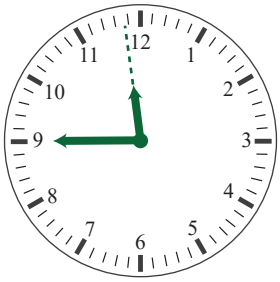

15 to 12

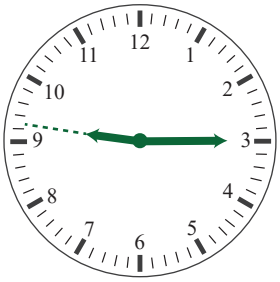

15 past 9

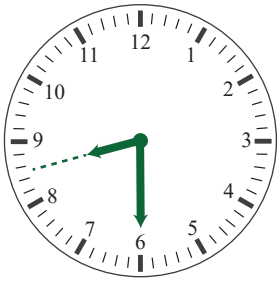

half past 8

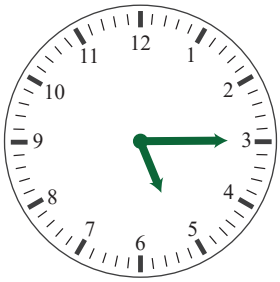

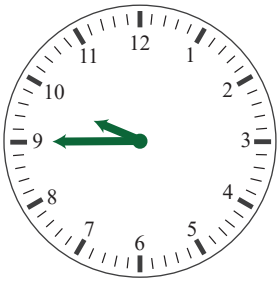

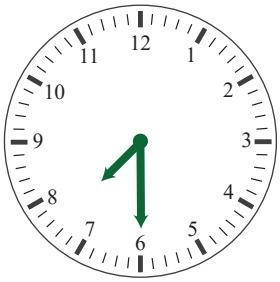

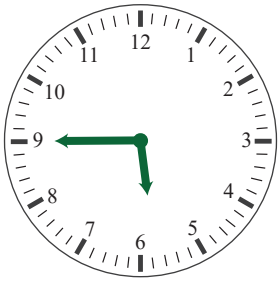

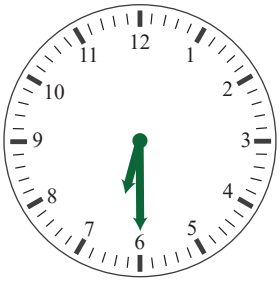

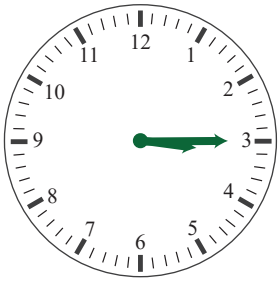

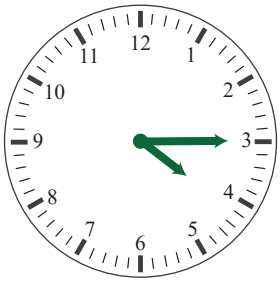

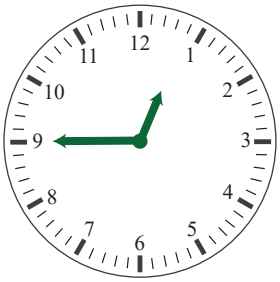

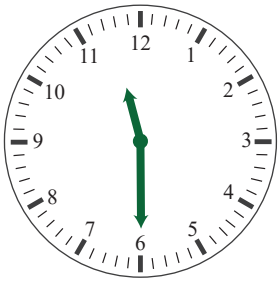

Telling time to the nearest 15 minutes

Write the time. Use 'half past' , '15 to' and '15 past'

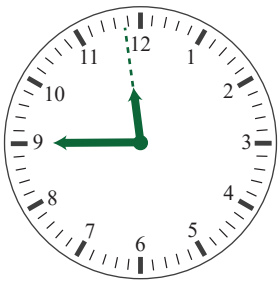

15 to 12

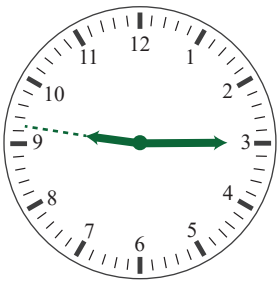

15 past 9

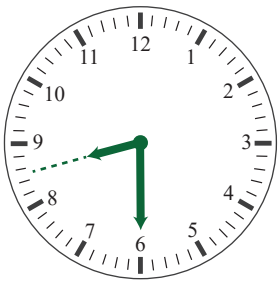

half past 8

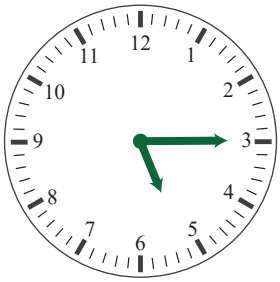

15 past 5

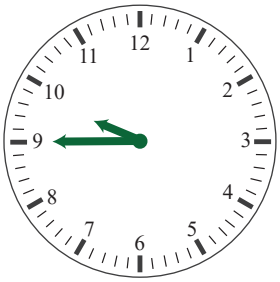

15 to 10

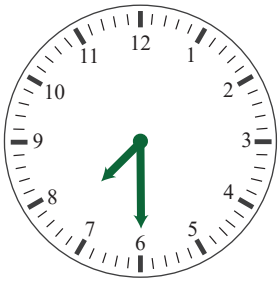

half past 7

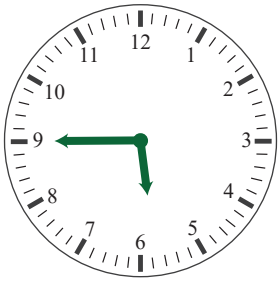

15 to 6

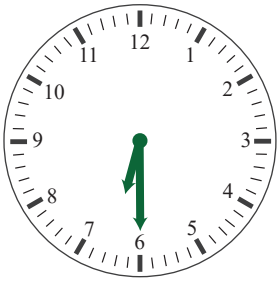

half past 6

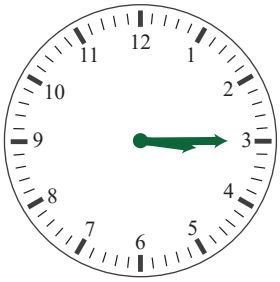

15 past 3

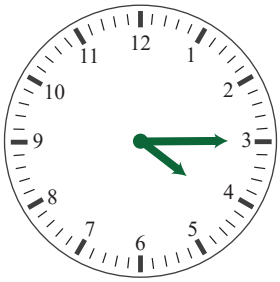

15 past 4

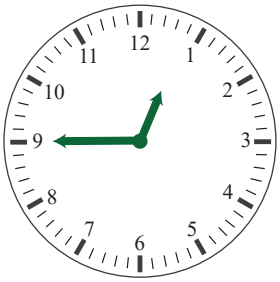

15 to 1

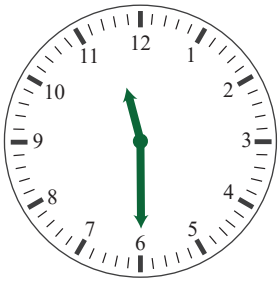

half past 11