Fraction words

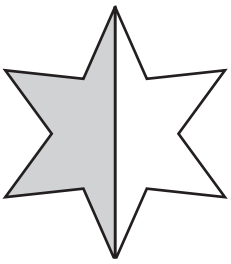

What fraction of each star is shaded. Check the correct fraction word.

- [x] one half
- [ ] one third

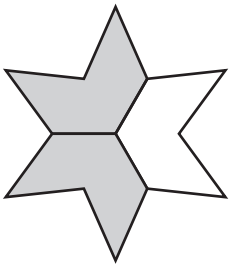

- [ ] two fourths
- [ ] two thirds

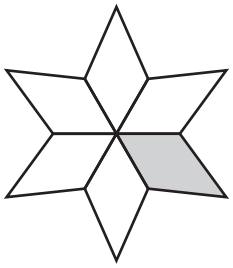

- [ ] one fifth
- [ ] one sixth

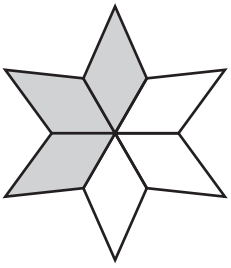

- [ ] three sixths
- [ ] one third

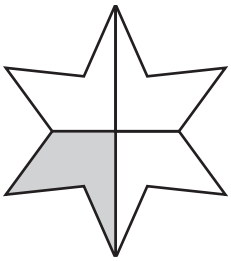

- [ ] one half
- [ ] one fourth

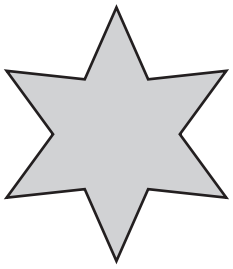

- [ ] one half
- [ ] one whole

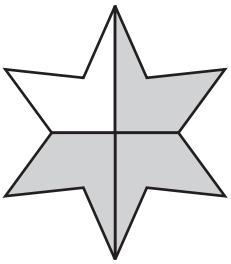

- [ ] two thirds
- [ ] three fourths

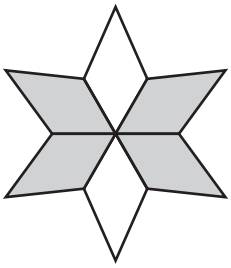

- [ ] four sixths
- [ ] three fourths

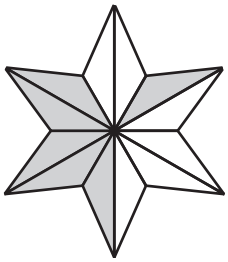

- [ ] six twelfths
- [ ] six tenths

Fraction words

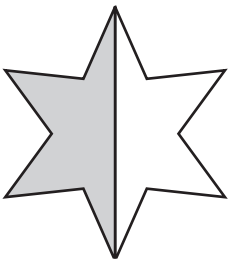

What fraction of each star is shaded. Check the correct fraction word.

- [x] one half
- [ ] one third

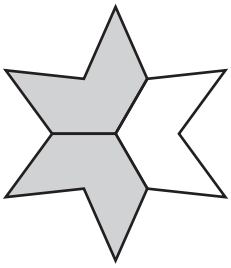

- [ ] two fourths
- [x] two thirds

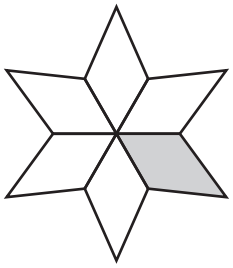

- [ ] one fifth
- [x] one sixth

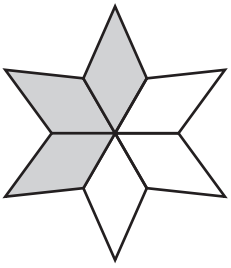

- [x] three sixths
- [ ] one third

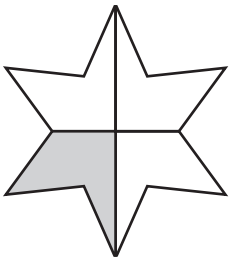

- [ ] one half
- [x] one fourth

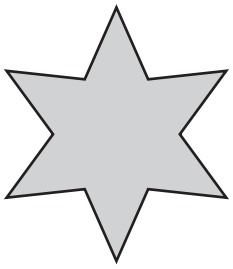

- [ ] one half
- [x] one whole

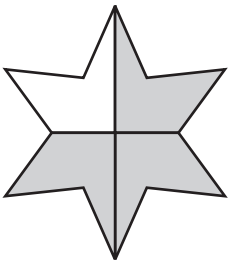

- [ ] two thirds
- [x] three fourths

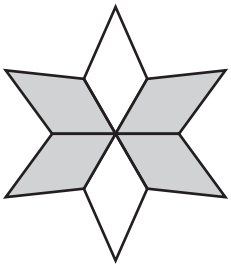

- [x] four sixths
- [ ] three fourths

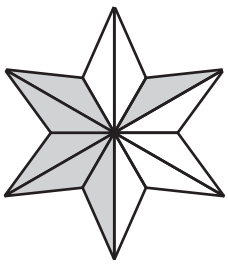

- [x] six twelfths
- [ ] six tenths