Measuring lines

14 Use your ruler and measure the lines to the nearest cm.

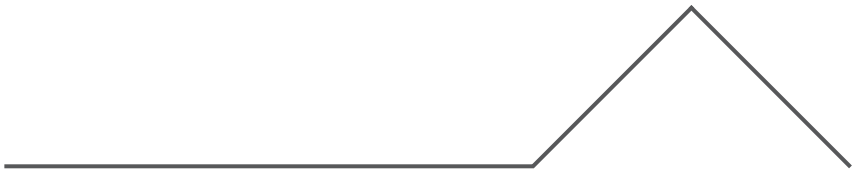

13 cm

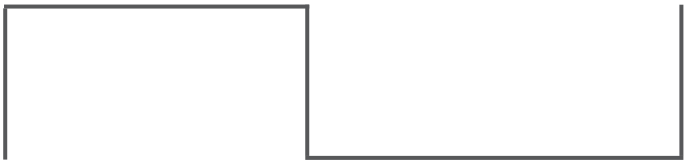

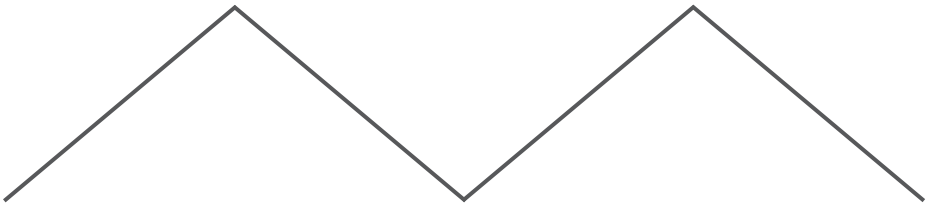

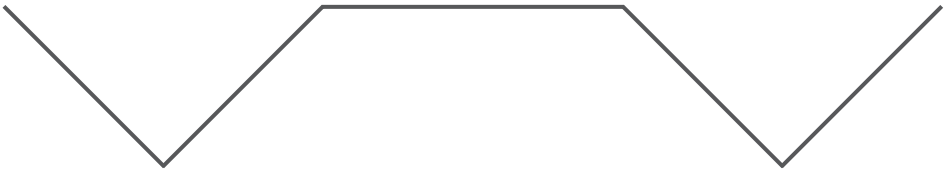

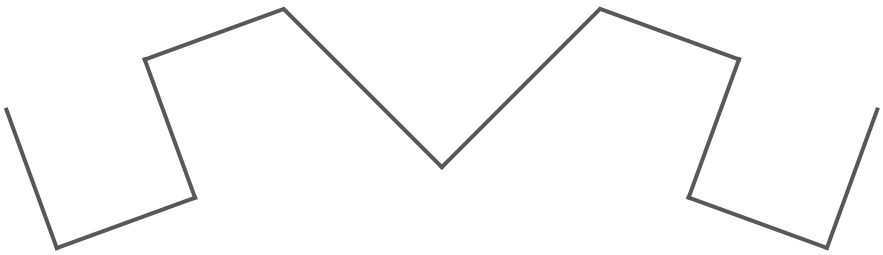

Measuring lines

14 Use your ruler and measure the lines to the nearest cm.

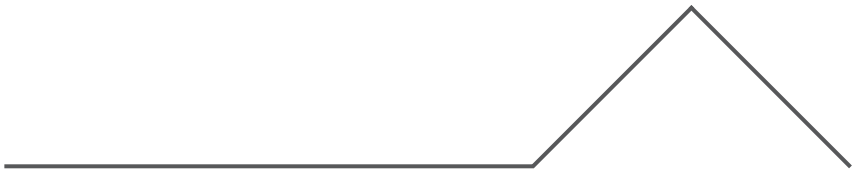

13 cm

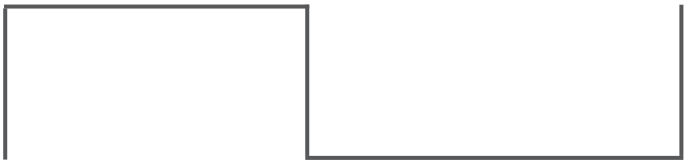

15 cm

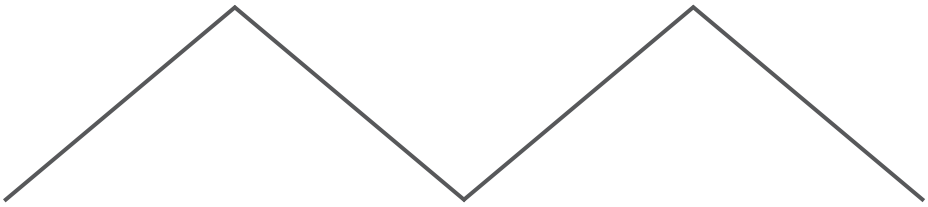

16 cm

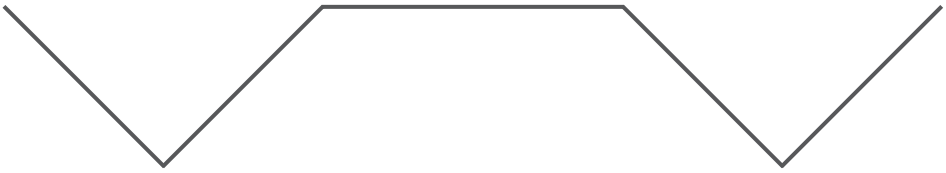

16 cm

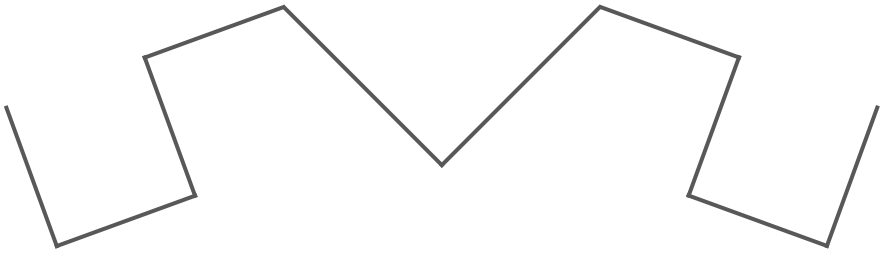

22 cm