



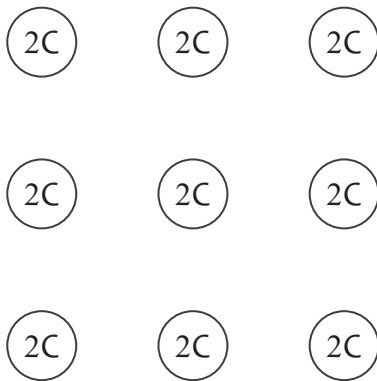
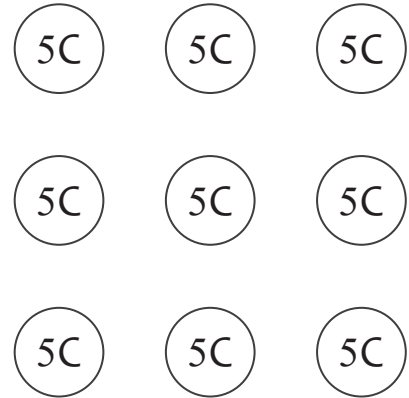


How much money ?

How much money is shown in each set ? Use decimals.




€ 0.90

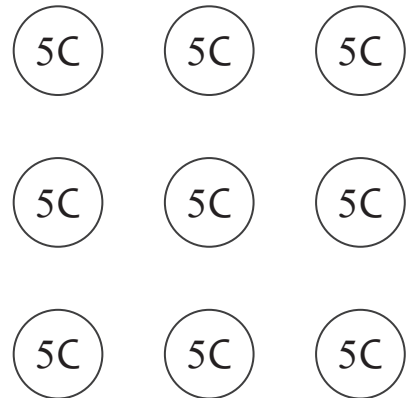


How much money ?

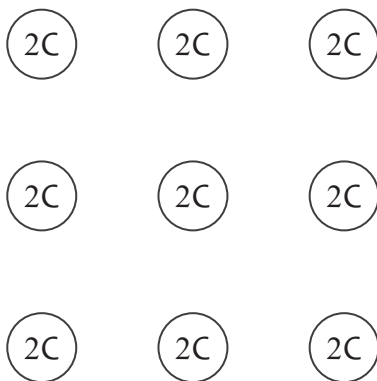
How much money is shown in each set ? Use decimals.




€ 0.90




€ 0.45




€ 0.18



€ 1



€ 1.05



€ 0.09