# Square or rectangle

Are the following shapes squares or rectangles? Use your ruler to check, if you are not sure.

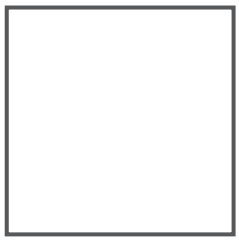

square

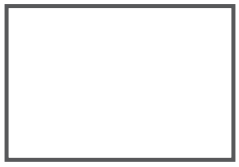

rectangle

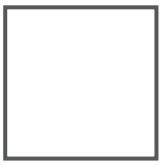

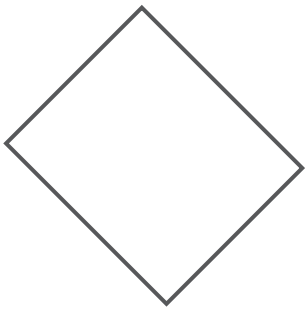

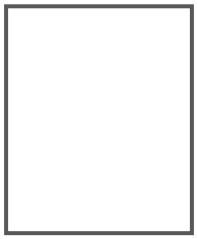

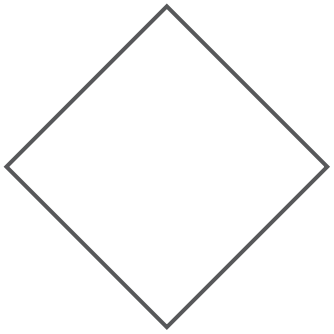

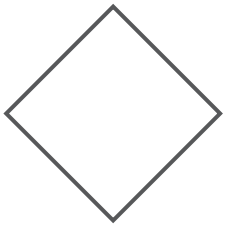

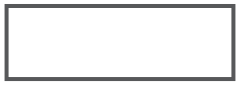

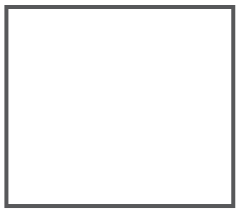

# Square or rectangle

Are the following shapes squares or rectangles? Use your ruler to check, if you are not sure.

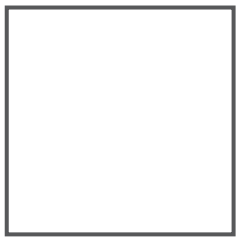

square

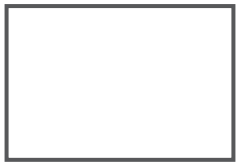

rectangle

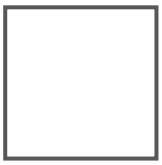

square

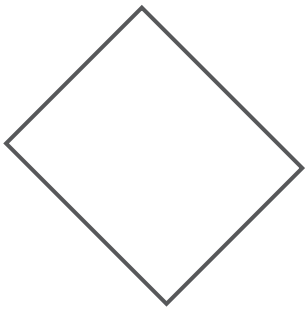

rectangle

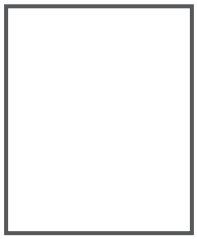

rectangle

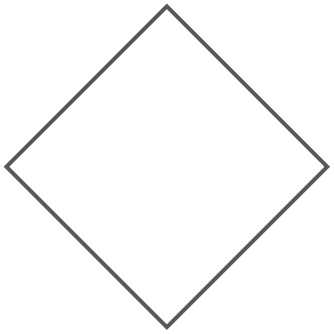

square

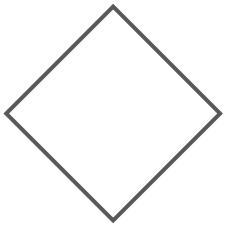

square

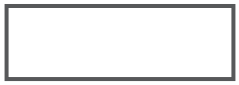

rectangle

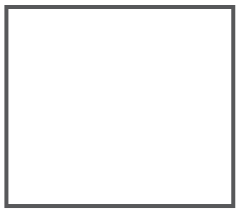

rectangle