Circle, semicircle or quarter circle

Are the following shapes a circle, a semicircle, or a quarter circle? Name them.

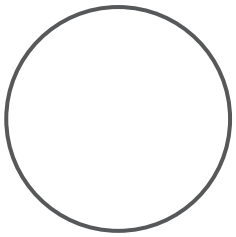

circle

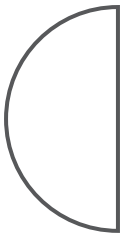

semicircle

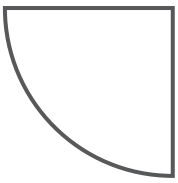

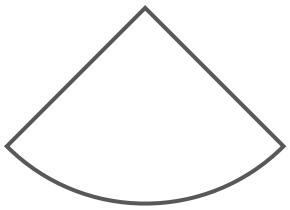

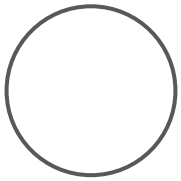

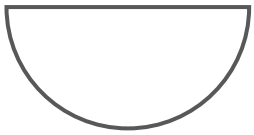

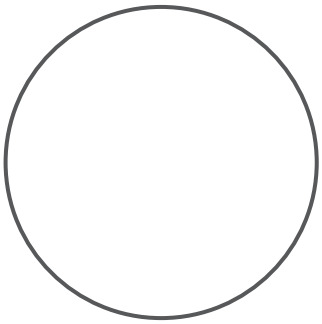

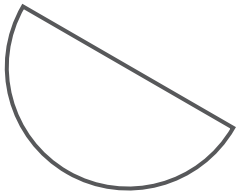

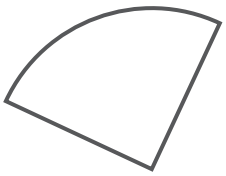

Circle, semicircle or quarter circle

Are the following shapes a circle, a semicircle, or a quarter circle? Name them.

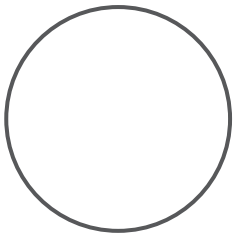

circle

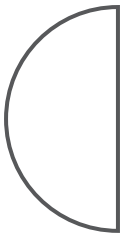

semicircle

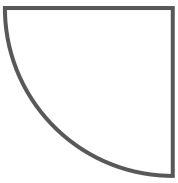

quarter circle

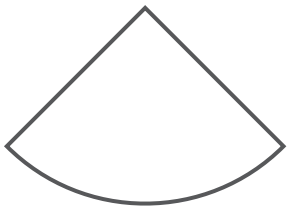

quarter circle

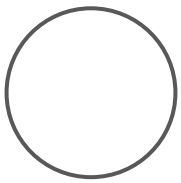

circle

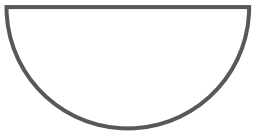

semicircle

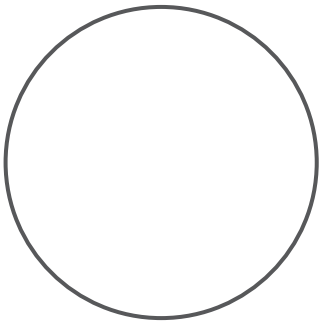

circle

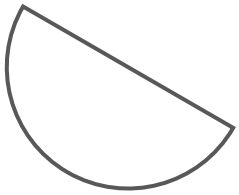

semicircle

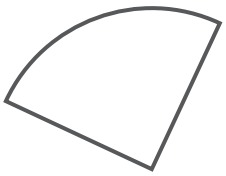

quarter circle