Shaded Sets

Name: _____ Score: _____

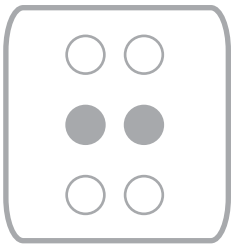

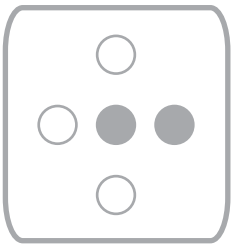

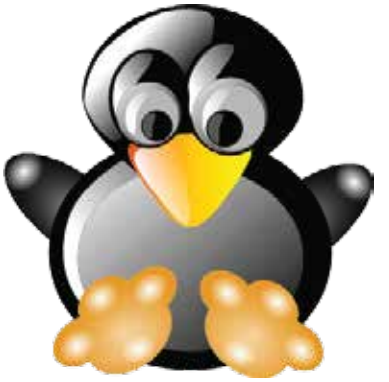

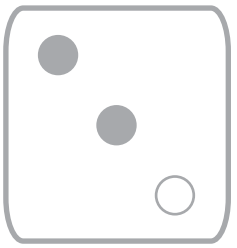

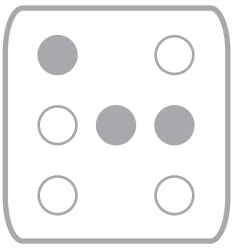

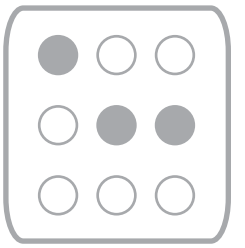

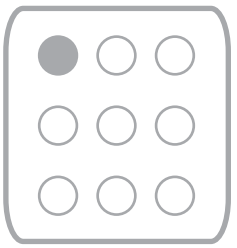

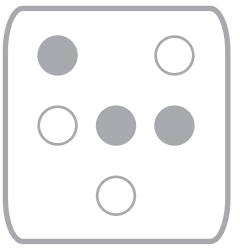

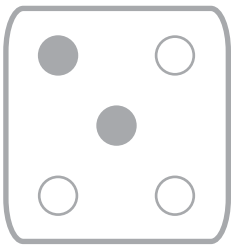

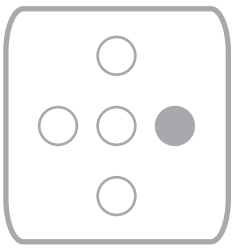

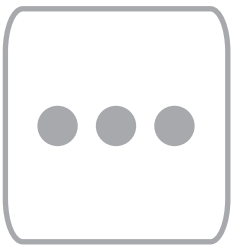

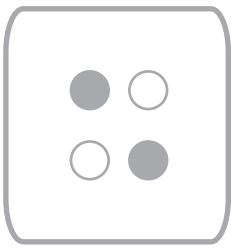

What fraction of each set is shaded?

copyright: www.mathinenglish.com

Answers

What fraction of each set is shaded?

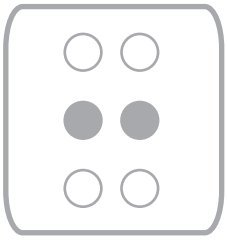

$\frac{2}{6}$

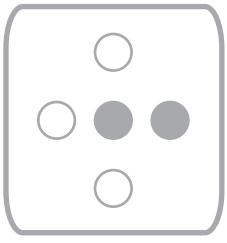

$\frac{2}{5}$

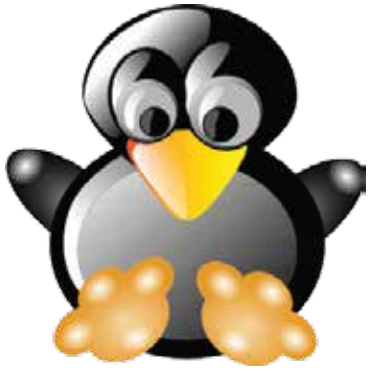

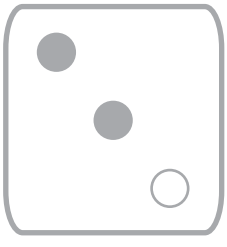

$\frac{2}{3}$

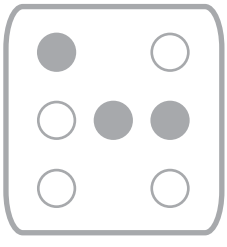

$\frac{3}{7}$

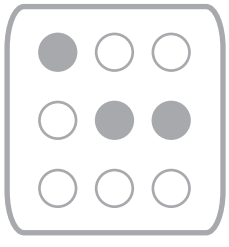

$\frac{3}{9}$

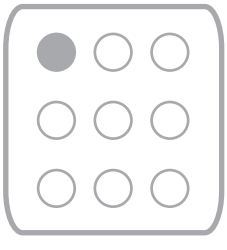

$\frac{1}{9}$

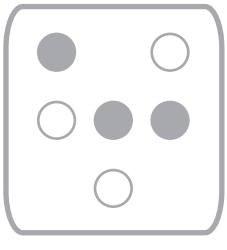

$\frac{3}{6}$

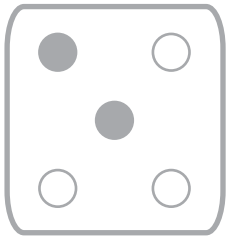

$\frac{2}{5}$

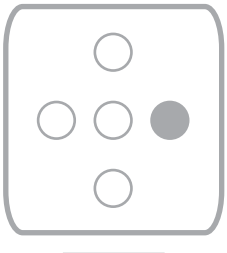

$\frac{1}{5}$

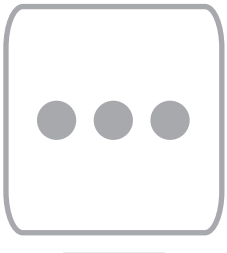

$\frac{3}{3}$

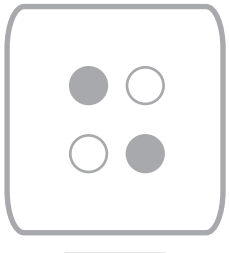

$\frac{2}{4}$

copyright: www.mathinenglish.com