Shaded Sets

Name: _____ Score: _____

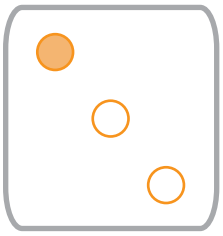

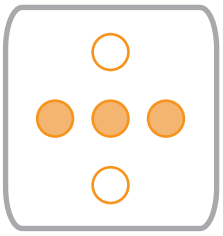

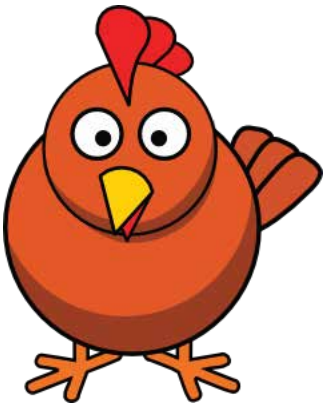

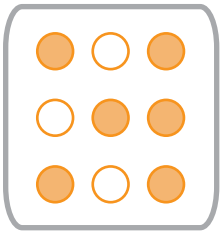

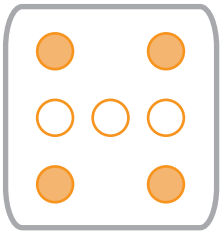

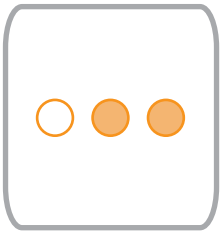

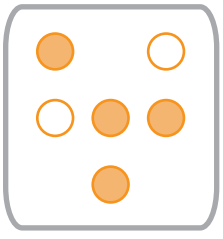

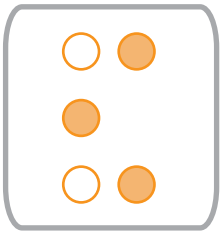

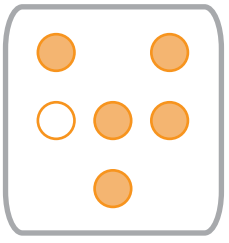

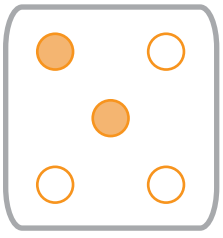

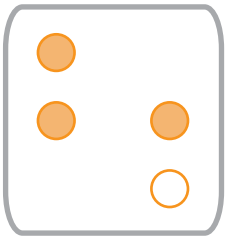

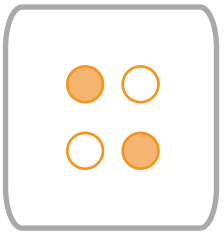

What fraction of each set is shaded?

copyright: www.mathinenglish.com

Answers

What fraction of each set is shaded?

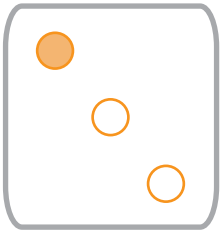

$\frac{1}{3}$

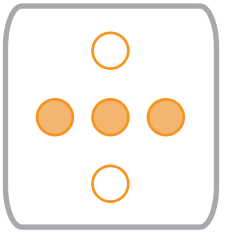

$\frac{3}{5}$

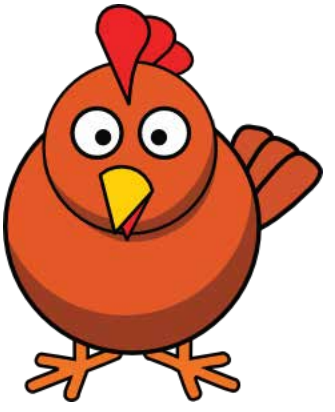

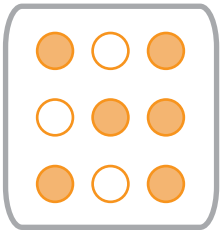

$\frac{6}{9}$

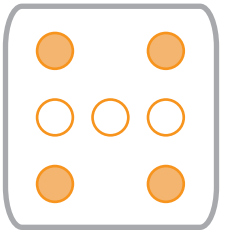

$\frac{4}{7}$

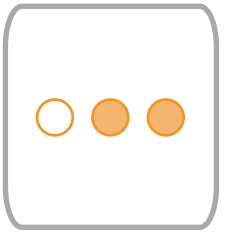

$\frac{2}{3}$

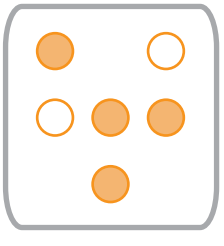

$\frac{4}{6}$

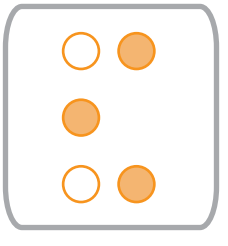

$\frac{3}{5}$

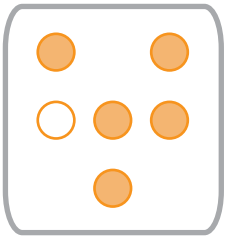

$\frac{5}{6}$

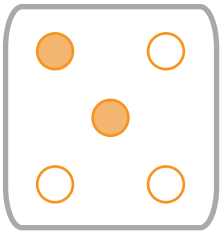

$\frac{2}{5}$

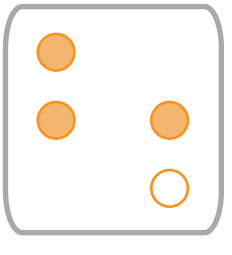

$\frac{3}{4}$

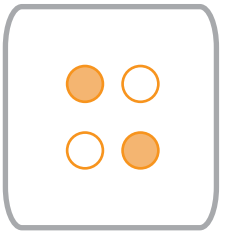

$\frac{2}{4}$

copyright: www.mathinenglish.com