What Fraction?

Name: _____ Score: _____

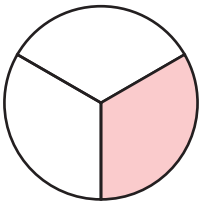

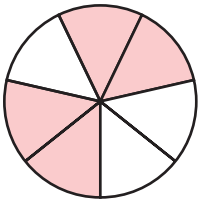

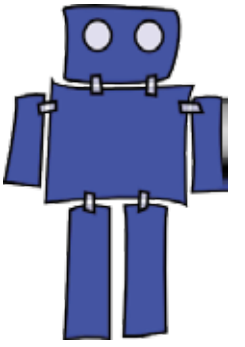

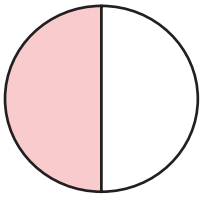

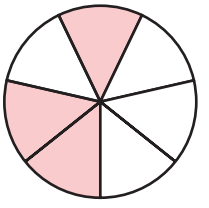

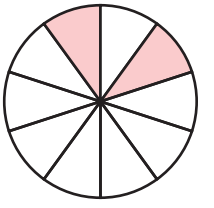

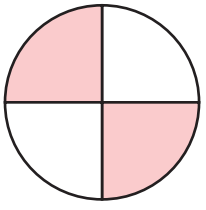

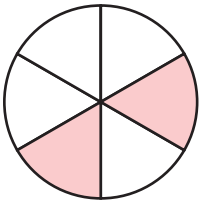

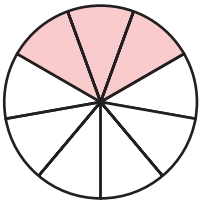

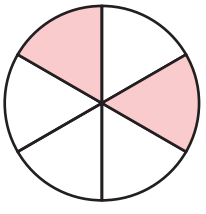

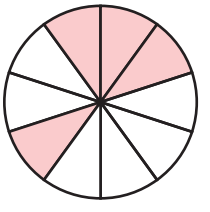

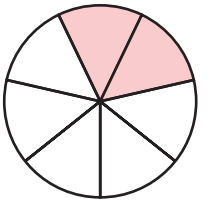

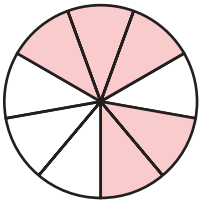

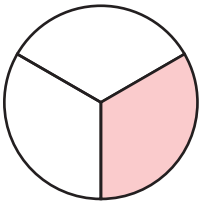

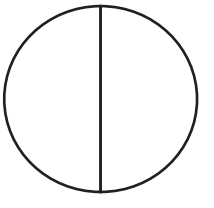

What fraction of each circle is shaded?

copyright: www.mathinenglish.com

Answers

What fraction of each circle is shaded?

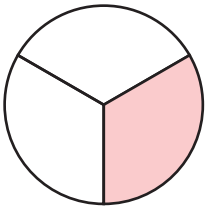

$\frac{1}{3}$

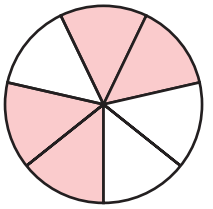

$\frac{4}{7}$

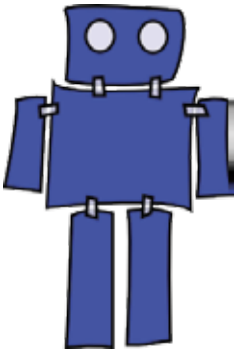

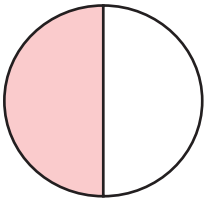

$\frac{1}{2}$

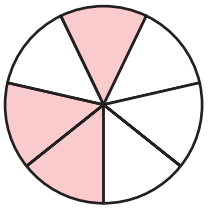

$\frac{3}{7}$

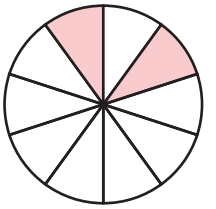

$\frac{2}{10}$

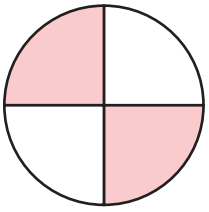

$\frac{2}{4}$

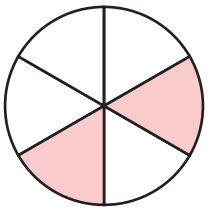

$\frac{2}{6}$

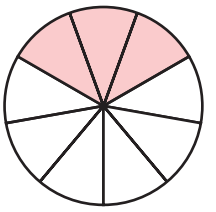

$\frac{3}{9}$

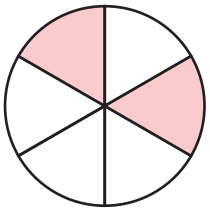

$\frac{2}{6}$

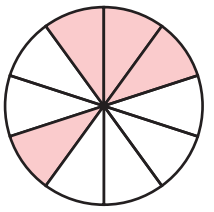

$\frac{4}{10}$

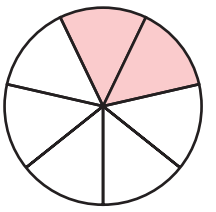

$\frac{2}{7}$

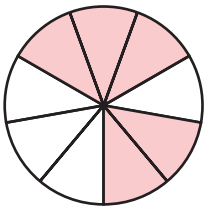

$\frac{5}{9}$

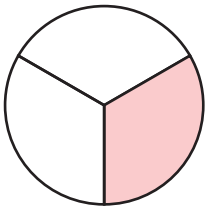

$\frac{1}{3}$

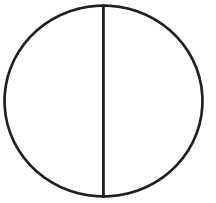

$\frac{0}{2}$

copyright: www.mathinenglish.com