Measuring Length

Name: _____ Class: _____

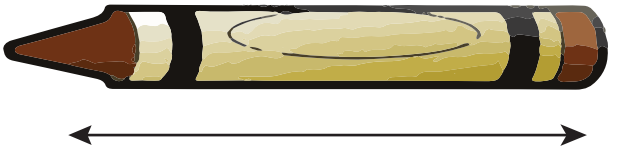

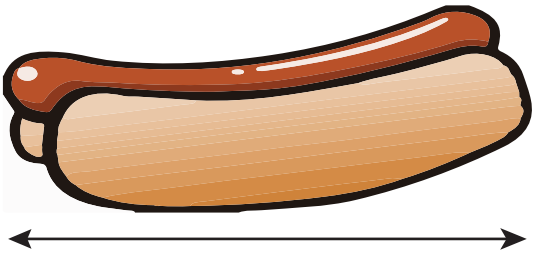

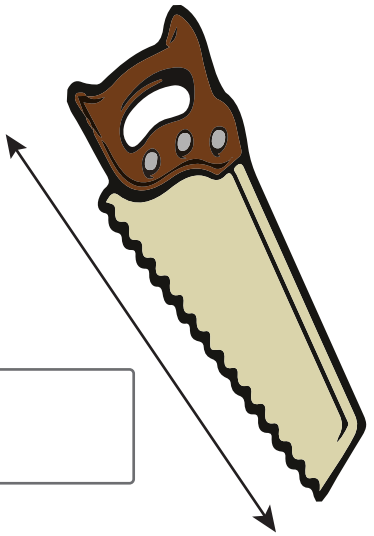

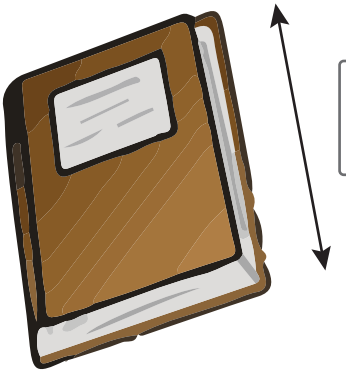

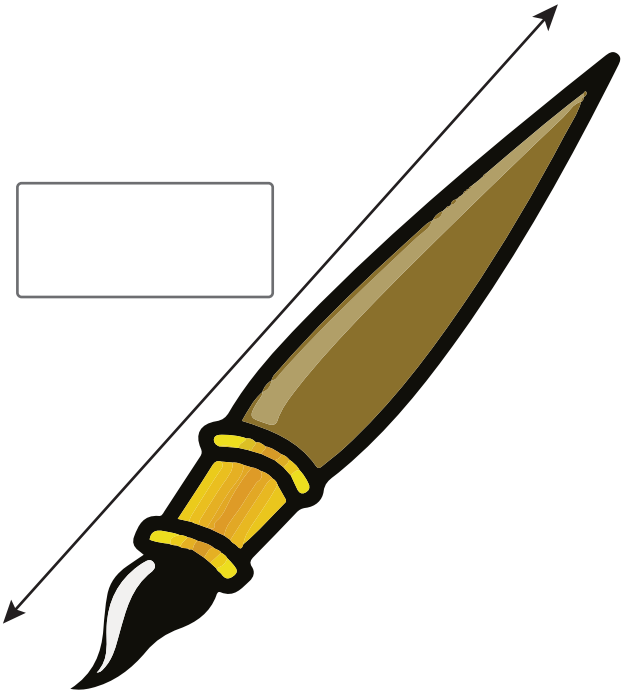

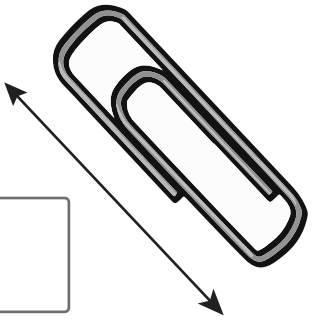

Use your ruler and measure the length of the following items. Round off to the nearest centimeter. Write your answers in the boxes.

copyright: www.mathinenglish.com

Answers

Use your ruler and measure the length of the following items. Round off to the nearest centimeter. Write your answers in the boxes.

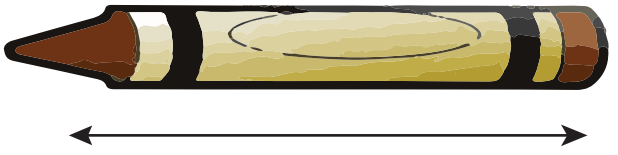

8 cm

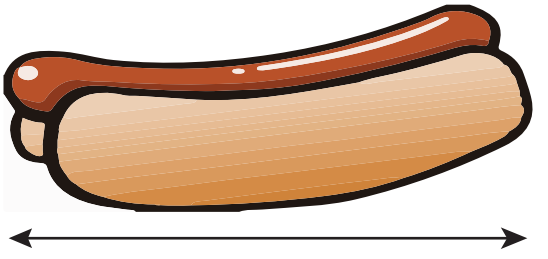

7 cm

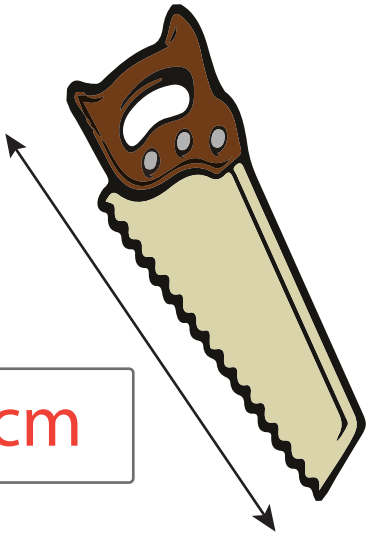

6 cm

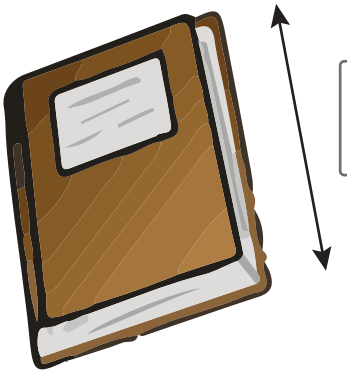

4 cm

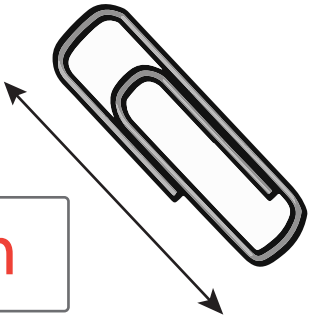

4 cm

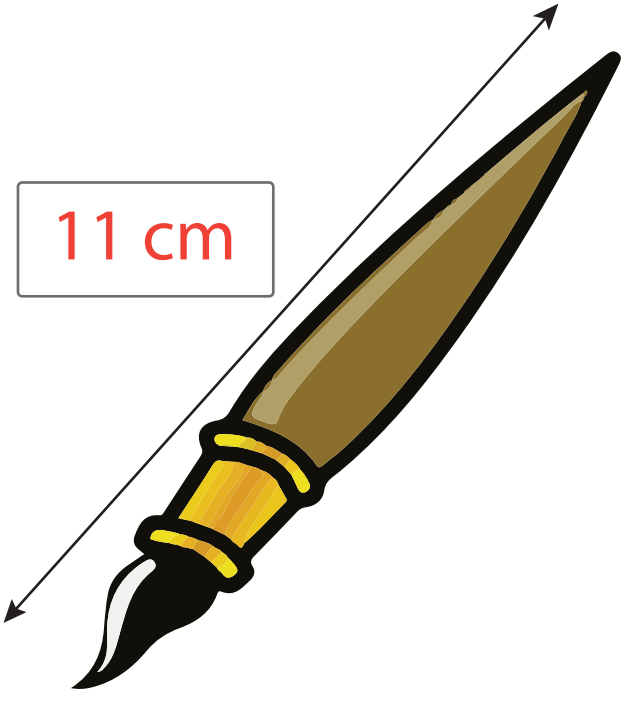

11 cm

copyright: www.mathinenglish.com