3D Shapes

Name: _____ Class: _____

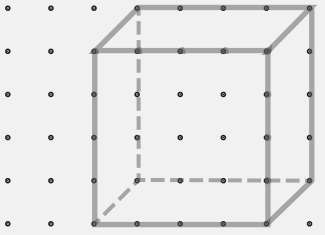

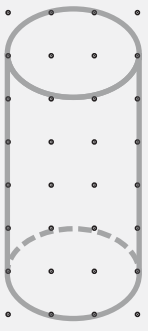

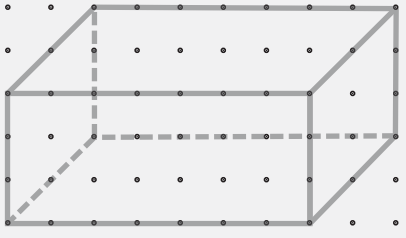

Create identical 3D shapes in the empty grids.

copyright: www.mathinenglish.com

Answers

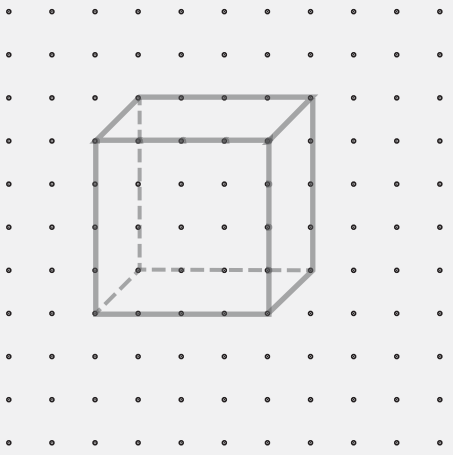

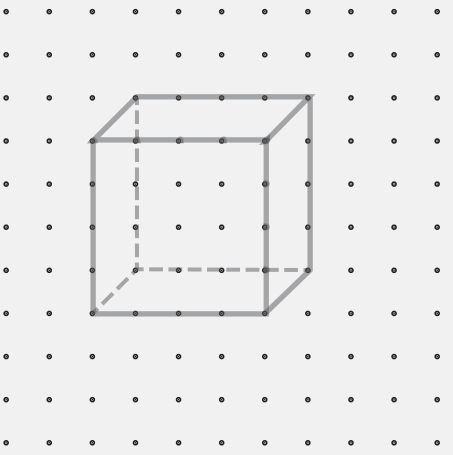

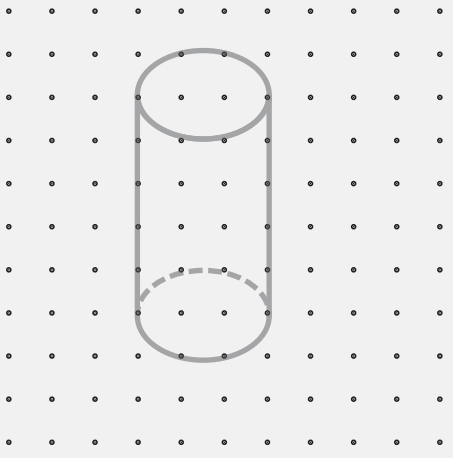

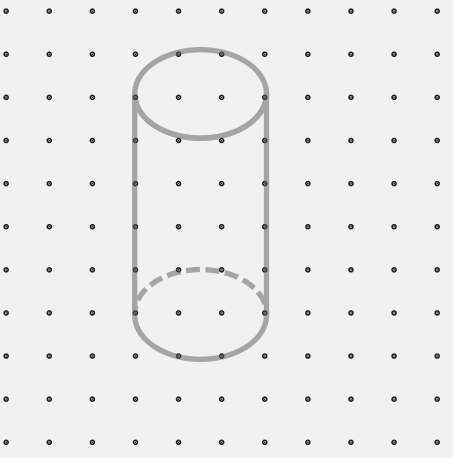

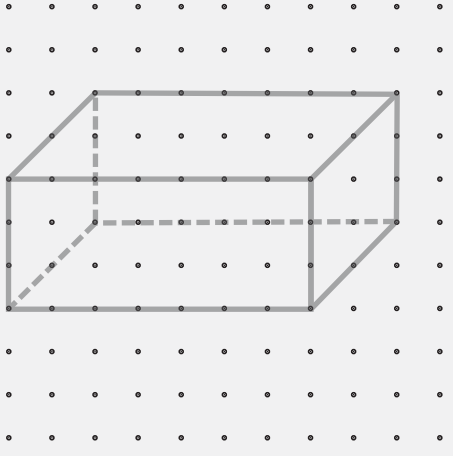

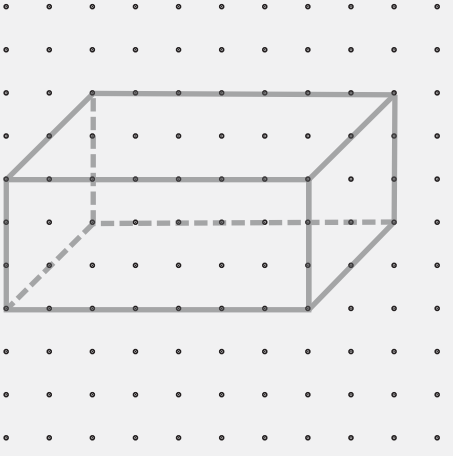

Create identical 3D shapes in the empty grids.

copyright: www.mathinenglish.com