Flat and Curved Surfaces

Name: _____ Class: _____

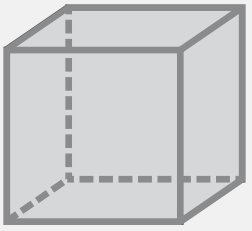

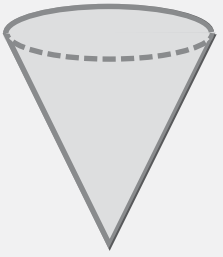

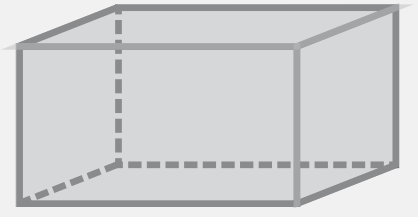

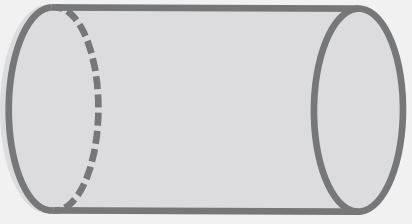

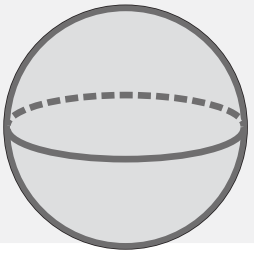

Are the 3D shapes made up of flat or curved surfaces?
Use the shape to draw a picture of a nice object.

copyright: www.mathinenglish.com

Answers

Are the 3D shapes made up of flat or curved surfaces?
Use the shape to draw a picture of a nice object.

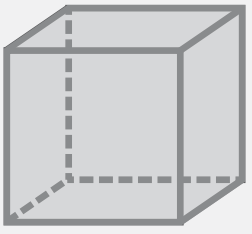

flat surfaces only

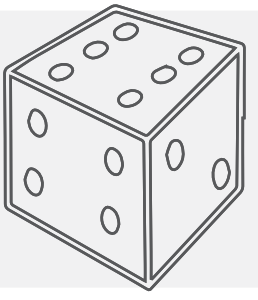

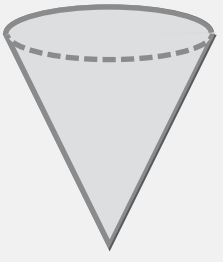

one flat and one curved surface

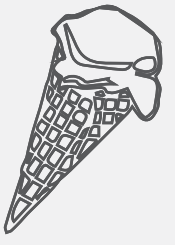

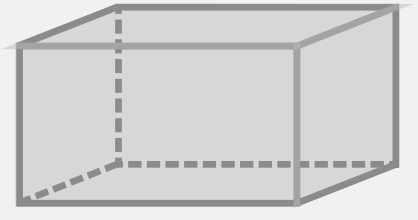

flat surfaces only

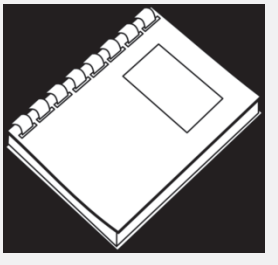

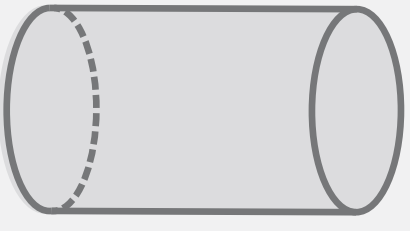

two flat and one curved surface

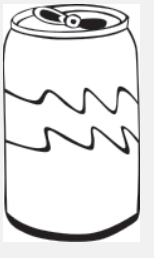

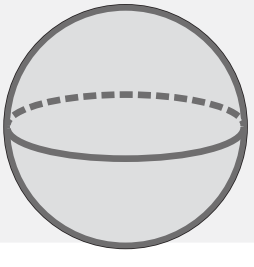

one curved surface

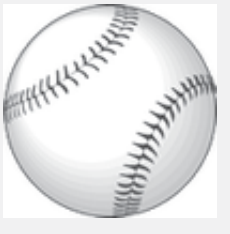

copyright: www.mathinenglish.com