Draw the Pointer

Name: _____ Class: _____

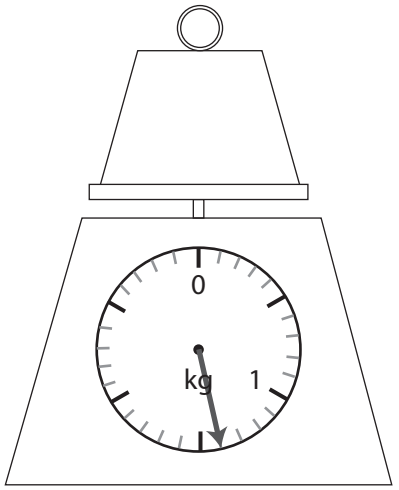

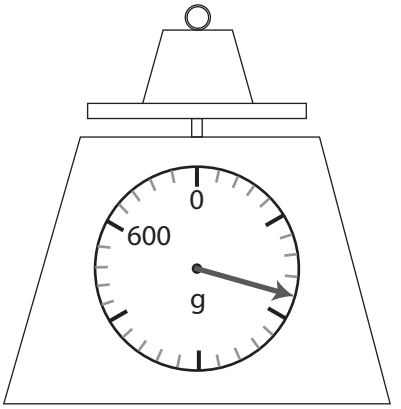

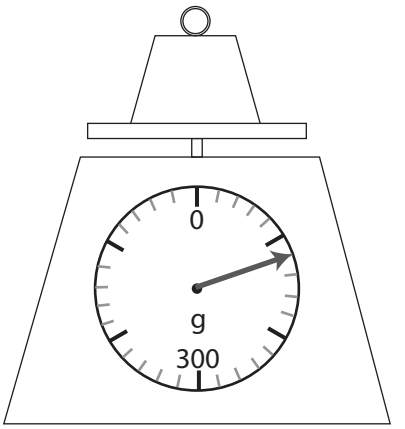

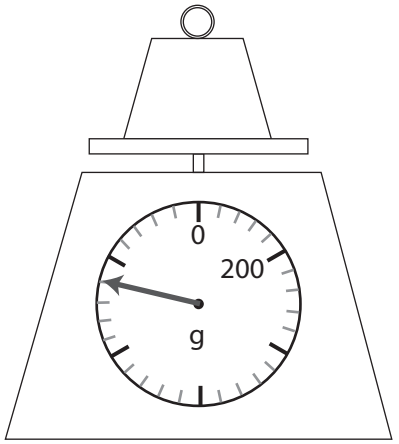

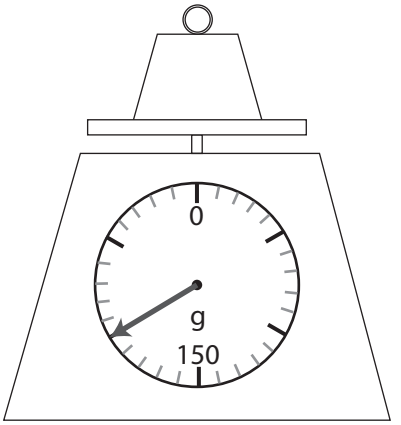

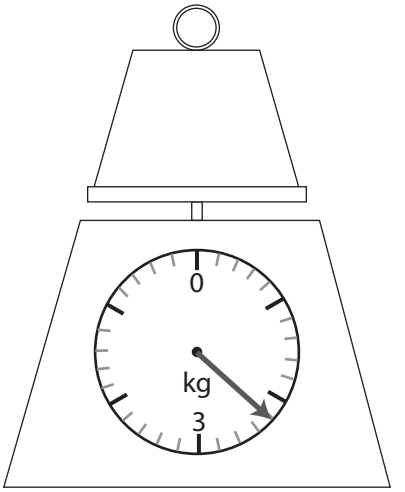

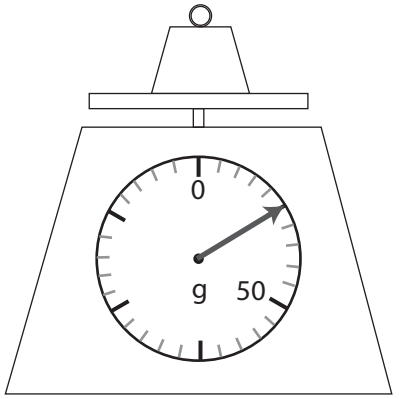

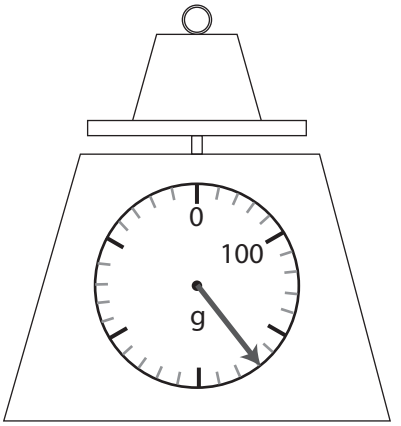

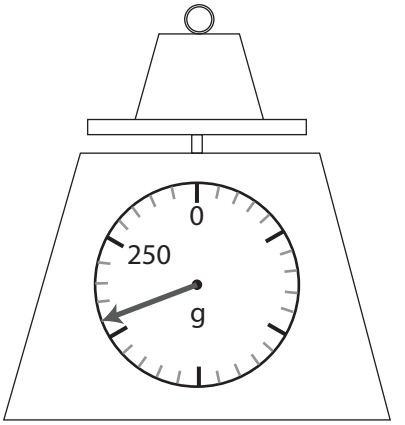

Read the following scales and fill in the masses. Answer in kilograms (kg) and grams (g).

copyright: www.mathinenglish.com

Answers

Read the following scales and fill in the masses. Answer in kilograms (kg) and grams (g).

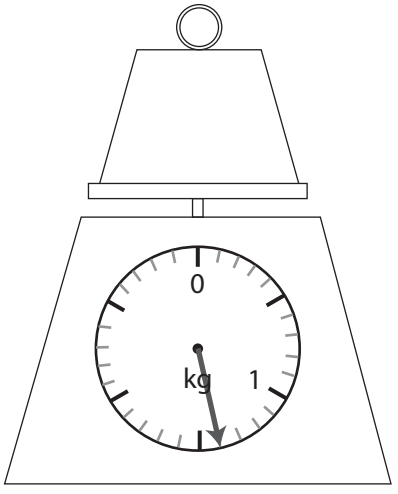

1,400 grams

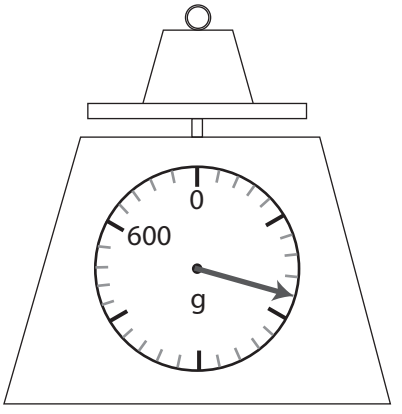

108 grams

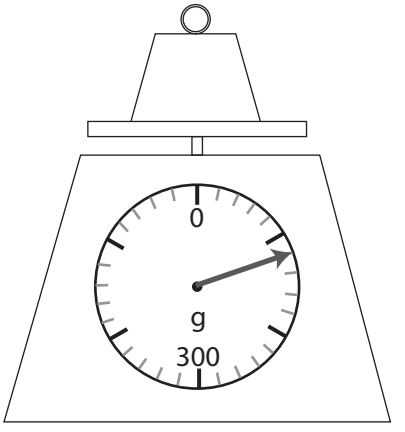

120 grams

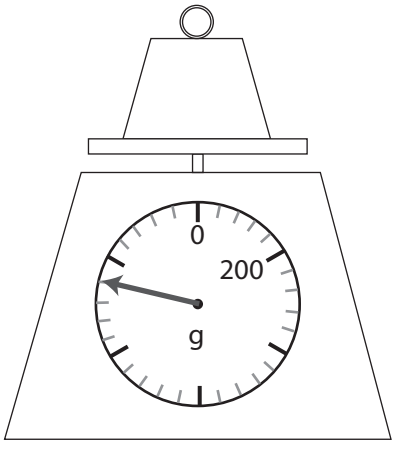

960 grams

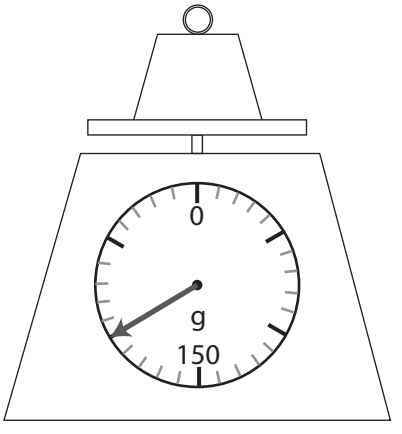

200 grams

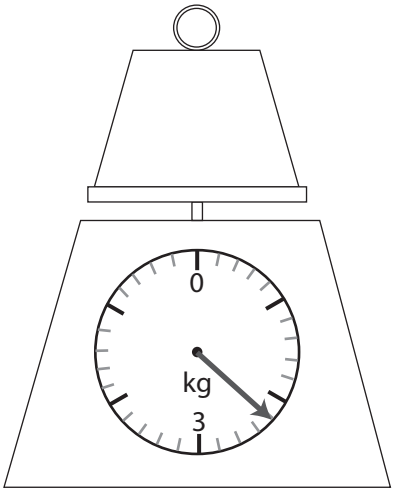

2,200 grams

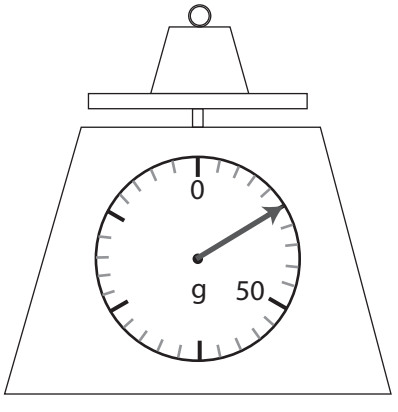

25 grams

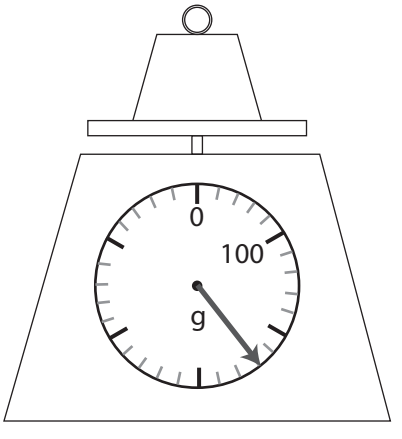

240 grams

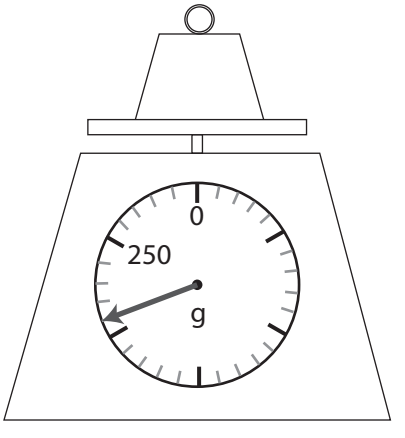

210 grams

copyright: www.mathinenglish.com