What time is it?

Name: _____ Class: _____

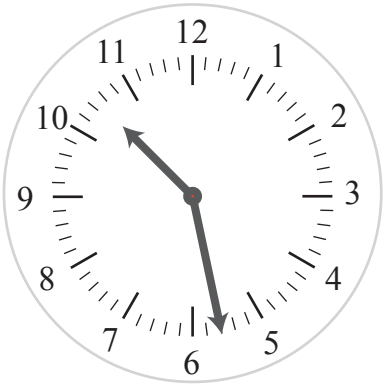

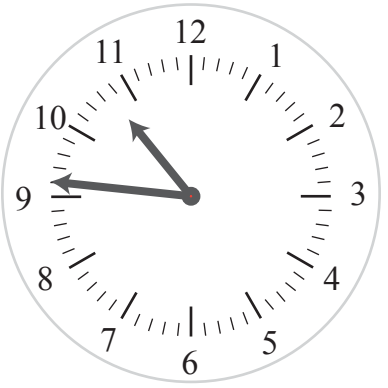

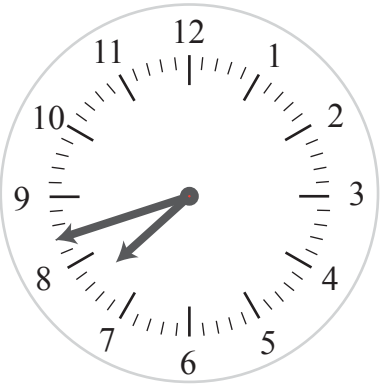

Read the clocks and tell the time to the nearest minute.

10:28

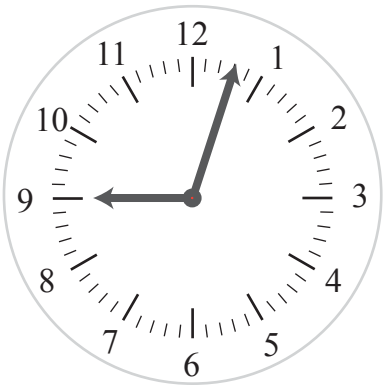

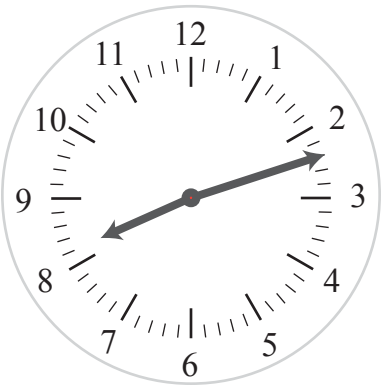

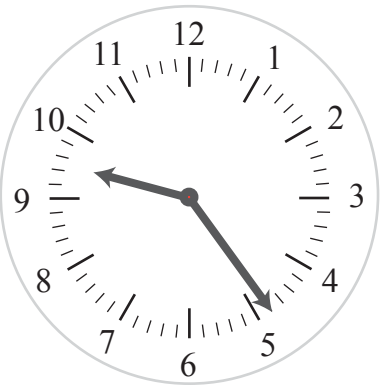

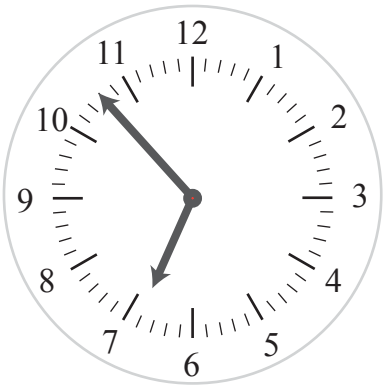

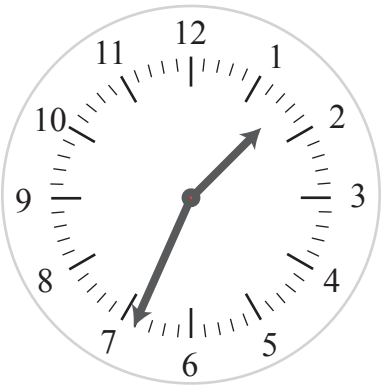

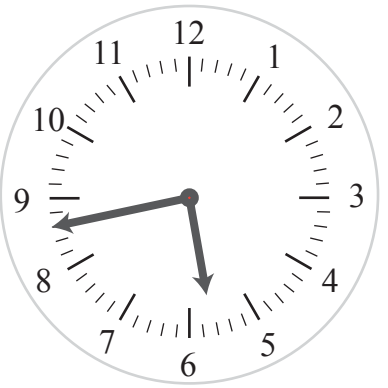

copyright: www.mathinenglish.com

Answers

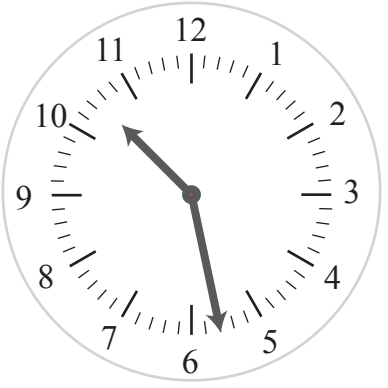

Read the clocks and tell the time to the nearest minute.

10 : 28

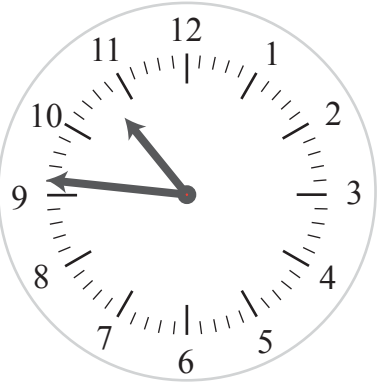

10 : 46

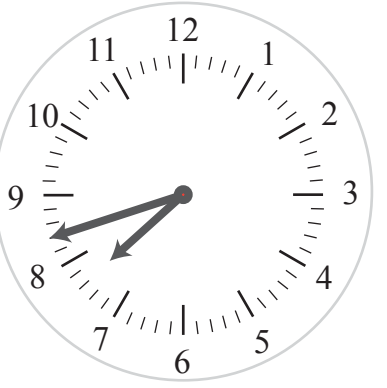

07 : 42

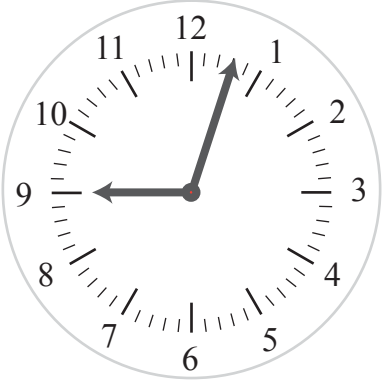

09 : 03

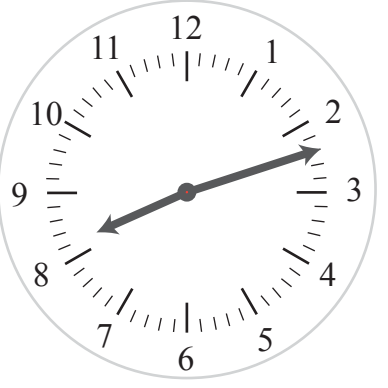

08 : 12

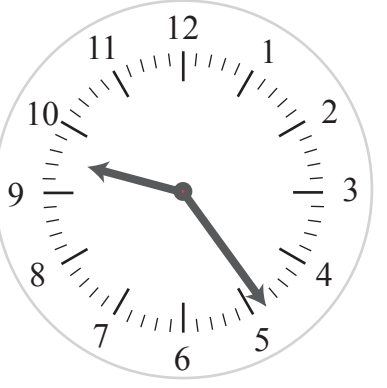

09 : 24

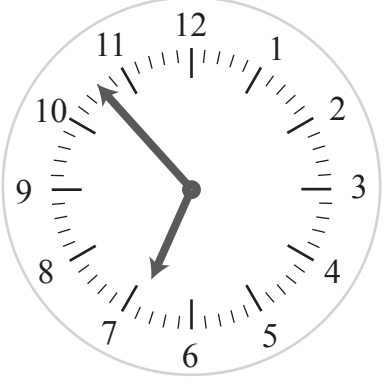

06 : 53

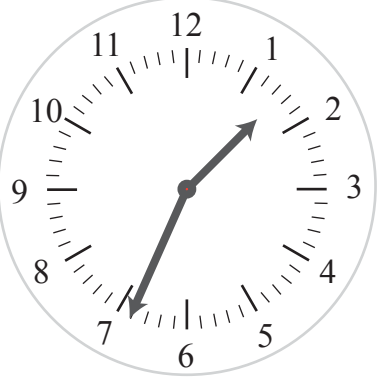

01 : 34

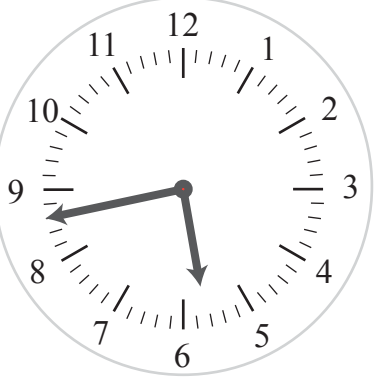

05 : 43

copyright: www.mathinenglish.com