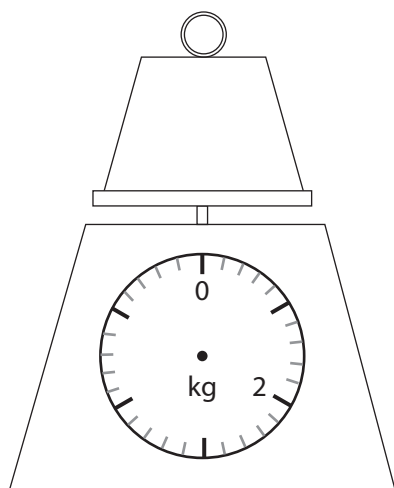



# Draw the Pointer

Name: \_\_\_\_\_ Class: \_\_\_\_\_


Draw the pointer on each of the following weighing scales.




2,800 grams




180 grams



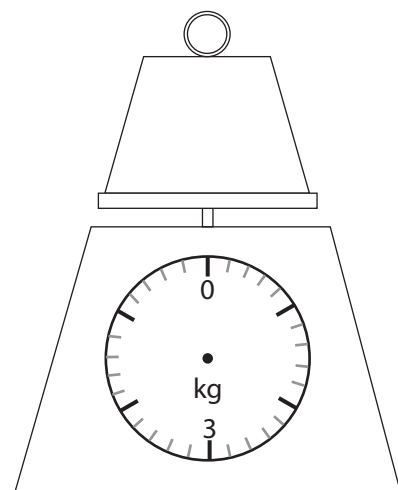
240 grams



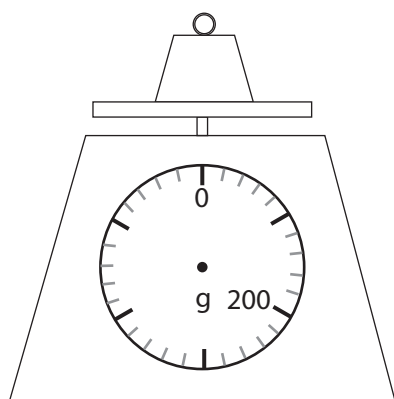
480 grams




200 grams




2,200 grams



100 grams




240 grams




210 grams

# Answers

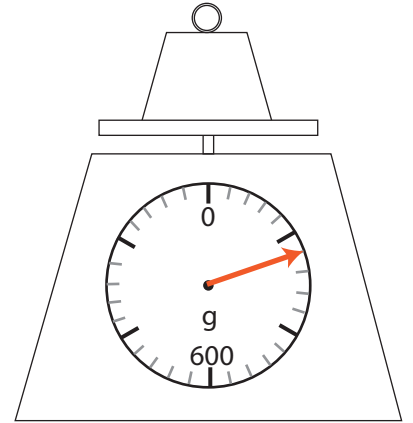
Draw the pointer on each of the following weighing scales.




2,800 grams




180 grams



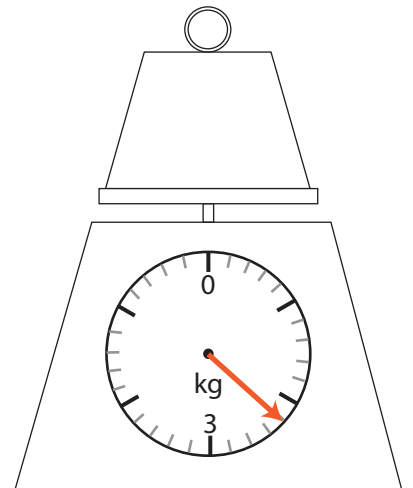
240 grams




480 grams




200 grams




2,200 grams



100 grams



240 grams



210 grams