Fraction Fun

Name: _____ Class: _____

Color $\frac{1}{2}$ of each shape

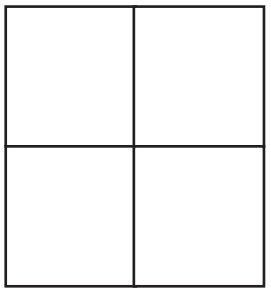

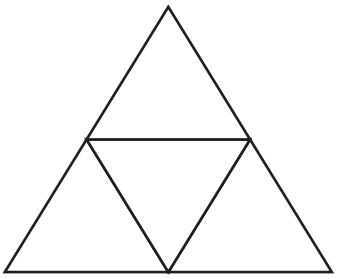

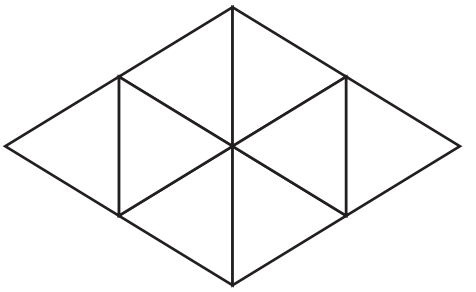

Color $\frac{1}{3}$ of each shape

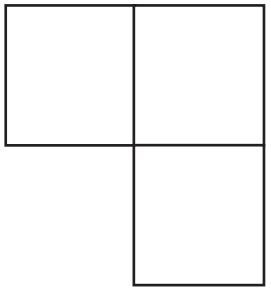

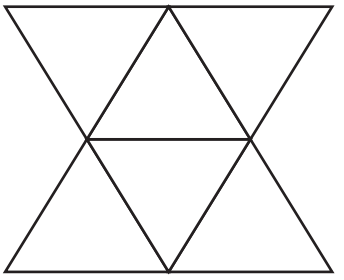

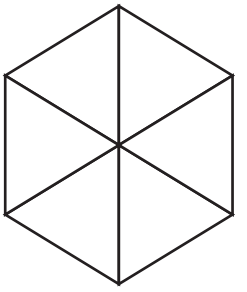

Color $\frac{1}{4}$ of each shape

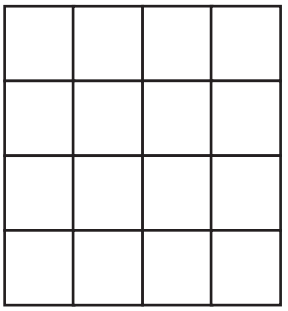

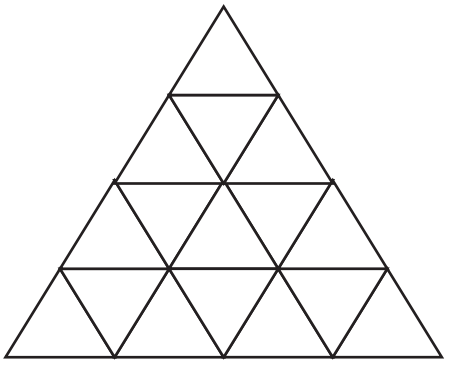

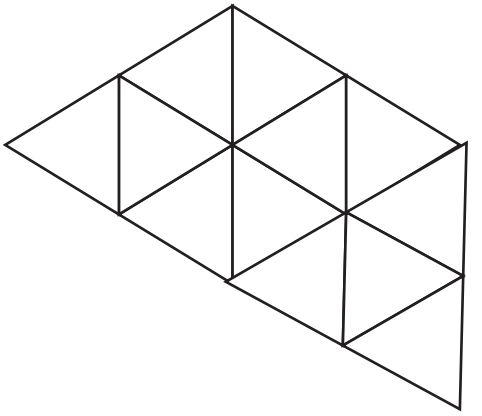

copyright: www.mathinenglish.com

Answers

Color $\frac{1}{2}$ of each shape

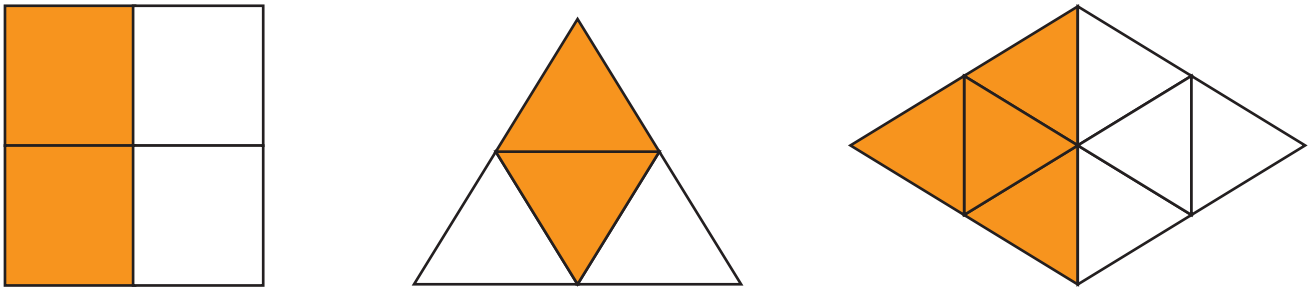

Color $\frac{1}{3}$ of each shape

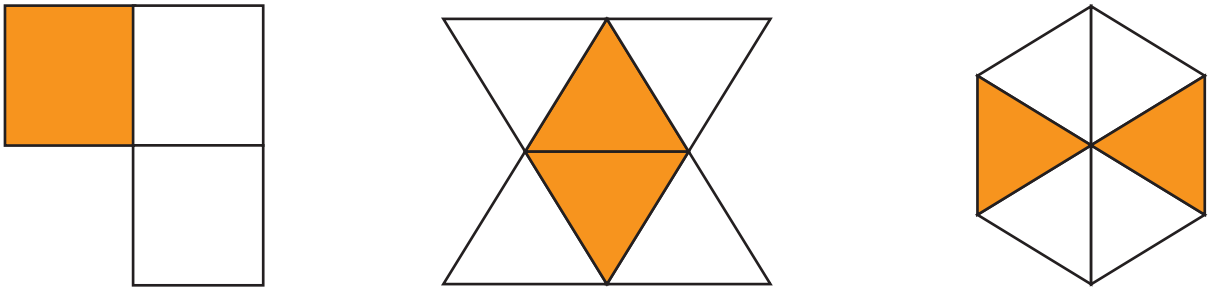

Color $\frac{1}{4}$ of each shape

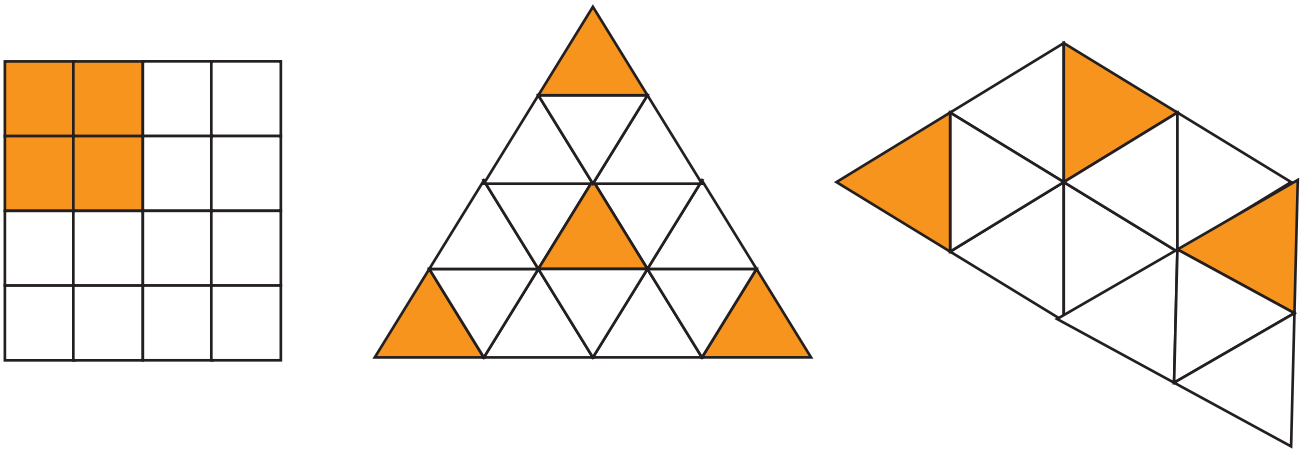

NB: Other combinations are possible