Decimal Shaded Squares (100 blocks)

Name: _____ Score: _____

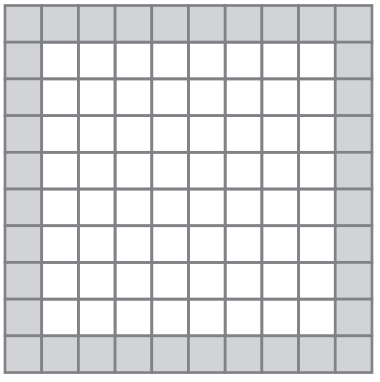

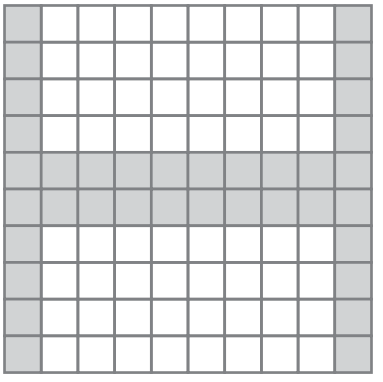

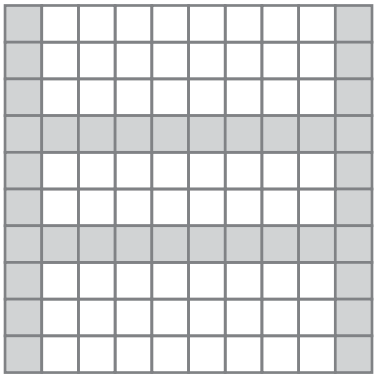

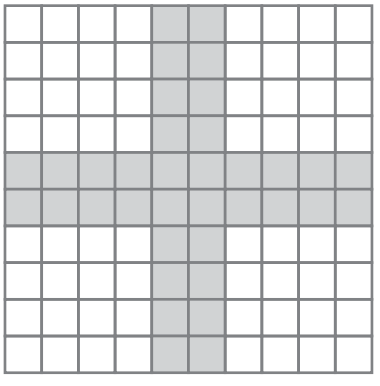

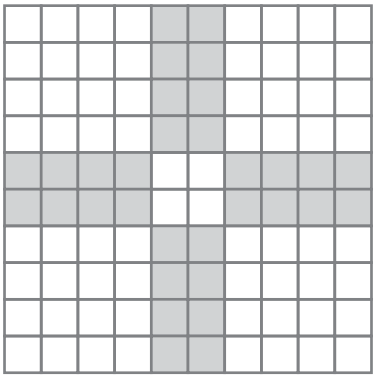

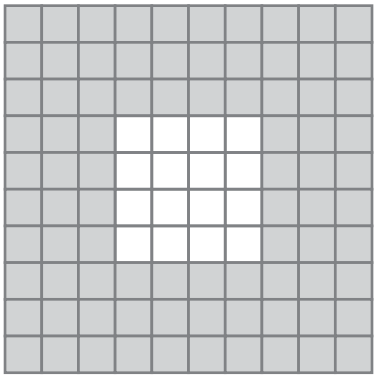

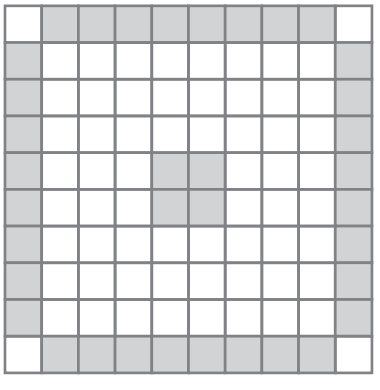

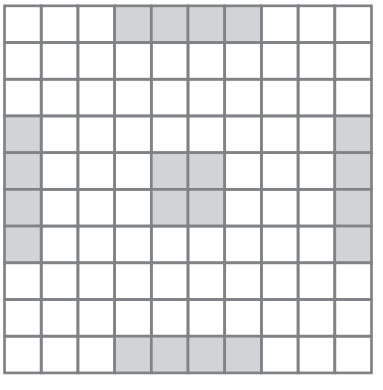

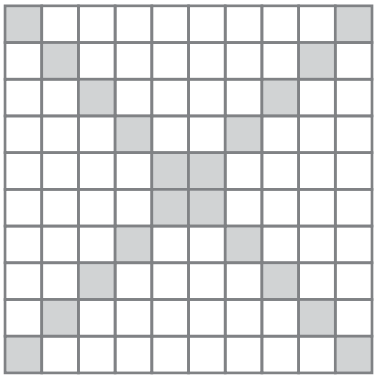

What part of the squares is shaded? Write this as a decimal.

copyright: www.mathinenglish.com

Answers

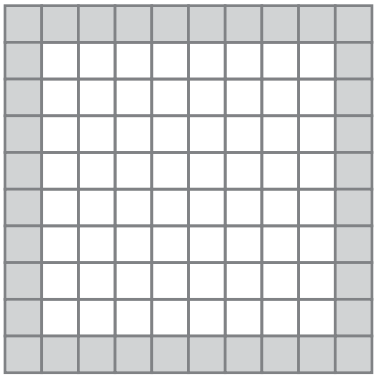

What part of the squares is shaded? Write this as a decimal.

0.36

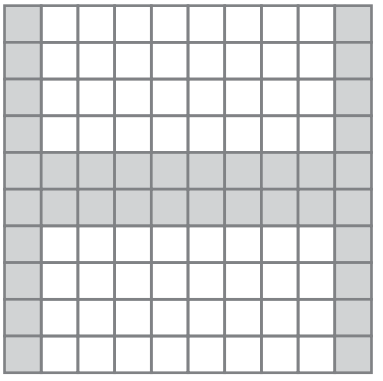

0.36

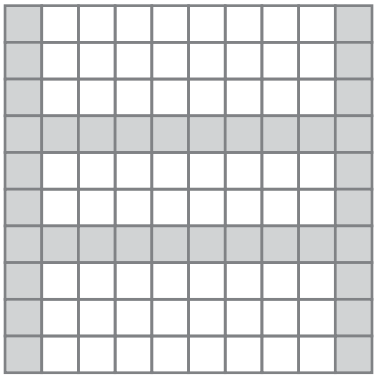

0.36

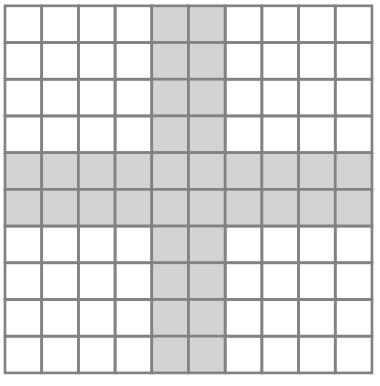

0.36

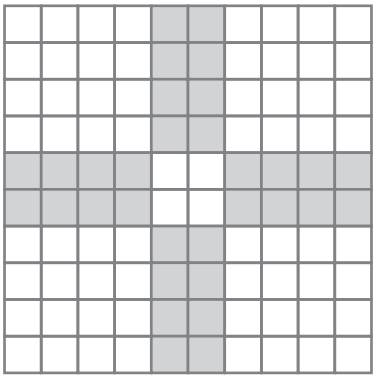

0.32

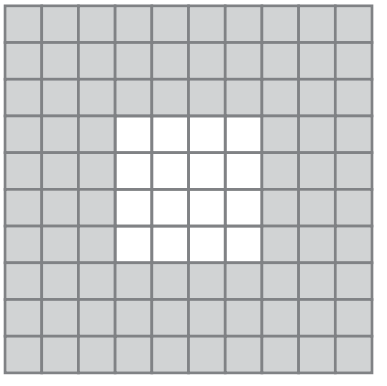

0.84

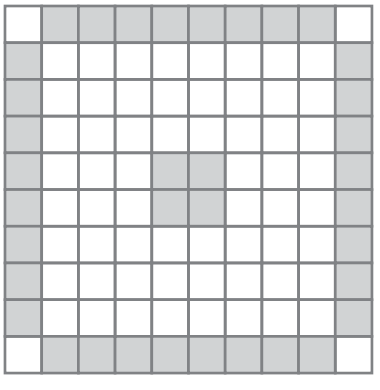

0.36

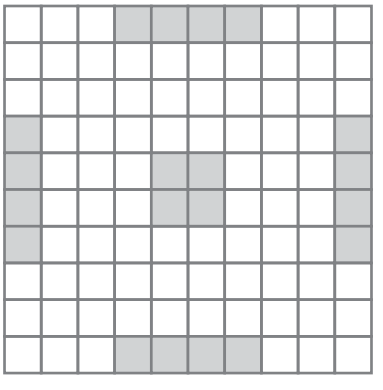

0.2

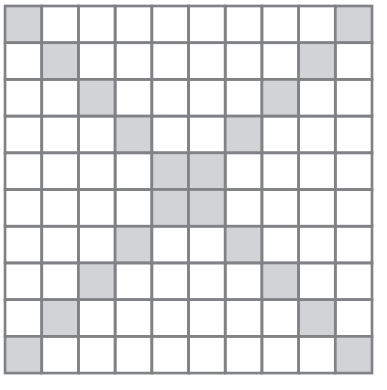

0.2

copyright: www.mathinenglish.com