Unknown Length

Name: _____ Class: _____

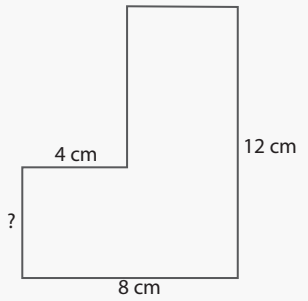

Find the length of the unknown (?) sides of the following compound shapes (not drawn to scale) given their areas.

Area: 68 cm^2

Length of ?: _____

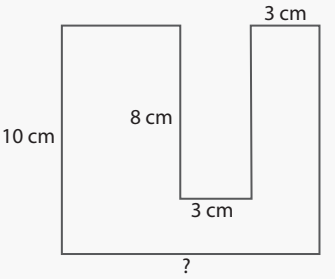

Area: 96 cm^2

Length of ?: _____

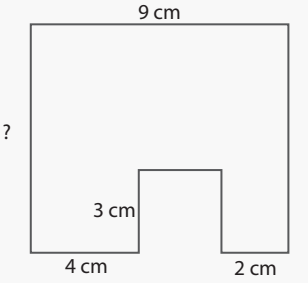

Area: 81 cm^2

Length of ?: _____

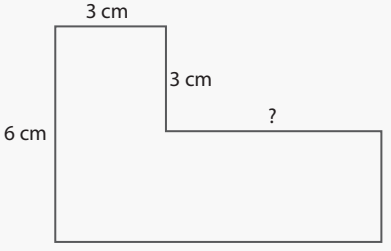

Area: 36 cm^2

Length of ?: _____

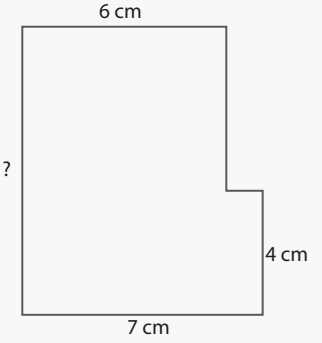

Area: 64 cm^2

Length of ?: _____

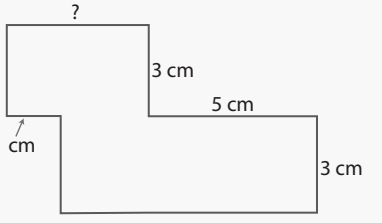

Area: 36 cm^2

Length of ?: _____

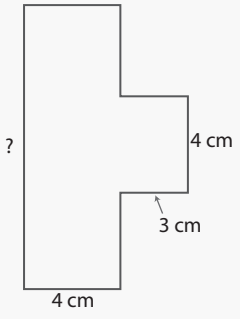

Area: 60 cm^2

Length of ?: _____

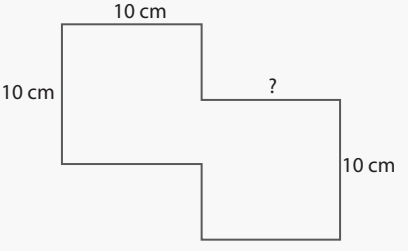

Area: 200 cm^2

Length of ?: _____

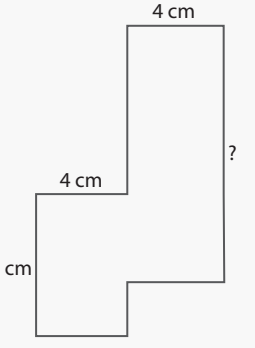

Area: 68 cm^2

Length of ?: _____

copyright: www.mathinenglish.com

Answers

Find the length of the unknown (?) sides of the following compound shapes (not drawn to scale) given their areas.

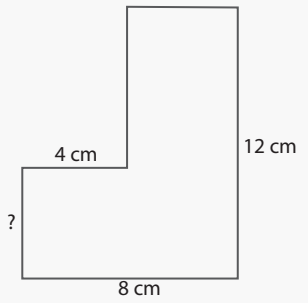

Area: 68 cm^2

Length of ?: 5 cm

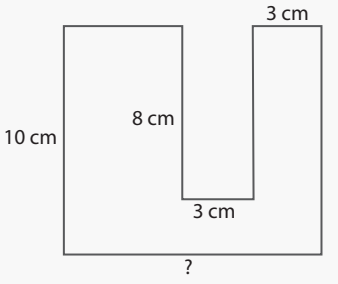

Area: 96 cm^2

Length of ?: 12 cm

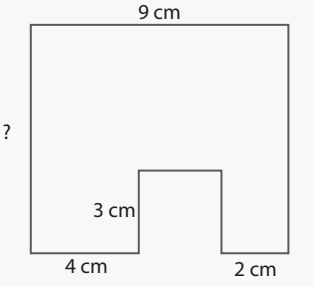

Area: 81 cm^2

Length of ?: 10 cm

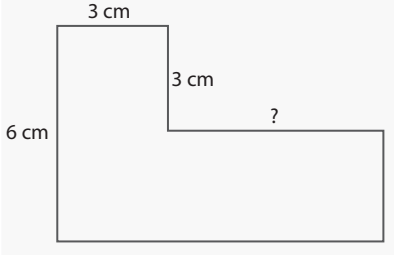

Area: 36 cm^2

Length of ?: 6 cm

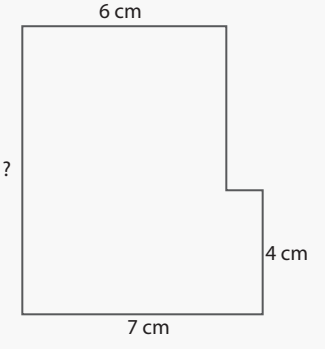

Area: 64 cm^2

Length of ?: 10 cm

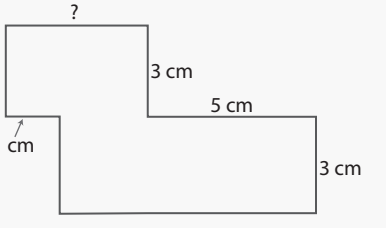

Area: 36 cm^2

Length of ?: 4 cm

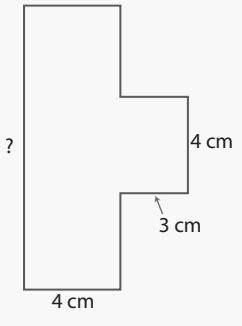

Area: 60 cm^2

Length of ?: 12 cm

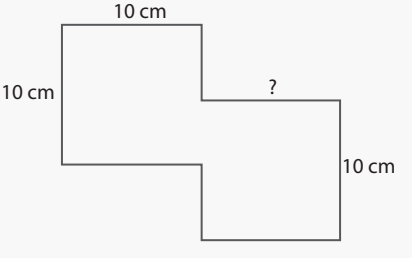

Area: 200 cm^2

Length of ?: 10 cm

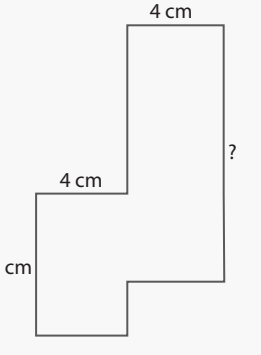

Area: 68 cm^2

Length of ?: 11 cm

copyright: www.mathinenglish.com