What Time is it?

Name: _____ Class: _____

Look at the clocks and write (in pm format) the time using the 24 hour clock.

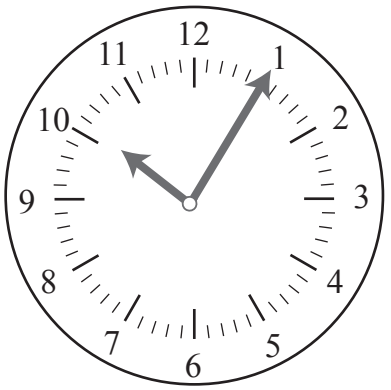

___ : ___

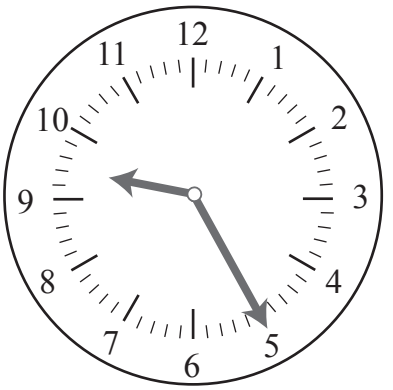

___ : ___

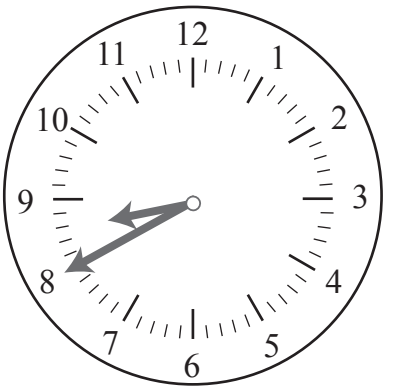

___ : ___

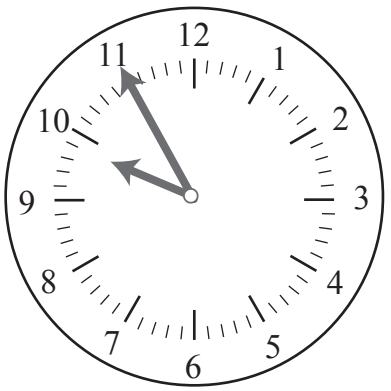

___ : ___

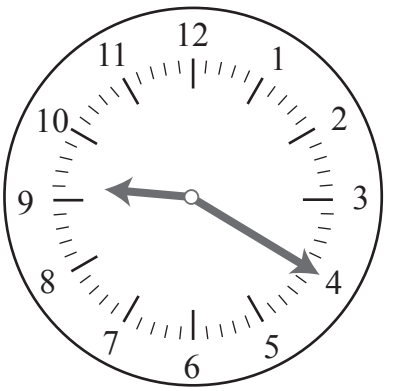

___ : ___

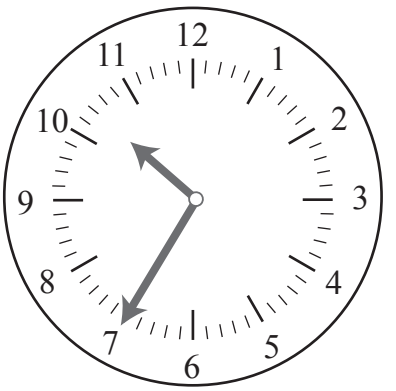

___ : ___

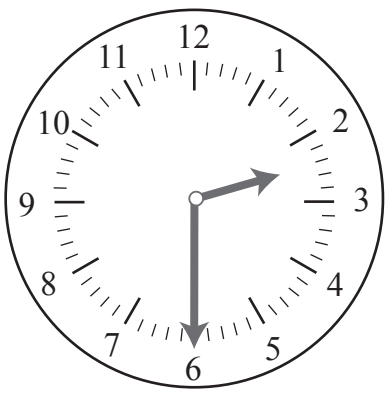

___ : ___

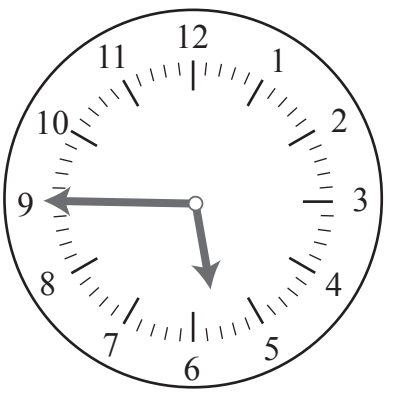

___ : ___

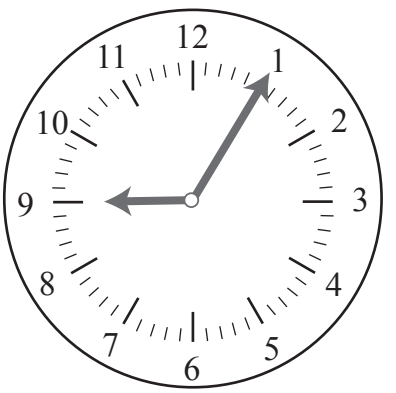

___ : ___

copyright: www.mathinenglish.com

Answers

Look at the clocks and write (in pm format) the time using the 24 hour clock.

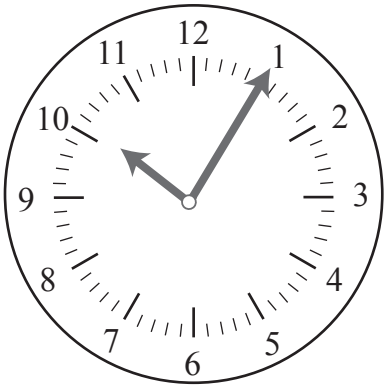

22 : 05

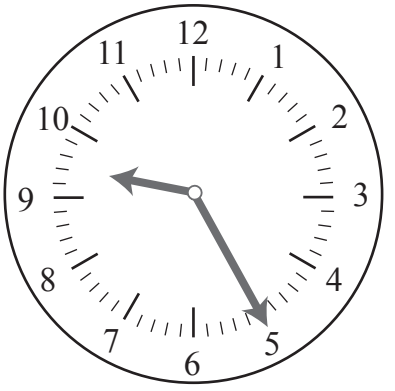

21 : 25

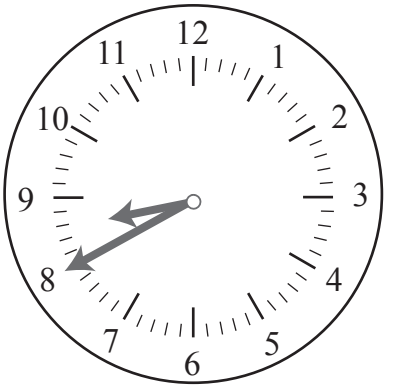

20 : 40

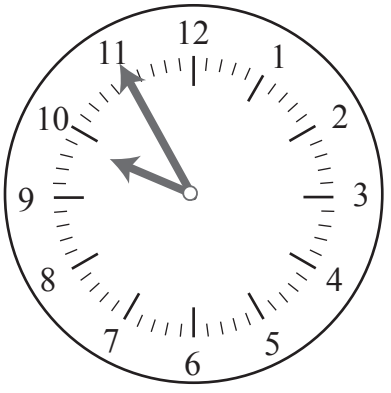

21 : 55

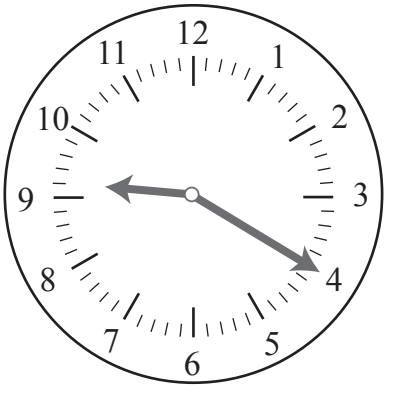

21 : 20

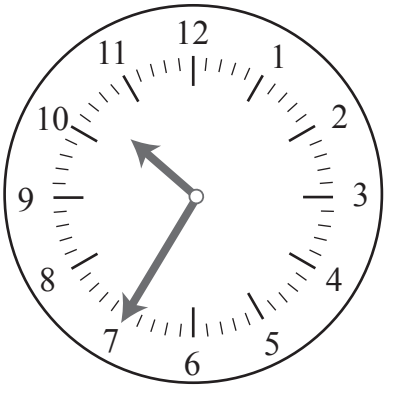

22 : 35

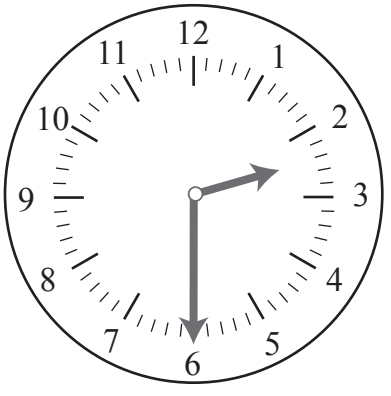

14 : 30

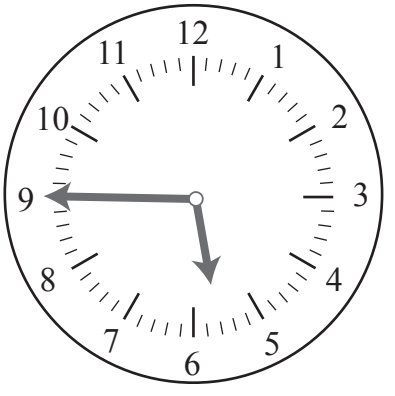

17 : 45

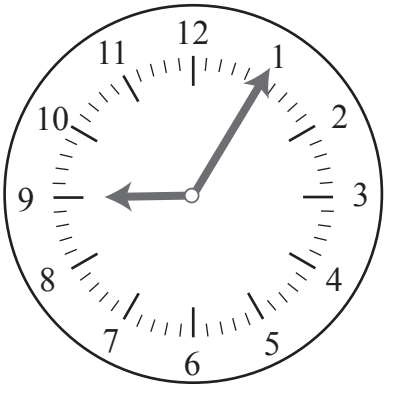

21 : 05

copyright: www.mathinenglish.com