What Time is it?

Name: _____ Class: _____

Look at the clocks and write (in pm format) the time using the 24 hour clock.

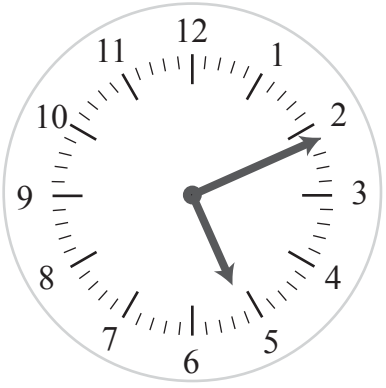

___ : ___

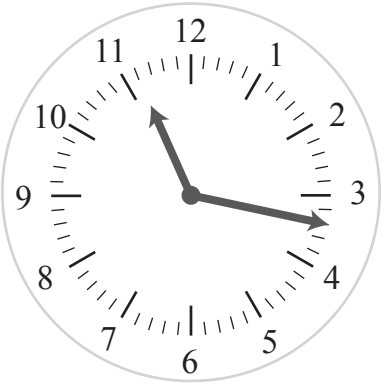

___ : ___

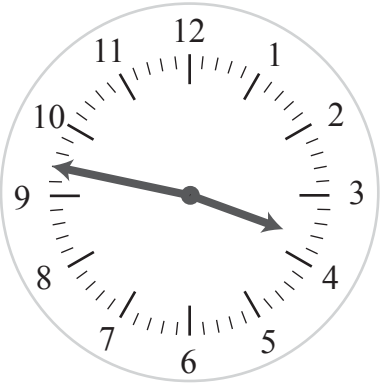

___ : ___

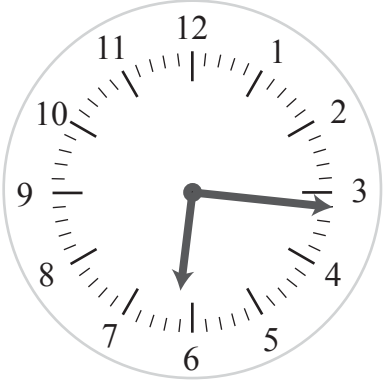

___ : ___

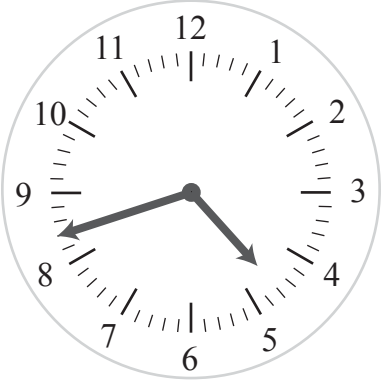

___ : ___

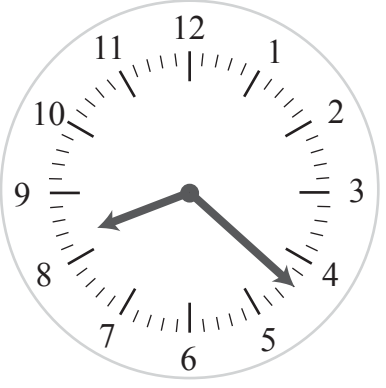

___ : ___

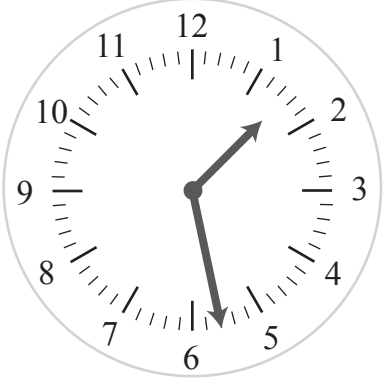

___ : ___

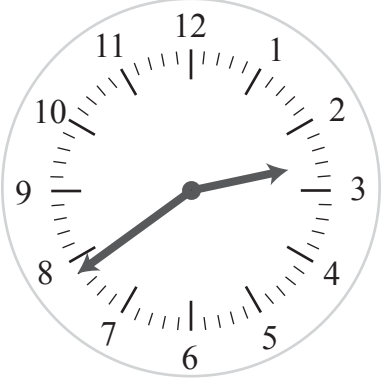

___ : ___

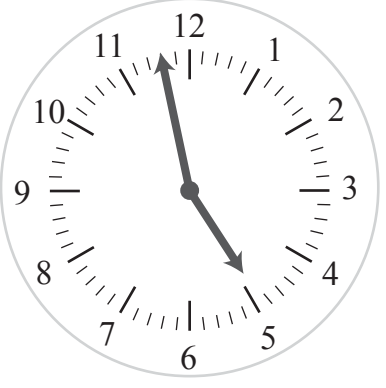

___ : ___

copyright: www.mathinenglish.com

Answers

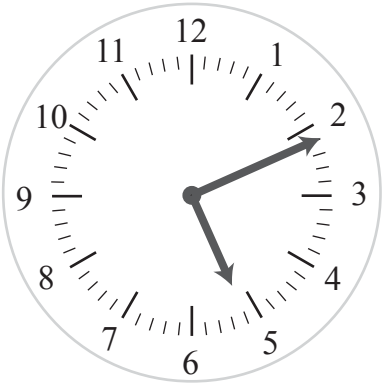

Look at the clocks and write (in pm format) the time using the 24 hour clock.

17 : 11

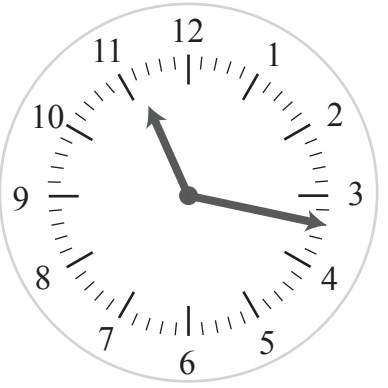

23 : 17

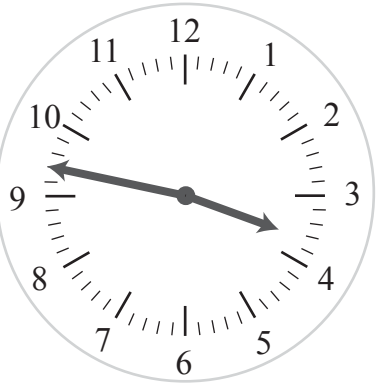

15 : 47

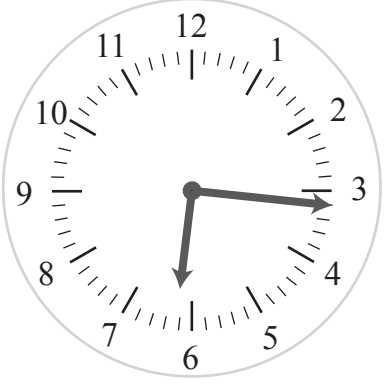

18 : 16

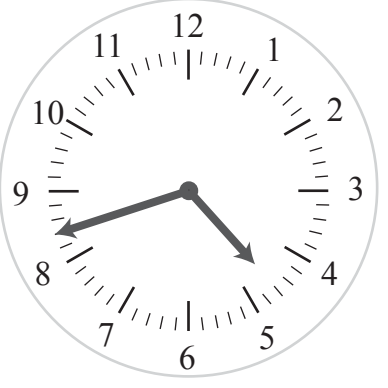

16 : 42

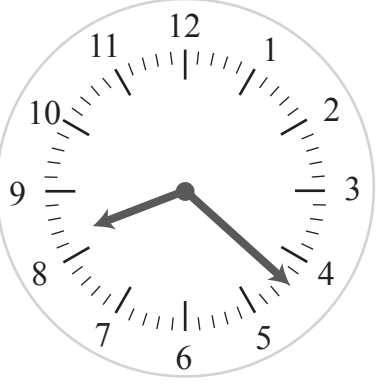

20 : 22

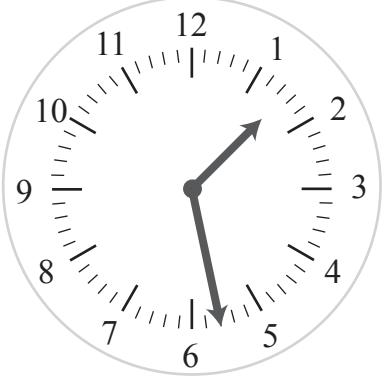

13 : 28

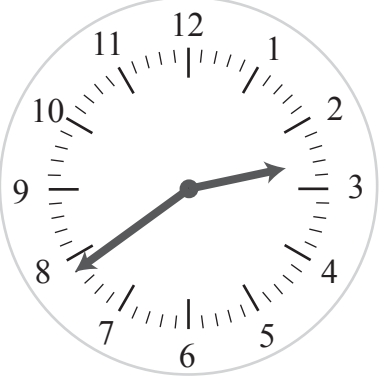

14 : 39

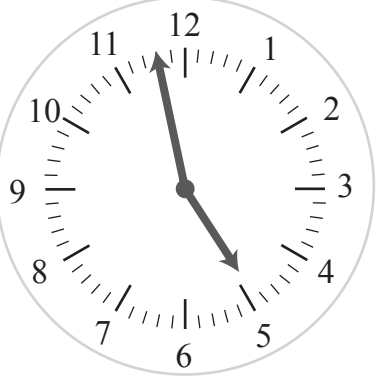

16 : 58

copyright: www.mathinenglish.com