Shade a Percentage of Blocks

Name: _____ Score: _____

Shade a percentage of the blocks in each figure.

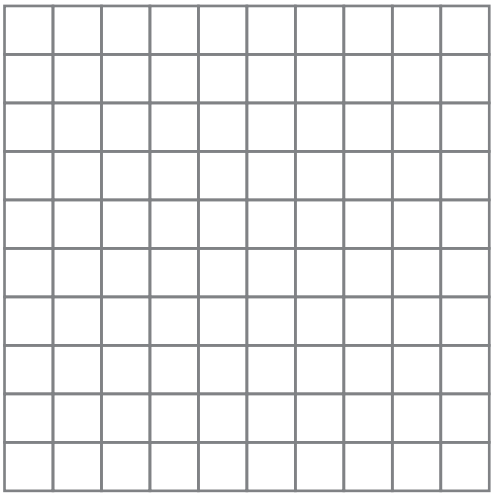

Shade 60 %

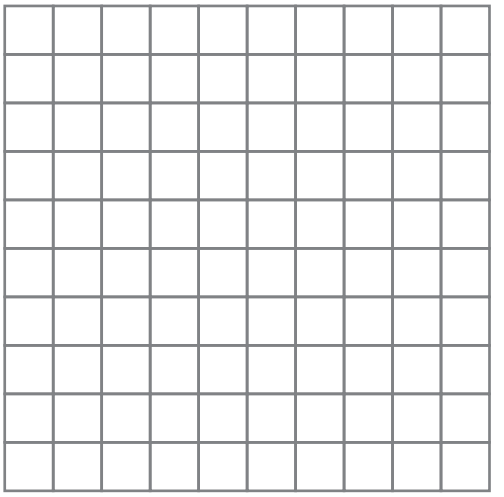

Shade 15 %

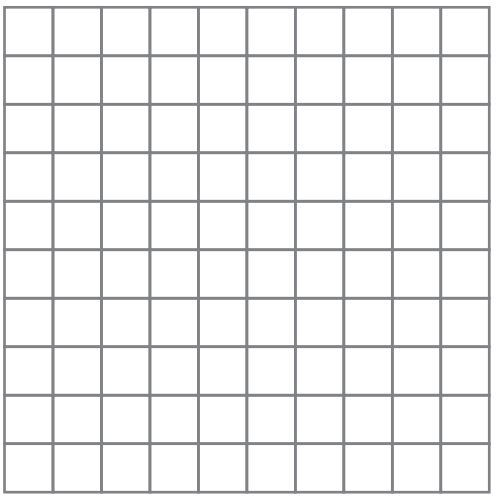

Shade 72 %

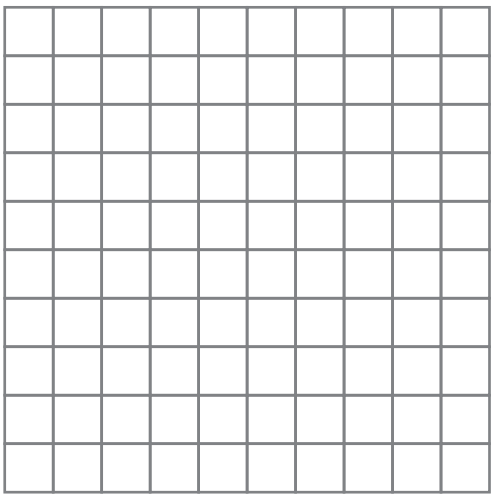

Shade 19 %

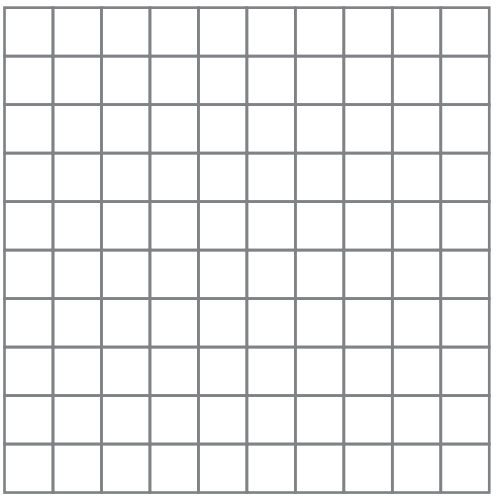

Shade 7 %

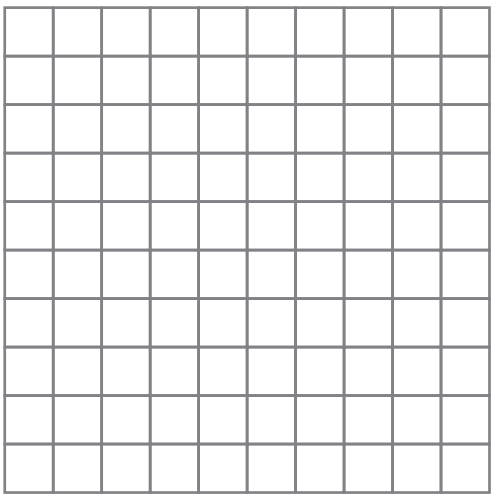

Shade 33 %

copyright: www.mathinenglish.com

Answers

N.B. A lot of different combinations are possible.

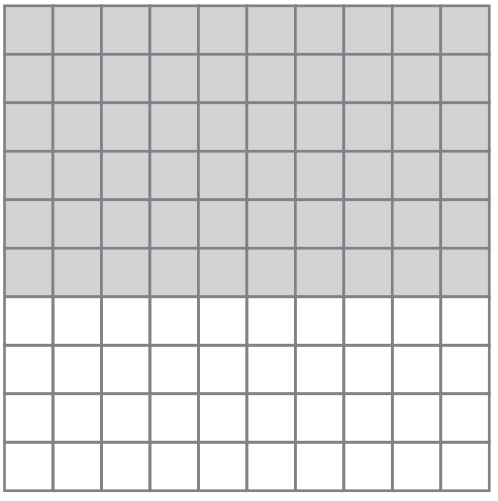

Shade 60 % = 60 blocks

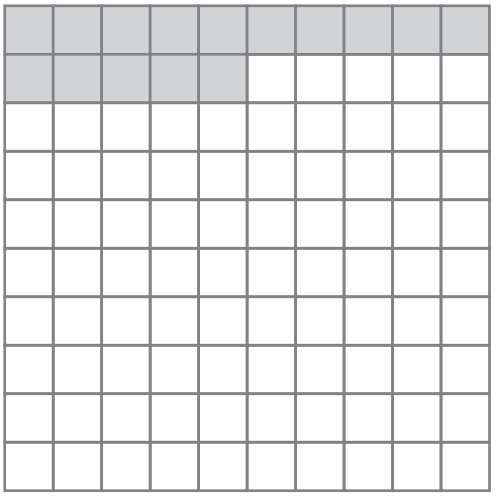

Shade 15 % = 15 blocks

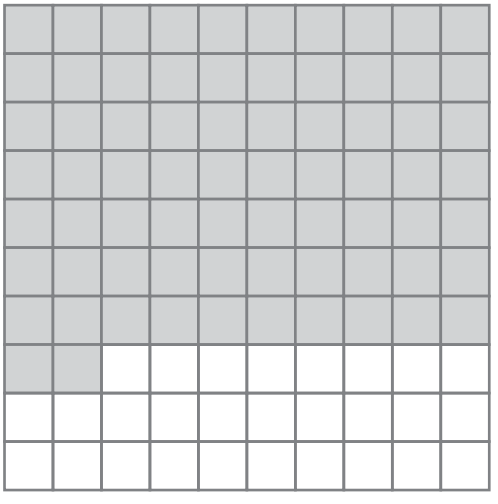

Shade 72 % = 72 blocks

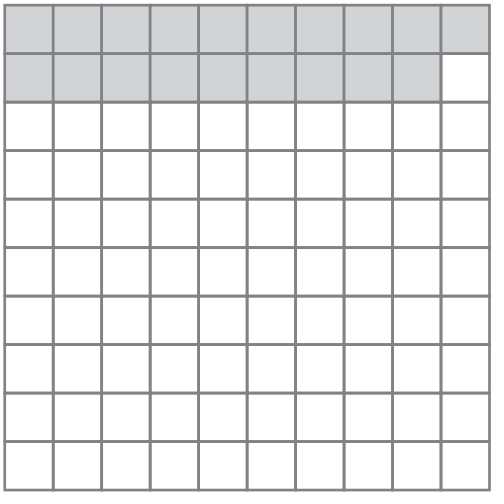

Shade 19 % = 19 blocks

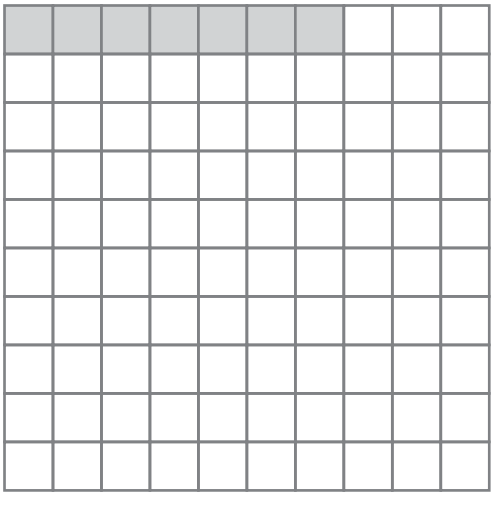

Shade 7 % = 7 blocks

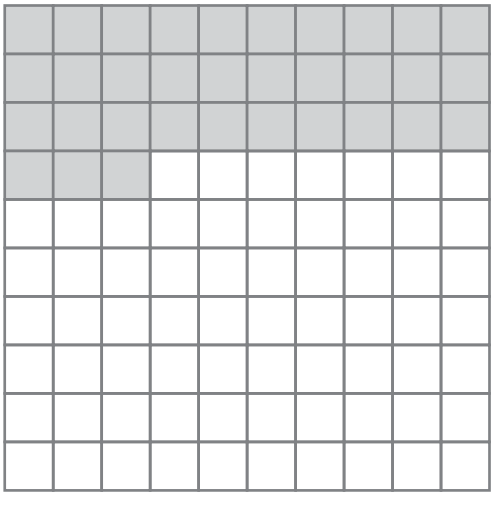

Shade 33 % = 33 blocks

copyright: www.mathinenglish.com